YEAR 4
EARTH'S SURFACE

Australian Curriculum Earth Science activities

with links to other subjects.

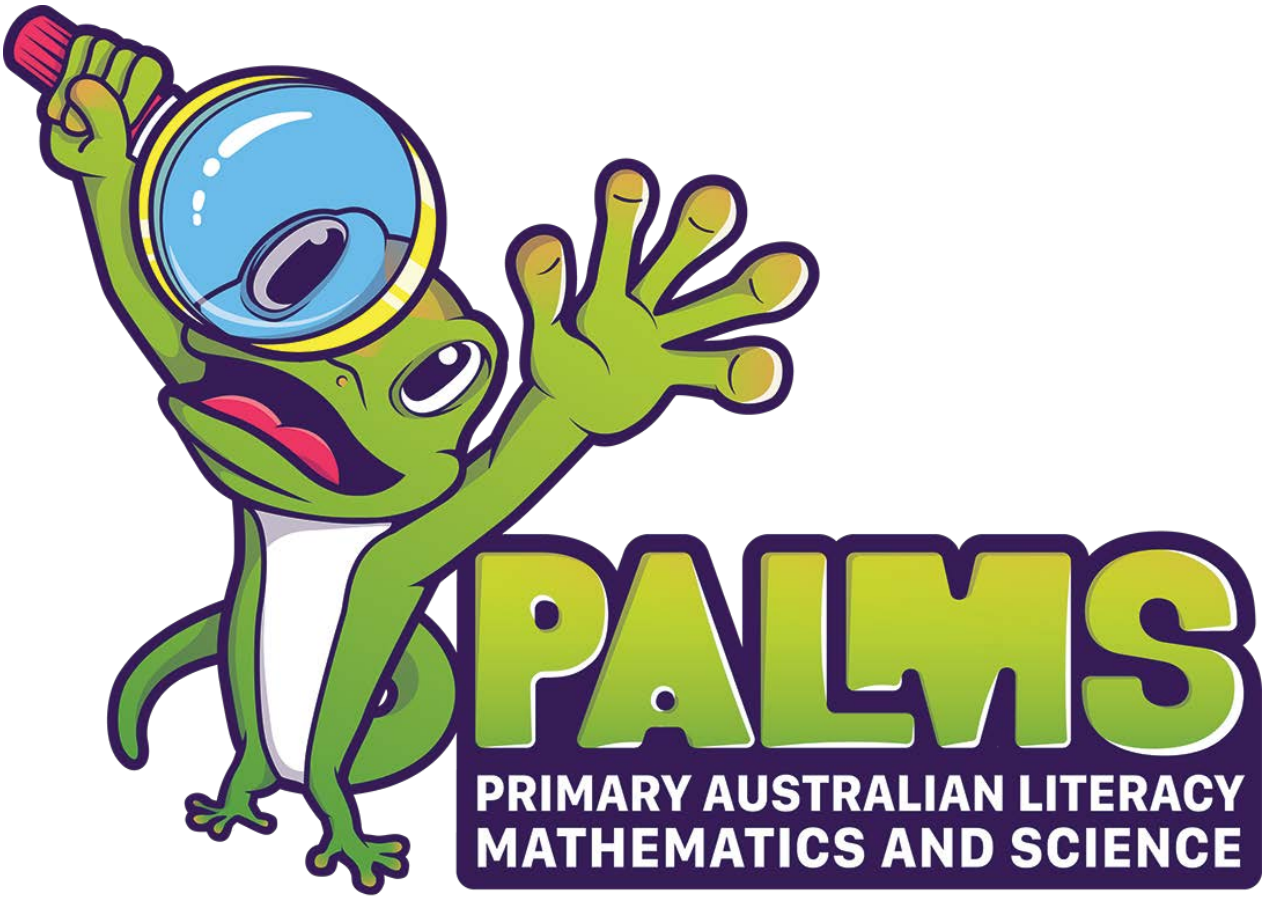

Santos & ESWA supporting earth science education

EARTH SCIENCE WESTERN AUSTRALIA

Santos

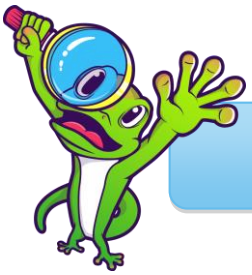

Year 4 - Teacher Intoduction

Teacher Introduction

The Primary Australian Literacy Mathematics & Science (PALMS) Program aims to enrich and support the teaching of earth science from Kindergarten to Year 5 across Australia. This will be achieved by providing, within the mandated Earth and Space Science curriculum, hands-on activities integrating aspects of Chemical Sciences, Physical Sciences and Biological Sciences as well as relevant components of English, Mathematics and other subjects into teaching packages.
These teaching packages will be made available at www.palms.edu.au.

Earth's surface changes over time as a result of natural processes and human activities.

Activities marked *PPP* (PALMS Parent Power) have the option to be sent home with students to do with their parents or by themselves. They replay the concepts recently covered in Science. Studies demonstrate if a student describes what they have learned to another, they deepen their own understanding and retain knowledge longer.

Topic No.	Topic	Activities	Student Worksheet	Subjects	Page No.
1	Evidence of Change	Fossil Clues	X	Science + English + Critical Thinking	1 + 6
		All This Was Grass	X	Science + English	12 + 14
		Landscape Changes - PPP	X	Science + HASS + English	17
		Evidence of Change from Local Landforms	X	Science + HASS + English	18 + 25

PALMS
PRIMARY AUSTRALIAN LITERACY MATHEMATICS AND SCIENCE

Santos & ESWA supporting earth science education

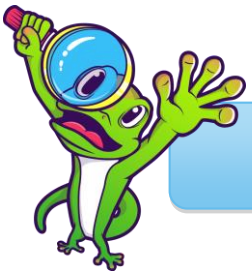

Year 4 - Teacher Intoduction

Topic No	Topic	Activities	Student Worksheet	Subjects	Page No
1	Evidence of Change	Peteroglyphs	X	Science + HASS	35 + 41
		Timeline	X	Science + HASS + Maths	45 + 46
2	Weathering	Physical weathering (possible PPP)	X	Science + English + Critical Thinking	47 + 51
		Chemical Weathering	X	Science + English	55 + 58
		Oxidation	X	Science + HASS	61 + 65
		Biological Weathering		Science + HASS + Art	69
3	Erosion	Erosion by Wind and Water	X	Science + English + HASS	71 + 74
		Rainwater at Home	X	Science	77 + 82
		Dirt Roads	X	Science + Technology	86 + 88
		City lanes	X	Science + Technology	91 + 93
		Erosion by Humans		Science + HASS	95 +
4	Investigation of Local Area	Investigation Report	X	Science + HASS	96 + 99

PALMS
PRIMARY AUSTRALIAN LITERACY MATHEMATICS AND SCIENCE

Santos & ESWA supporting earth science education

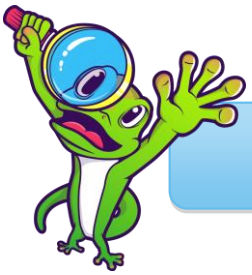

Year 4 - Teacher Intoduction

Topic No	Topic	Activities	Student Worksheet	Subjects	Page No
5	Soils	Soil, Dirt & Dust	X	Science + Health + Maths	102 + 106
		Soil Profiles	X	Science	110 + 114
		Soil & Parent Rock	X	Science + Critical thinking	116 + 121
		Soil Components	X	Science + Maths	123 + 130
		Living things in Soil	X	Science	134 + 139
		Soil Compaction	X	Science + HASS	142 + 145
6	STEAM	Rain Chain	X	Science + Technology + Art	148 + 154

PALMS
PRIMARY AUSTRALIAN LITERACY MATHEMATICS AND SCIENCE

Santos & ESWA supporting earth science education

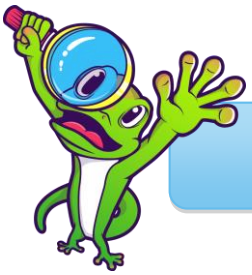

Year 4 - Teacher Intoduction

Australian Curriculum (WA)

Earth & Space Science

Earth's surface changes over time as a result of natural processes and human activity.

Elaborations

- Collecting information of change from local landforms, rocks or fossils.
- Exploring a local area that has changed as a result of natural
- processes, such as an eroded river gully or river banks.
- Investigating the characteristics of soils.
- Considering how different human activities can cause erosion of the Earth's surface.

English

Speaking, writing & creating.
Creating procedures, reports and poetry.
Learning in a familiar context.
How social interaction influences the way people engage with ideas.
Summarising and reporting own view.
Use of tone, pace and pitch.
Word play.

Maths

Problem solving & reasoning.
Using scaled instruments to measure accurately.
Collecting and recording data.
Comparing time durations.
Construct suitable data displays (tables & column graphs).
Make connections between fractions and decimal places.

PALMS
PRIMARY AUSTRALIAN LITERACY MATHEMATICS AND SCIENCE

Santos & ESWA supporting earth science education

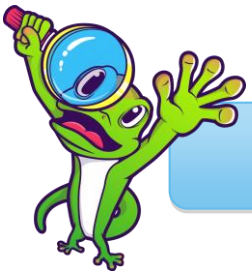

Year 4 - Teacher Intoduction

HASS
Place, space & environment.
Place information in chronological order.
Identify different points of view in information.
Change data into a graph or table.
Present findings and conclusions in a range of communication forms.

Art
Experiment with a selection of appropriate materials to create artworks.
Respond to artworks.
Experiment with shape and colour.

Technology (Design Technology)
Create a design solution.
Forces and the properties of materials affect the behavior of a product.
Identify and choose appropriate resources.
Develop and communicate design ideas using annotated drawings.
Select and safely use equipment.

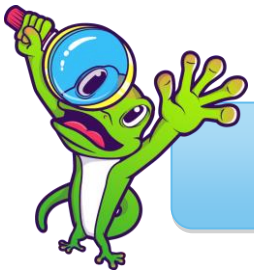

Fossil Clues - Teacher's Notes

Fossil Clues

Fossils are the remains of living things which have been changed into rock. The father of modern geology, James Hutton, said that we can interpret the nature of creatures from the past and the environment they live in by comparing their fossils with modern day things which look similar.

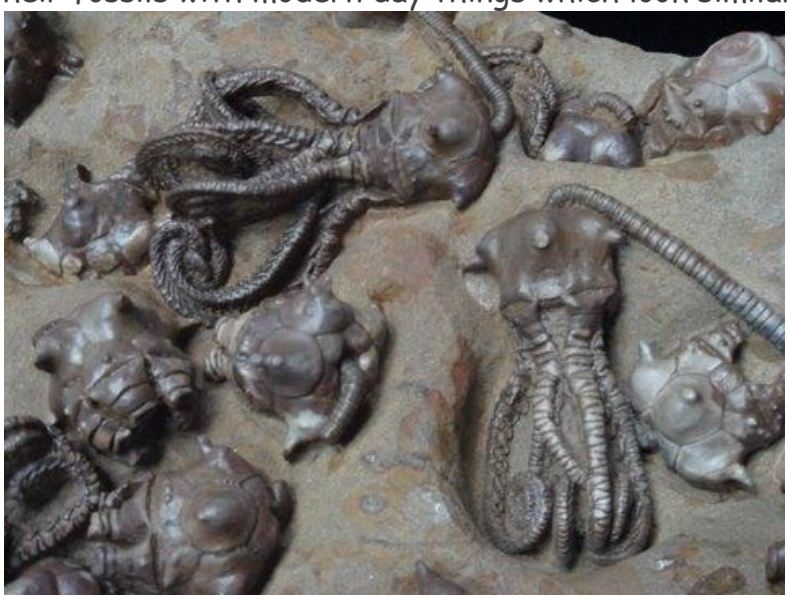

These fossil crinoids are about 350 to 250 million years old and were found near Gascoyne Junction, inland from Geraldton in Western Australia. The present landscape is of low-lying very dry and dusty plains with a few acacia trees and salt tolerant scrub which can survive very low rainfall.
Present day crinoids are from the same family as sea urchins and starfish. They are only found in oceans that are between 350 and 250 metres deep. They wave their long arms to trap plankton for food.

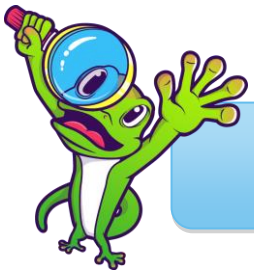

What is the present landscape? Arid plains/desert
What was the landscape at the time of the crinoids? Seas between 350 and 250 metres deep.
Do we have data (information) which suggests the ancient landscape was very different from the present one? Yes

Fossil Clues - Teacher's Notes

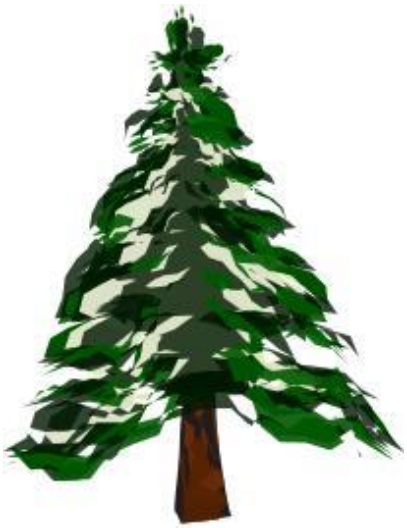

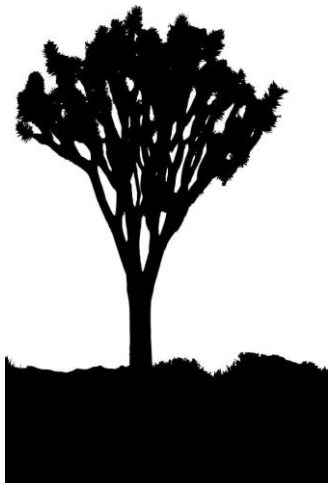

Both these trees can be found at present. One of them has a good shape for survival in a very cold climate where heavy snow has to be shed from its branches or they will break and the tree will die. The other suits a hot desert climate where any rain that falls has to be channeled down to the long thin tap root below the trunk.

Which tree do you think suits the hot dry climate? The tree on the right. The branches channel any rain towards the trunk and down into the ground near the tap root.

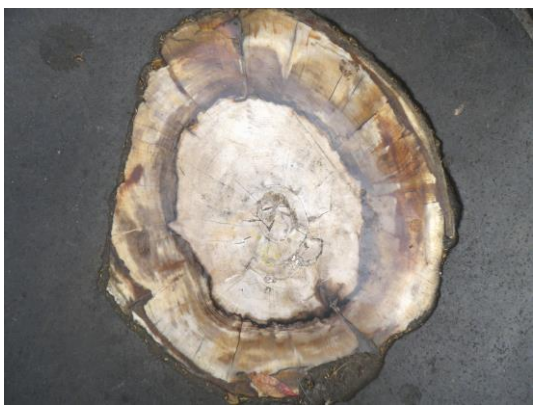

This fossil tree trunk was found sticking out of the seabed in southern Victoria. It is only exposed when the tide is very low. Others lie deeper under the ocean. The trunks have a similar structure to the tree on the left above and yet they are almost 120 million years old.

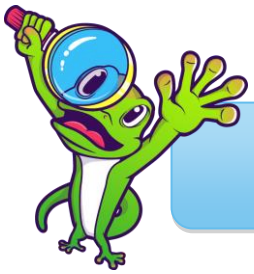

From the fossil evidence, what two things have changed in this landscape over time?

Fossil Clues - Teacher's Notes

The forest that grew on land in the past is now under the sea. Sea level has changed and the climate has warmed.
Actually, the Australian continental plate was located much closer to the South Pole at this time. Our continent is still drifting northwards at the same rate as your fingernails grow.

The fossil trunk in the previous photograph measures 35cm across. How could you use this information to estimate the height of trees in this ancient forest? You could find similar modern trees with trunks of the same width. Their height will indicate how high these trees might have grown.

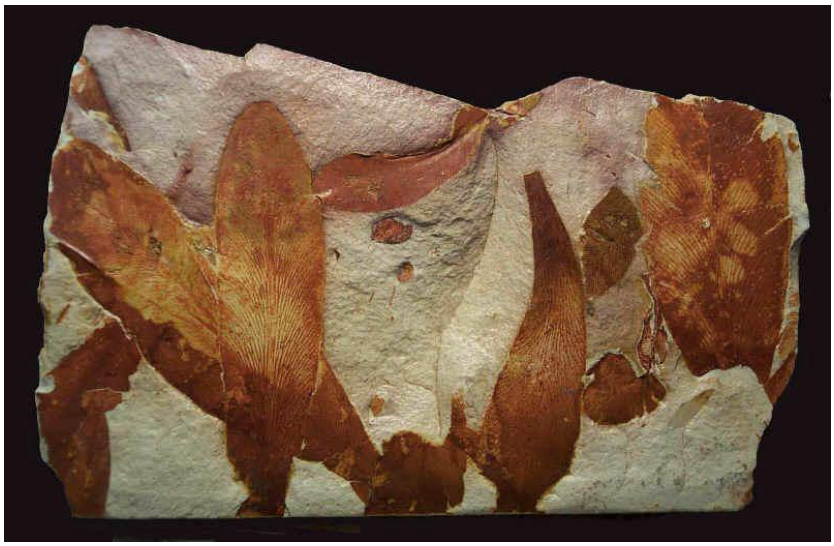

Fossilised leaves of glossopteris

Fossil leaves and trunks of a long extinct tree called Glossopteris can be found in Western Australia, India, South Africa, South America and Antarctica. These trees grew in coastal tropical swamps between 300 and 200 million years ago. They are the source of many of Australia's coal deposits.
How could a land tree be in so many different places separated by thousands of kilometers of ocean? Trees cannot swim and their seeds could not survive soaking in salt water? All of these places, Australia, South

Africa, India and South America must have been joined together as one land mass or supercontinent. Our continents very slowly move around on the surface of the Earth. Long ago all these continents came together to form the supercontinent Gondwanaland. They later separated roughly 67 million years ago. Australia is presently heading northwards at the same rate as your fingernails grow. This has been confirmed by modern GPS satellite measurement.

Why are no Glossopteris fossils found in Europe? The tree did not grow there and Europe was part of a different supercontinent.

Fossilised Earth Processes

Weathering, erosion and sedimentary processes have been much the same during the 4.5 billion years since our planet formed.

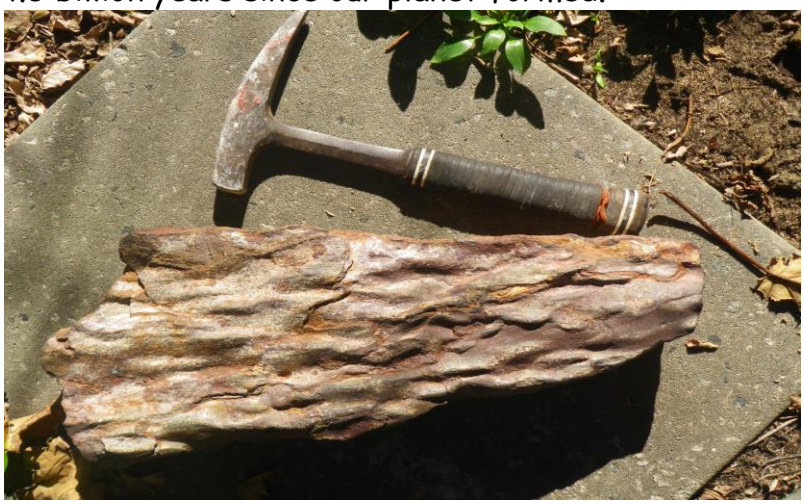

What do you think created the surface pattern on the surface of this 1.8 billion year old rock? Can you recognise the pattern in modern sediment. It was found near the iron ore town Newman, in the northern centre of Western Australia.

The pattern is formed by water ripples at the edge of the sea. At that time the centre of Western Australia must have been the edge of a shallow sea.

Fossil Clues - Teacher's Notes

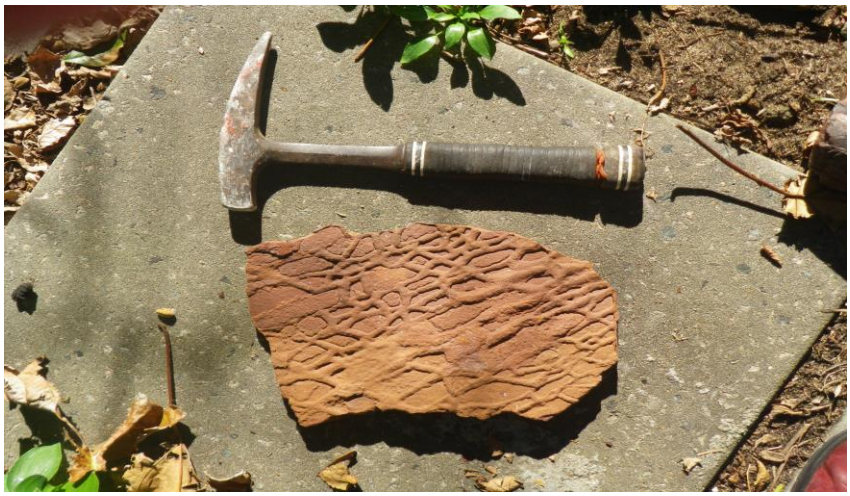

This rock was found close to the previous rock. What natural process 1.6 billion years ago made this pattern in the mudstone? The mud dried up and made these cracks which were filled in by wind blown sand.

What had the landscape of a shallow sea changed into? The sea had dried up and mud cracks formed. It was now land. The landscape had changed.

Why do you think my hammer was deliberately put in both photographs? To give an impression of scale.

Name _____

Fossil Clues - Student Worksheet

Fossils are the remains of living things that have been changed into rock.
The father of modern geology, James Hutton, said that we can interpret the nature of creatures from the past and the environment they live in by comparing their fossils with modern day things which look similar.

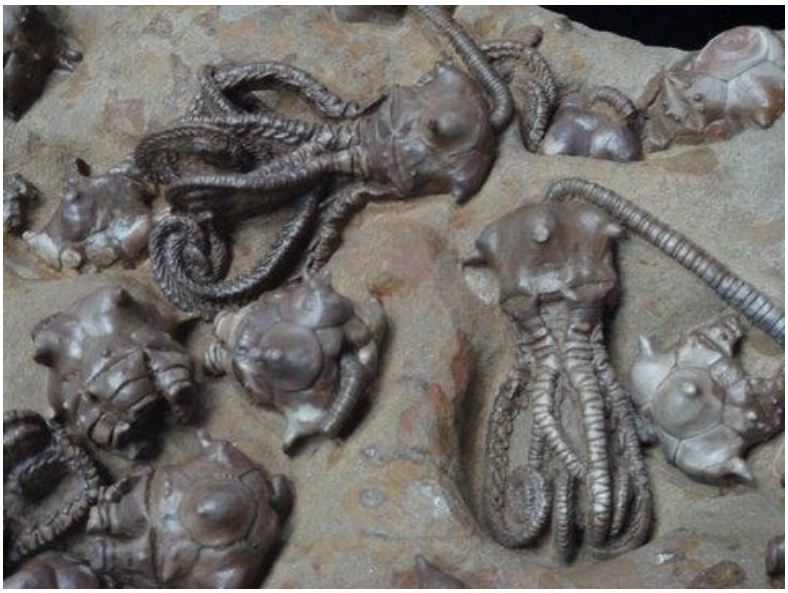

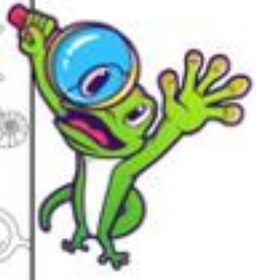

These fossil crinoids are about 350 to 250 million years old and were found near Gascoyne Junction, inland from Geraldton in Western Australia. The present landscape is of low-lying very dry and dusty plains with a few acacia trees and salt tolerant scrub which can survive very low rainfall.
Present day crinoids are from the same family as sea urchins and starfish. They are only found in oceans that are between 350 and 250 metres deep. They wave their long arms to trap plankton for food.

Name _____

Fossil Clues - Student Worksheet

What is the present landscape inland from Geraldton?

_____

What was the landscape at the time of the crinoids?

_____

Do we have data (information) that suggests the ancient landscape was very different from the present one?

_____

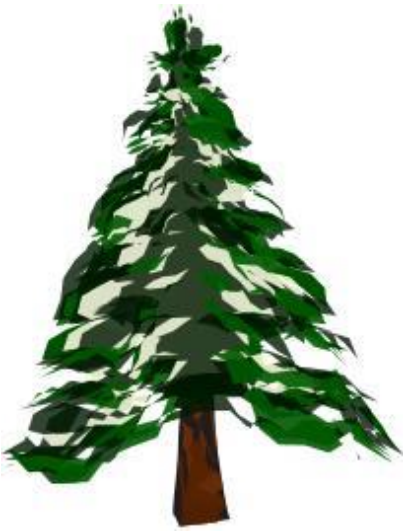

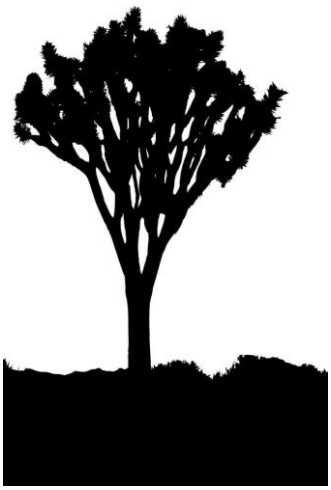

Both these trees can be found at present. One of them has a good shape for survival in a very cold climate where heavy snow has to be shed from its branches or they will break and the tree will die. The other suits a hot desert climate where any rain that falls has to be channeled down to the long thin tap root below the trunk.

PALMS
PRIMARY AUSTRALIAN LITERACY MATHEMATICS AND SCIENCE
Santos & ESWA supporting earth science education

Name _____

Fossil Clues - Student Worksheet

Which tree do you think suits the hot dry climate?

_____

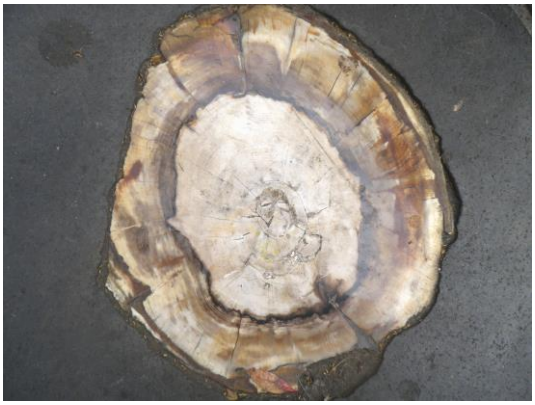

This fossil tree trunk was found sticking out of the seabed in southern Victoria. It is only exposed when the tide is very low. Others lie deeper under the ocean. The trunks have a similar structure to the tree on the left above and yet they are almost 120 million years old.

From the fossil evidence, what two things have changed in this landscape over time?

_____

_____

The fossil trunk in the previous photograph measures 35cm across. How could you use this information to estimate the height of trees in this ancient forest?

_____

_____

Name _____

Fossil Clues - Student Worksheet

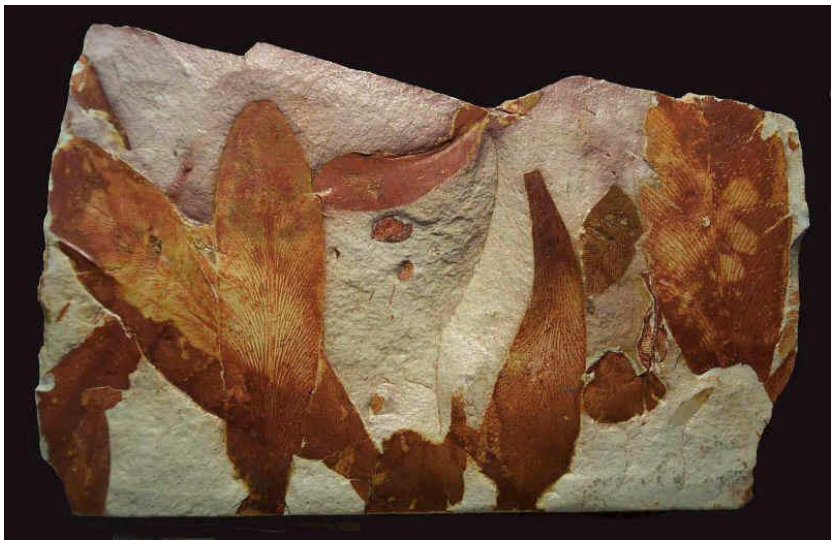

Fossilised leaves of glossopteris

Fossil leaves and trunks of a long extinct tree called Glossopteris can be found in Western Australia, India, South Africa, South America and Antarctica. These trees grew in coastal tropical swamps between 300 and 200 million years ago. They are the source of many of Australia's coal deposits.
How could a land tree be in so many different places separated by thousands of kilometers of ocean? Trees cannot swim and their seeds could not survive soaking in salt water?

_____

_____

PALMS
PRIMARY AUSTRALIAN LITERACY MATHEMATICS AND SCIENCE
Santos & ESWA supporting earth science education

Name _____

Fossil Clues - Student Worksheet

Why are no Glossopteris fossils found in Europe?

_____

Fossilised Earth Processes

Weathering, erosion and sedimentary processes have been much the same during the 4.5 billion years since our planet formed.

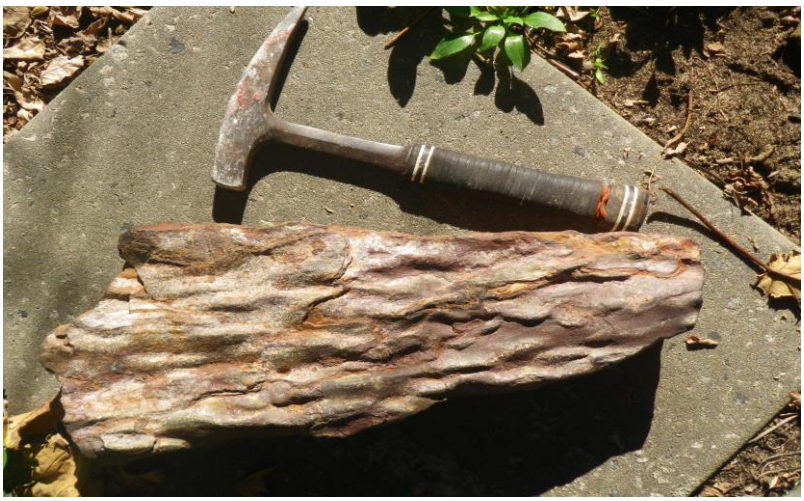

What do you think created the pattern on the surface of this 1.8 billion year old rock? Can you recognise the pattern in modern sediment. It was found near the iron ore town Newman, in the northern centre of Western Australia.

_____

_____

Name _____

Fossil Clues - Student Worksheet

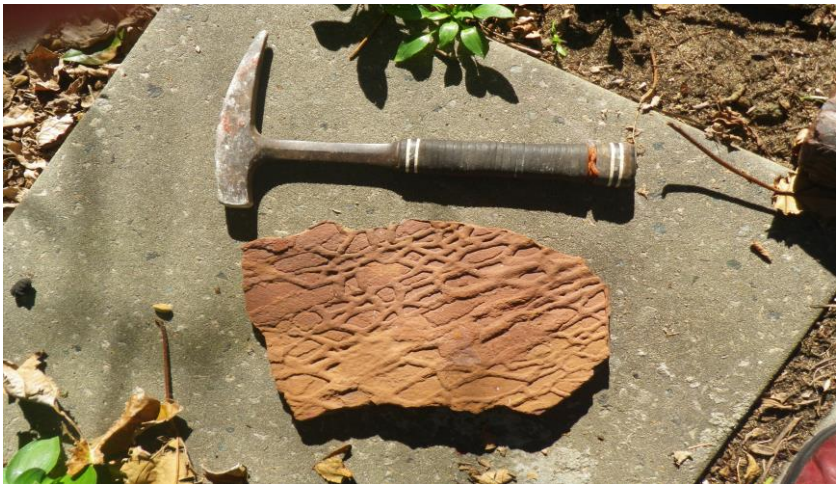

This rock was found close to the previous rock. What natural process 1.6 billion years ago made this pattern in the mudstone?

_____

_____

What had the landscape of a shallow sea changed into?

_____

_____

Why do you think my hammer was deliberately put in both photographs?

_____

PALMS
PRIMARY AUSTRALIAN LITERACY MATHEMATICS AND SCIENCE

Santos & ESWA supporting earth science education

All This Was Grass

Landscape is all the features you can see in the land.
You may wish to ask the students to highlight words which are used to describe landscape in the text.

All This Was Grass

My father used to take us on long walks up the hills on a Sunday afternoon after dinner. Often we would sit down somewhere with a good view to eat a sandwich or munch on an apple. Almost always Dad would say, "Of course, when I was a boy …" and the whole family would join in and finish the sentence with "… all this was grass".
Dad was talking about the difference between the farming landscape of his childhood to one forever changed. His small village of about one hundred people had grown to become a suburb of a large town of many thousands of people. Most of the grassy fields he had played in as a boy had been covered by houses, gardens, supermarkets, parks and factories and even by a small gold mine. Only a few spots of natural woodland remain to remind us of how the landscape used to be.
Back then, wandering gravel tracks followed the rises and fall of the land. Now wide straight black roads and a railway cut across the countryside to transport workers to and from the city. After major floods forty years ago washed away twenty houses
and a church, marshes were drained and streams channeled to stop further erosion. The flattened drained land was used for building more houses.

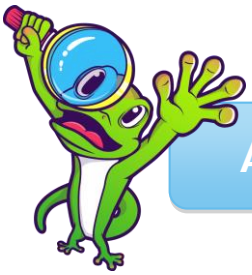

When they found gold in the hill behind the railway station, miners quickly moved in and dug out an open cut that eventually removed both the hill and the farm his uncle had owned. All you can see now is the small lake where water has filled the pit and flat topped piles of tailings left over from the workings.

All This Was Grass - Teacher's Notes

I wonder what my grandchildren will see if they sit where I am sitting and look where dad and I used to look?.

Note: Tailings are what remains of crushed rock after minerals have been removed from them.

What change in the landscape was caused by natural processes such as wind and water? Floods washed away houses and a church

List three changes in landscape caused by humans.
Any of: farming to urban, few houses to many, woodland to urban, winding gravel roads to straight black roads, fields to roads and a railway, river and marsh to drained land, channeled streams and flattened land. Hill and farm to open cut mine and tailings

How do you think the father felt when he saw so many changes to the landscape of his childhood? Any reasonable answer.

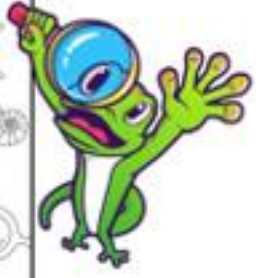

Use your imagination. Draw four landscape changes you could expect to happen over one hundred years onto the picture below.

Landscape Changes – PPP

Students may ask their parents or their extended family (even neighbours) about what changes in local landforms they have noticed in the local area and whether they were caused by natural or man made forces.
These can be boarded and discussed. The PPP worksheet is included as a separate worksheet.
This may start a conversation about what is happening in Science this term.

Name _____

All This Was Grass - Student Worksheet

Landscape is all the features you can see in the land.

My father used to take us on long walks up the hills on a Sunday afternoon after dinner. Often we would sit down somewhere with a good view to eat a sandwich or munch on an apple. Almost always Dad would say, "Of course, when I was a boy ..." and the whole family would join in and finish the sentence with "... all this was grass".

Dad was talking about the difference between the farming landscape of his childhood to one forever changed. His small village of about one hundred people had grown to become a suburb of a large town of many thousands of people. Most of the grassy fields he had played in as a boy had been covered by houses, gardens, supermarkets, parks and factories and even by a small gold mine. Only a few spots of natural woodland remain to remind us of how the landscape used to be.

Back then, wandering gravel tracks followed the rises and fall of the land. Now wide straight black roads and a railway cut across the countryside to transport workers to and from the city.

After major floods forty years ago washed away twenty houses and a church, marshes were drained and streams channeled to stop further erosion. The flattened drained land was used for building more houses.

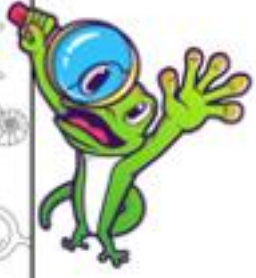

When they found gold in the hill behind the railway station, miners quickly moved in and dug out an open cut that eventually removed both the hill and the farm his uncle had owned. All you can see now is the small lake where water has filled the pit and

Name _____

All This Was Grass - Student Worksheet

flat topped piles of tailings left over from the workings.
I wonder what my grandchildren will see if they sit where I am sitting and look where dad and I used to look?

What change in the landscape was caused by natural processes such as wind and water?

_____

_____

List three changes caused by humans.

Before	After

Name _____

All This Was Grass - Student Worksheet

How do you think my father felt when he saw so many changes to the landscape of his childhood?

_____

_____

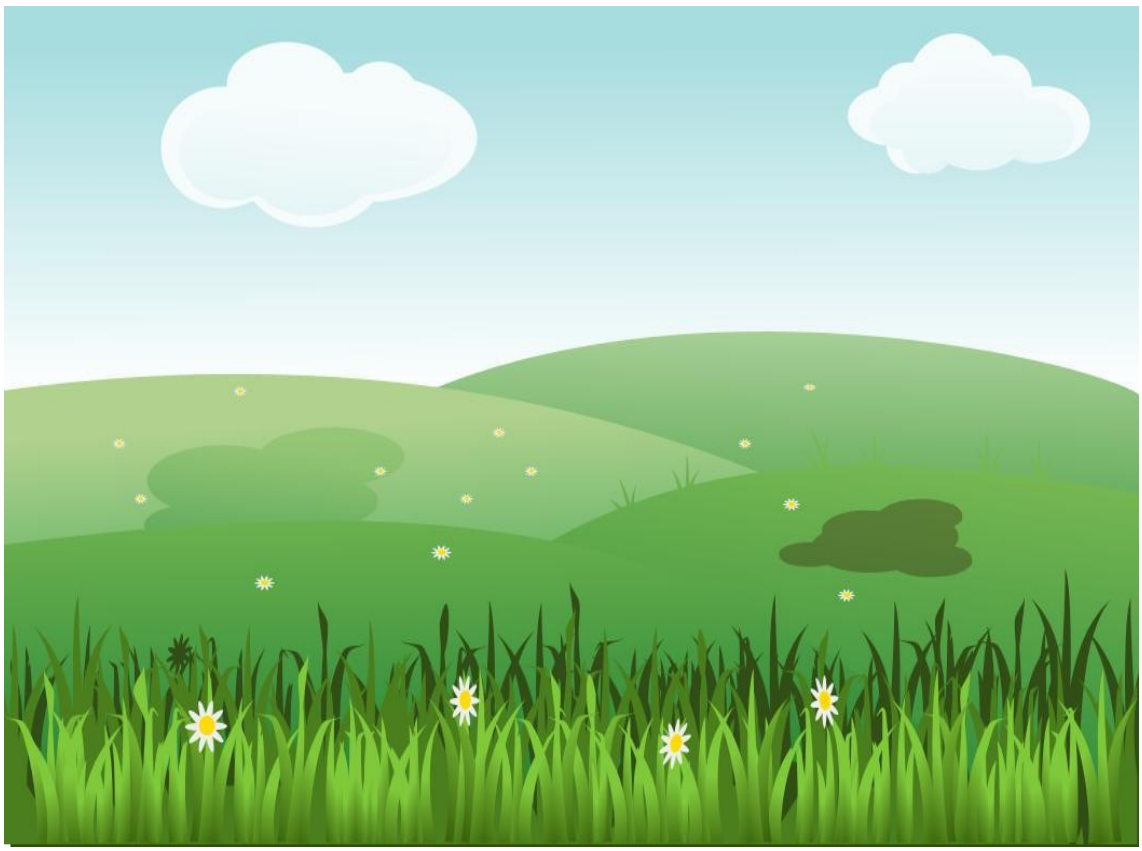

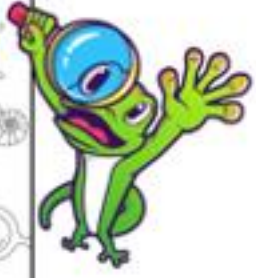

Use your imagination. Draw four landscape changes you could expect to happen in the next hundred years onto the picture below.

Name _____

Landscape Changes - PPP - Student Worksheet

In class we have been talking about how wind, water and human activity can affect local landforms. Floods, droughts and major road works can change the shape of the countryside very quickly.

Can you think of FOUR landform changes anyone in your family has noticed and approximately when they happened?

Change	Caused by	Date (approx.)

We will share this information in our next Science class.

PALMS
PRIMARY AUSTRALIAN LITERACY MATHEMATICS AND SCIENCE
Santos & ESWA supporting earth science education

Evidence of Change from Local Landforms

Note: This activity requires students to have internet access or a print out from these sites listed below.

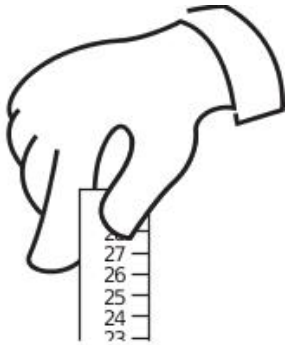

Measuring change

Scientists only accept evidence of change if:

1. We can **sense** a change (see, hear, smell, feel and sometimes taste it).
2. We can **measure** the change using international measurements such as metres, degrees Celcius and litres.
3. The two steps above are **repeated** many times to improve accuracy and the same result is obtained by any scientist anywhere in the world.

A. Change due to movements within the Earth - Earthquakes

The April 2010 Boulder Earthquake occurred near the town of Kalgoorlie-Boulder in WA. Shaking lasted over 10-15 seconds and could be felt 1,007 km away. Visit
http://www.abc.net.au/local/stories/2010/04/20/2877871.htm
View the page and the pictures and answer the following questions.

When and where did the earthquake take place? Boulder April 2010

What changes did the residents see? They saw buildings shake and some fall down.

What changes did the residents hear? None reported here but they must have heard the sound of damaged building parts fall. Many later reported

hearing the earth growl as rocks moved against each other.

What changes did the residents feel? They felt the earth shake.

Was anybody hurt when this earthquake hit? There were no reports of serious injury however an ambulance took two people to hospital with minor injuries.

How would you know if a similar earthquake hit your school? See buildings shake, parts fall down, feel the earth shake, hear the sound of falling buildings and perhaps the growl of rocks grating past each other.

What possible landscape changes could an earthquake cause to the Superpit, the enormous open cut gold mine near Boulder? The sides could fall in and collapse killing miners. Tailings dams could collapse causing local landslides and releasing contaminated water. (Most of these structures are engineered to withstand small earthquakes).

B. Changes due to human behavior – urbanisation

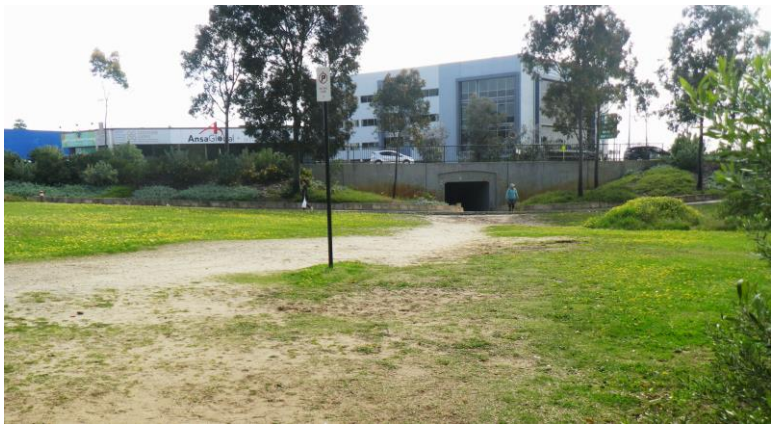

Humans change their living area to suit their purposes. 120 years ago this area was bumpy scrubby bushland. It has become a flat grassy area with a concrete pavement round it, which leads to the pedestrian tunnel under the busy road in

the background.

Why was the land flattened? To make the construction of roads, factories and housing easier and to control drainage.

Why is there no longer any scrubby bush? It was cleared away to make room for housing, roads etc.

Why is there now grass and a few non-native trees? Europeans prefer this style of controlled green open landscape.

Why is there not any grass in the strips cutting across the central area? People have taken a short cut across the park to get to the tunnel faster. Their passage has killed the grass.

Why is the ground and grass higher round the trees? Peoples feet have compacted the soil elsewhere.

List 5 things that humans have done to change this landscape.
Leveled and sealed roads, made footpaths, dug the underpass, erected buildings, built walls, planted gardens and planted grass etc.

C. Changes due to the introduction of non-native animals
Cloven-footed animals such as goats, pigs, sheep and cows compact the soil under their feet much more than native Australian macopods (big-footed animals like the kangaroo. Pressure is the result of weight (or mass) per unit area or P = M X A. The larger the foot, the less pressure. This is well demonstrated by watching people wearing high heels try to walk across sandy or grassy areas. Their heels sink well into the sand or mud.

Oh the Pressure! – Student Activity of Teacher Demonstration

Materials

- A pencil or pen
- A brick or similarly heavy object
- Sandpit or tray with about 4cm depth of sand
- Ruler

Method

1. Place the heavy object on the sand.
2. Measure the depth of the indentation
3. Lift the heavy object and hold the pencil under it.
4. Lower the heavy object on to it and allow it to sink into the sand
5. Measure the depth of this indentation.

Observations

Depth of indentation of heavy object alone – as measured on the day

Depth of the same object with a much smaller base – as measured on the day

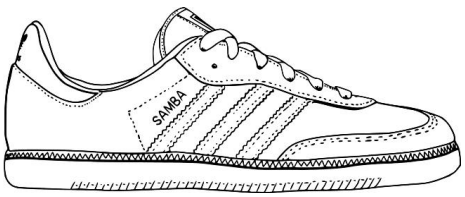

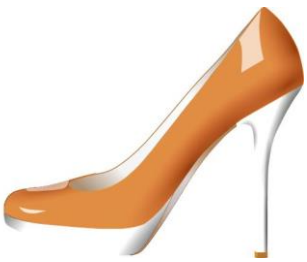

Which shoe will squash the ground under it more? The one on the right.

Native Australian animals such as kangaroos and wallabies have

proportionally large feet compared to European grass eaters such as sheep, goats, cows and pigs.

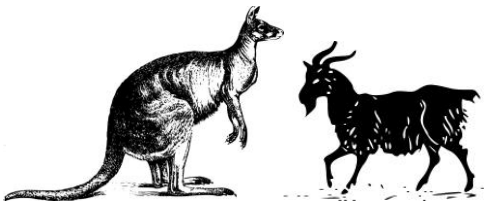

Compare the size of the feet of the goat and the kangaroo. What is different? The goat has tiny hard feet. The kangaroo's foot base is about half its height. The goat's foot base however is about 1/25 of its height.

What will happen if the goat regularly walks a pathway? It will compact the underlying soil stopping water and air penetration and killing plants

On pastoral stations farmers have to put in bores or water tanks for cows' drinking water. How could you tell where a bore or water tank is from an aeroplane? You could see pathways to it of worn soil with little to no vegetation

D. Changes due to flooding or storm damage.

Strong winds and moving water can cause rapid changes to local landforms through both erosion and deposition.

In May 2016, Perth residents were warned of a major storm approaching. Visit http://www.perthnow.com.au/news/western-australia/wild-weather-wind-gusts-heavy-rain-belt-perth-causing-power-outages/news-story/5c4168fdca29aa93c00f62a0eba82284

What damage to the surface of the Earth is expected to happen because of this storm? Floods and high tides may erode riverbanks and beaches. Roads may be washed away. Rainwater can cut new creeks and gutters.

What will the sandbags be used for? They will be used to raise and reinforce riverbanks.

Why did this report mostly describe changes to the human landscape? Humans are mostly interested in things that affect them directly.

If you view the pictures can you find three landscape changes also? List them. Any of, floodwater washing onto the riverbank. Rocks being thrown onto the breakwater. Beaches being flooded, roofs being blown off, power lines being brought down.

E. Changes due to different cultural and social expectations.
It has been noticed that when early European artists made sketches of our landscape they were scrupulous in copying them exactly as they were. They copied the peeling bark, thin leaf cover and strange grass trees as they are. When they used these sketches later to make paintings the changed them to be more Europeanised with a thick leaf canopy, smooth barked trees surrounded by grassy parklands. This made the landscape more comfortable to possible settlers. Of course Europeans brought many of their own plants and animals with them for the same reason. It made somewhere on the other side of the Earth feel "a little bit of home".

Frederick Samson Park
Samson Park is reputed to be the last piece of natural vegetation in metropolitan Perth. Aboriginal people have moved through this area for thousands of years without causing much change to the landscape.

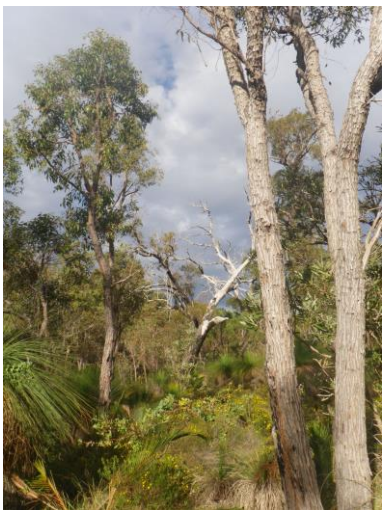

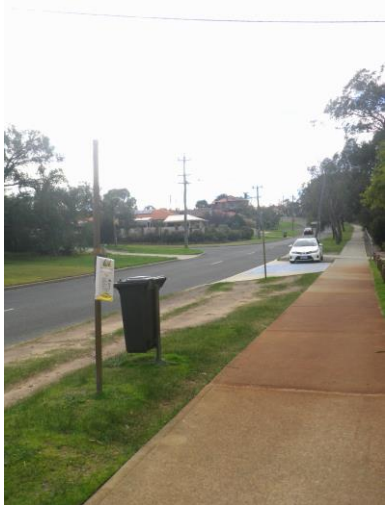

These two photographs were taken on the same day. The left was taken in the park and demonstrates the variety of vegetation in the overstorey (Marri, Jarrah and Bull Banksia and in the understory grass trees (Xanthorhea), banksias, grevillias, mulga and many grasses, flowers including orchids. The photograph on the right is from just across the road from the park. Here the land has been leveled for roads and building houses, vegetation is mostly not native, grass is trimmed, fertilised and watered to create lawns.

1.

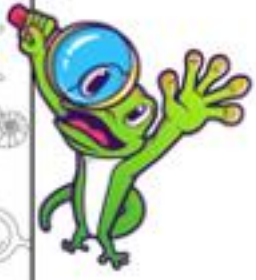

Spot 3 differences between the photo on the left and the one on the right
   The picture on the left has a range of trees and shrubs, on the right there are a few trees and grass visible
   The picture on the right features paths and roadways
   The landscape is very flat on the right
2. What caused these changes? People
3. Why do you think that they wanted a different landscape? People held different cultural and social expectations for the landscape.

Name _____

Evidence of Change from Local Landforms - Student Worksheet

Measuring change

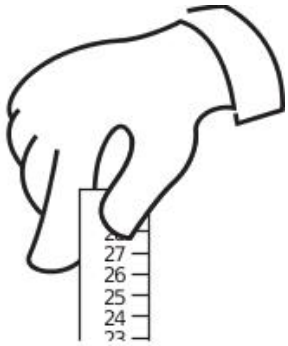

Scientists only accept evidence of change if:

1. We can **sense or observe** a change (see, hear, smell, feel and sometimes taste it).
2. We can **measure** the change using international measurements such as metres, degrees Celcius and litres.
3. The two steps above are **repeated** many times to improve accuracy and the same result is obtained by any scientist anywhere in the world.

Change due to movements within the Earth - Earthquakes

The April 2010 Boulder Earthquake occurred near the town of Kalgoorlie-Boulder in WA. Shaking lasted over 10-15 seconds and could be felt 1,007 km away. Visit http://www.abc.net.au/local/stories/2010/04/20/2877871.htm View the page and the pictures and answer the following questions.

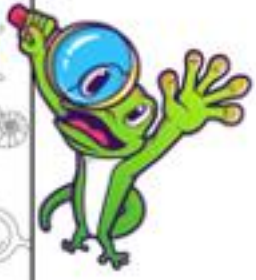

When and where did the earthquake take place?

_____

Name _____

Evidence of Change from Local Landforms - Student Worksheet

What changes did the residents see?

_____

_____

What changes did the residents hear?

_____

_____

What changes did the residents feel?

_____

_____

Was anybody hurt when this earthquake hit?

_____

How would you know if a similar earthquake hit your school?

_____

_____

_____

Name _____

Evidence of Change from Local Landforms - Student Worksheet

What possible landscape changes could an earthquake cause to the Superpit, the enormous open cut gold mine near Boulder?

_____

_____

B. Changes due to human behavior - urbanisation

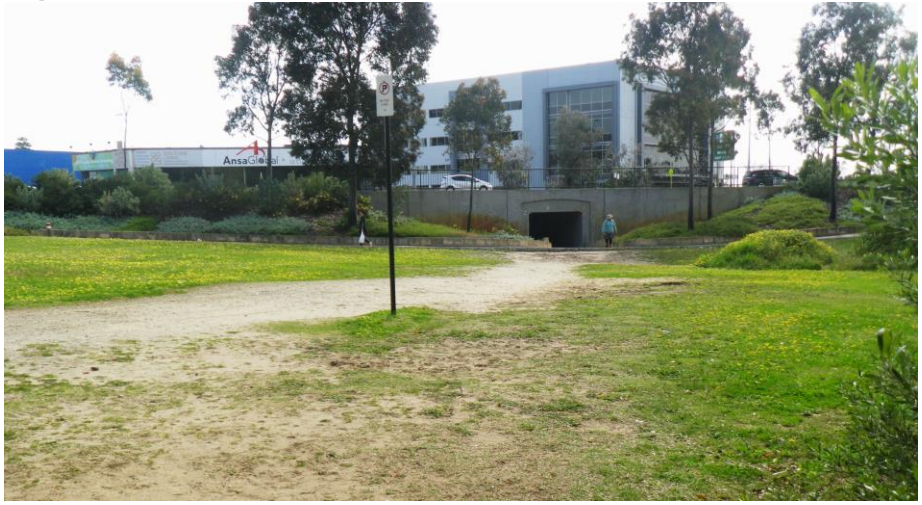

Humans change their living area to suit their purposes. 120 years ago this area was bumpy scrubby bushland. It has become a flat grassy area with a concrete pavement round it, which leads to the pedestrian tunnel under the busy road in the background.

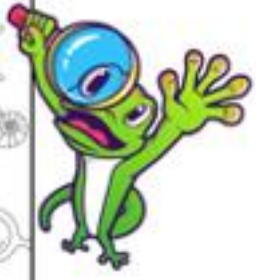

Why was the land flattened?

_____

Name _____

Evidence of Change from Local Landforms - Student Worksheet

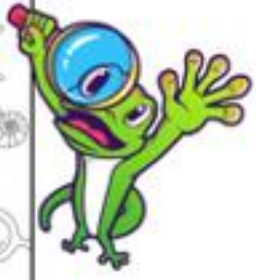

Why is there no longer any scrubby bush?

_____

_____

Why is there now grass and a few non-native trees?

_____

_____

Why is there not any grass in the strips cutting across the central area?

_____

_____

Why is the ground and grass higher round the trees?

_____

_____

Name _____

Evidence of Change from Local Landforms - Student Worksheet

List 5 things that humans have done to change this landscape.

_____

_____

C. Changes due to the introduction of non-native animals
Cloven-footed animals such as goats, pigs, sheep and cows compact the soil under their feet much more than native Australian macopods (big-footed animals like the kangaroo).

Oh the Pressure! – Student Activity
Materials

- A pencil or pen
- A brick or similarly heavy object
- Sandpit or tray with about 4cm depth of sand
- Ruler

Method

1. Place the heavy object on the sand.
2. Measure the depth of the indentation
3. Lift the heavy object and hold the pencil under it.
4. Lower the heavy object on to it and allow it to sink into the sand
5. Measure the depth of this indentation.

Name _____

Evidence of Change from Local Landforms - Student Worksheet

Observations

Depth of indentation of heavy object alone _____

Depth of the same object with a much smaller base (with the pencil under it.

_____

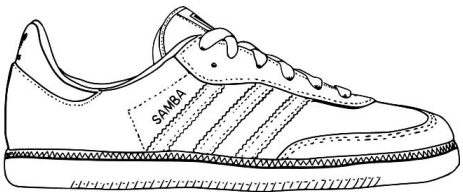

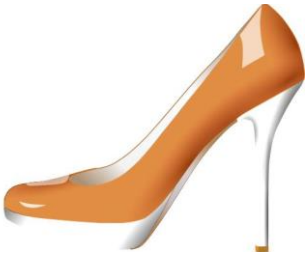

Which shoe will squash the ground under it more? _____

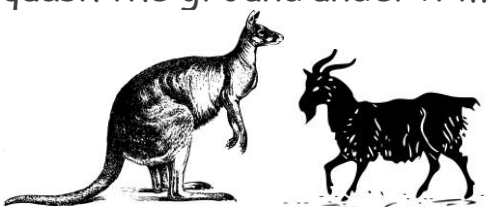

Compare the size of the feet of the goat and the kangaroo. What is different?

_____

PALMS
PRIMARY AUSTRALIAN LITERACY MATHEMATICS AND SCIENCE
Santos & ESWA supporting earth science education

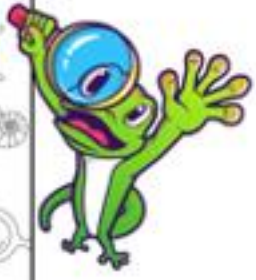

Name _____

Evidence of Change from Local Landforms - Student Worksheet

What will happen if the goat regularly walks a pathway?

_____

On pastoral stations farmers have to put in bores or water tanks for cows' drinking water. How could you tell where a bore or water tank is from an aeroplane?

_____

D. Changes due to flooding or storm damage.

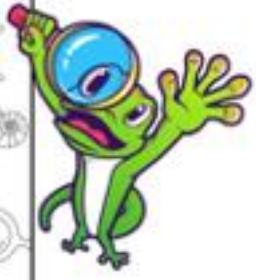

Strong winds and moving water can cause rapid changes to local landforms through both erosion and deposition.

In May 2016, Perth residents were warned of a major storm approaching. Visit http://www.perthnow.com.au/news/western-australia/wild-weather-wind-gusts-heavy-rain-belt-perth-causing-power-outages/news-story/5c4168fdca29aa93c00f62a0eba82284

What damage to the surface of the Earth is expected to happen because of this storm?

_____

What will the sandbags be used for?

_____

Name _____

Evidence of Change from Local Landforms - Student Worksheet

Why did this report mostly describe changes to the human landscape?

_____

_____

If you can view the pictures can you find three landscape changes also? List them.

_____

_____

_____

E. Changes due to different cultural and social expectations.
It has been noticed that when early European artists made sketches of our landscape they were scrupulous in copying them exactly as they were. They copied the peeling bark, thin leaf cover and strange grass trees as they are. When they used these sketches later to make paintings the changed them to be more Europeanised.

Frederick Samson Park

Samson Park is reputed to be the last piece of natural vegetation in metropolitan Perth. Aboriginal people have moved

Name _____

Evidence of Change from Local Landforms - Student Worksheet

through this area for thousands of years without causing much change to the landscape.

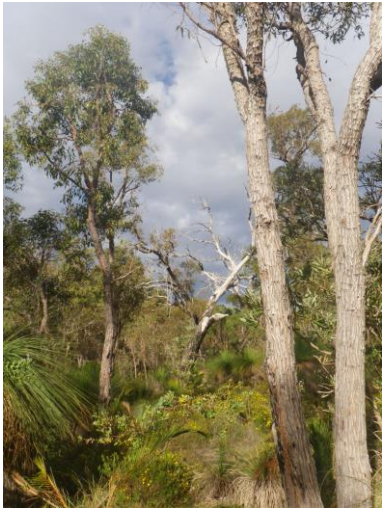

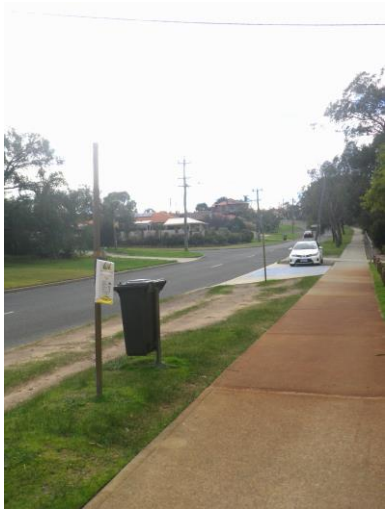

These two photographs were taken on the same day. The one on the left is of the park and the one on the right is just across the road.

1. Spot 3 differences between landscape shown in the photo on the left and the one on the right.

_____

_____

_____

Name _____

Evidence of Change from Local Landforms - Student Worksheet

2. What caused these changes?

_____

_____

3. Why do you think that people wanted a different landscape?

_____

_____

Petroglyphs

Petroglyphs (petra=rock, glyph=drawing) are engravings cut through weathered rock to create pictures. Petroglyphs at Murujuga, also known as the Burrup Peninsula, in the northwest of Western Australia describe over forty thousand years of landform and landscape change. They demonstrate changes in climate, sea level, flora and fauna through Aboriginal art.

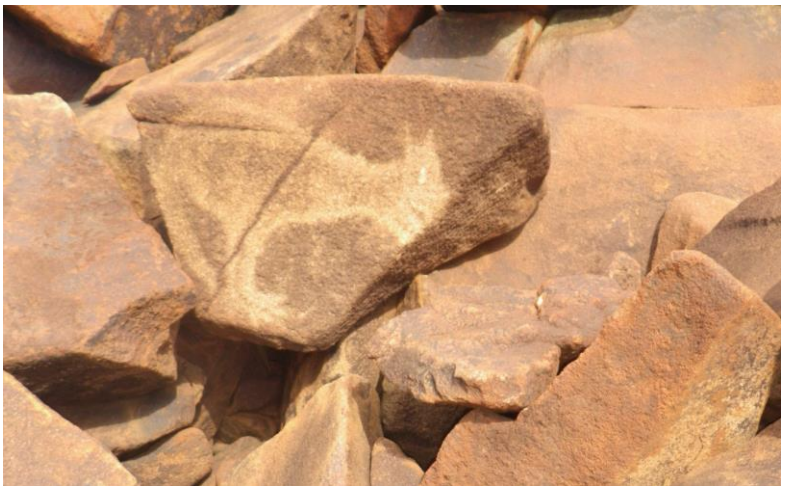

Petraglyph of the fat tailed kangaroo which has been extinct for 20,000 years

The weathered rock surface was knocked off or ground to expose lighter fresh rock below. Creating these rock carvings is difficult, time consuming and must have been very hard work in a hot climate. Their creation must have been an important part of peoples' culture.

Drying out of the Australian continent after the last Ice Age and the consequent rise of sea levels has changed both the shape of the landmass and the plants and animals which live there. When Aboriginal people first arrived in Australia about 40,000 to 50,000 years ago, there were still megafauna roaming the land. They would have seen echidnas the size of sheep, wombats the size of cows, 3 metre kangaroos and even marsupial

lion, in what was then soft rainforest. As the climate progressively dried and through hunting, the images change to become those of smaller animals more suited to the grassland savannas of the modern Pilbara coast. Images of emu feet stopped when sea levels rose to be replaced by images of water bird feet. Images of fish appeared about the same time. This has not been emu country for a very long time. Much younger pictures represent thylacines (Tasmanian tigers), which became extinct on the mainland around the same time as the dingo was introduced, about 3,500 years ago. The Yaburara people who inhabited this spot were systematically wiped out in the Flying Foam massacre in 1868 in retaliation for the spearing of a policeman, his native servant, and two sailors. Accounts of what happened vary. The European settlers' story is quite different to that of Aboriginal people. The present custodians are the Murujuga Aboriginal Corporation.

This area is also the site of a major oil and gas refinery, a solar salt works and a fertiliser plant. Negotiation between interested groups is essential to preserve this rich cultural resource, which predates the building of Stonehenge in the UK and the pyramids in Egypt by well over twenty thousand years. Evidence is being gathered to support putting Murujuga on the World Heritage List. It is important that any supporting materials should contain scientific data that has a strong evidence base.

Students may wish to research more about petroglyphs and Murujuga on the Internet. There is an excellent description of this area by Sarah Dingle at: www.abc.net.au/radionational/.../**burrup**...rock-art...**megafauna**/6561788

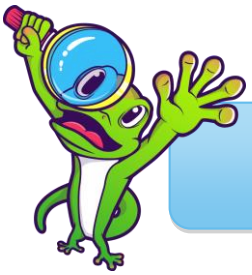

The film takes just over 3 minutes and has pictures which can be used for the following activity. If you are unable to access this in the classroom the accompanying article is excellent and can be printed. This can also provide an opportunity to discuss how different people can have different opinions and support different agendas. Science can provide useful data on which to base good decision making.

Petroglyphs - Teacher's Notes

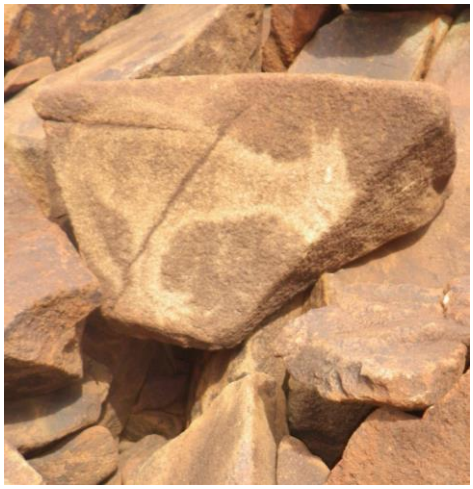

At Murujuga we can interpret changes to the landscape over 40,000 years by noting changes in the animal images over time. Over 20,000 years ago an Aboriginal artist chipped away at the rocks to make this image.
What is it? It is a kangaroo.

Why do you think the artist chose this animal? Food, their totem animal, important to the artist

Why are there no pictures of cows?
They arrive more recently (~200 years ago)

Simple images
These signs can be seen alongside many roads in WA. What is their message?

Kangaroos crossing

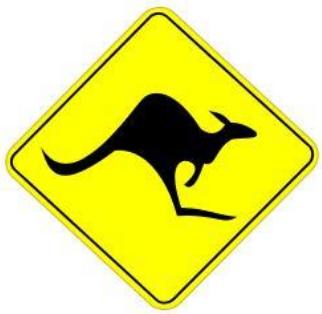

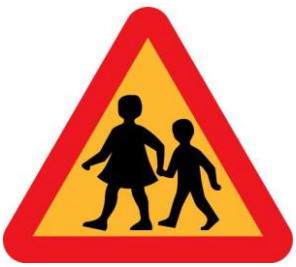

Children (people) crossing

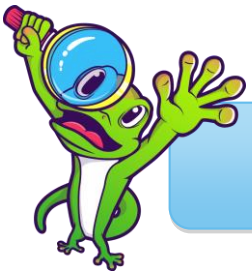

Petroglyphs - Teacher's Notes

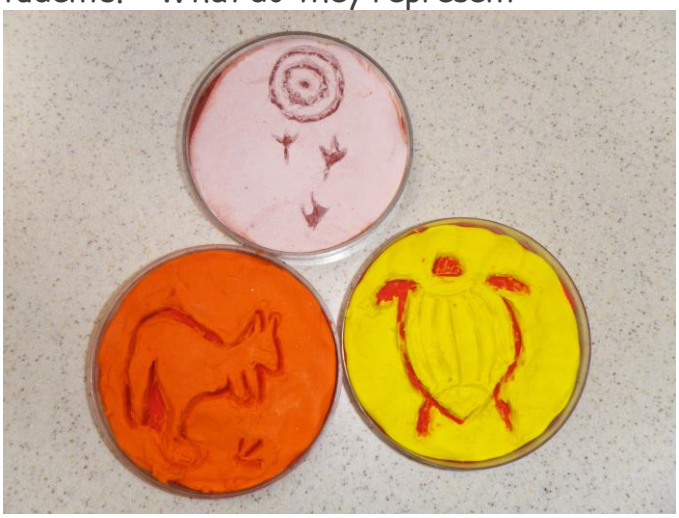

These replica petroglyphs of present day Australian native animals have been made by students. What do they represent

Top	Emu walking toward a waterhole
Bottom left	Kangaroo
Bottom right	Turtle

Copying Aboriginal art may be interpreted as cultural insensitivity. We are therefore asking students to use non-native animals introduced to Australia less than 200 years ago.

The arrival of European settlers and their farming methods have affected the landforms of Australia. Native vegetation has been cleared, land has been leveled, waterways have been changed and mountains leveled to release mineral ores.
If people still used petroglyphs to describe animals that were important to them then the animals depicted would change also.

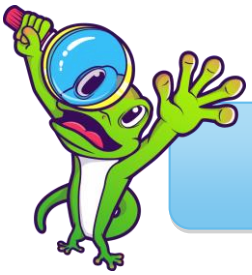

Petroglyphs - Teacher's Notes

1. Select an animal which has been introduced into Australia in the last 200 years.
2. Roughly draw your pattern for the petroglyph in the box on the left below.
3. Ask your group what they think it represents.
4. Ask them to suggest improvements to make the image clearer and list the best two suggestions below
5. Redraw your image incorporating these suggestions on the right.
6. Present your petroglyph to the class and find if they recognize the animal depicted.

Rough image	Improved image
Suggestions	Comments

It would have taken both skill and many days to make the Burrup petroglyphs. The outer darker layer would have to have been "pecked" off or scraped away carefully. This is in itself a skill as rock which has been mistakenly broken off could not be replaced. To make things faster and easier we will be using two colours of plasticine. Any mistakes can be smoothed over.

Materials

- 2 balls of different coloured plasticine. One should be about half the size of the other (Approximately 10mm and 20mm in diameter).
- A sharp pencil, toothpick or nail.
- Old newspaper to protect the desktop

Warning - Plasticine contains heavy oil and will mark tables. Students should fold the newspaper double and only work the plasticine on this

surface.

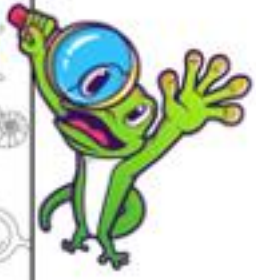

I used half Petri dishes to create a controlled medallion shape. Yoghurt tub lids can also work well.

Method

1. Flatten the smaller ball of plasticine between fingers and thumb to make an even thin disc. This should be as thin as possible.
2. Repeat using the larger ball to make a disc the same size but about twice as thick.
3. Place the thinner disc on top of the thicker one and gently press them down onto the newspaper.

The thin upper layer of plasticine represents the outer weathered layer of the rock and the thicker layer is the unweathered underlying rock.

4. Cut through the upper layer to expose your image

Name _____

Petroglyphs - Student Worksheet

At Murujuga (also know as the Burrup Pennisula) we can interpret changes to the landscape over 40,000 years by noting changes in the animal images over time.

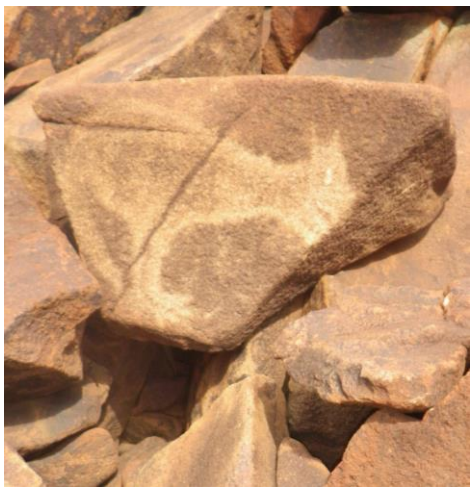

Over 20,000 years ago an Aboriginal artist chipped away at the rocks to make this image.

What is it?

_____

Why do you think the artist chose this animal?

_____

Why are there no pictures of cows?

_____

Simple images

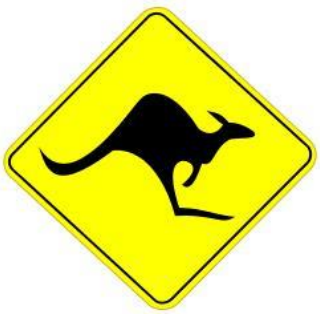

These signs can be seen alongside many roads in WA. What is their message?

PALMS
PRIMARY AUSTRALIAN LITERACY MATHEMATICS AND SCIENCE

Santos & ESWA supporting earth science education

Name _____

Petroglyphs - Student Worksheet

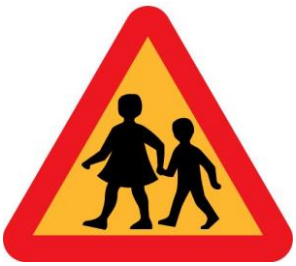

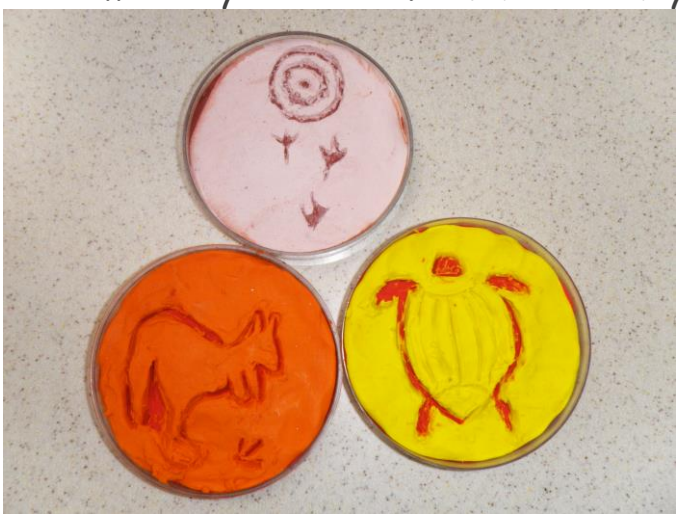

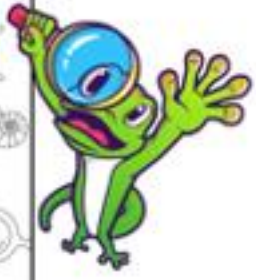

These replica petroglyphs of present day Australian native animals have been made by students. What do they represent?

Top _____

Bottom left _____

Bottom right _____

Name _____

Petroglyphs - Student Worksheet

1.

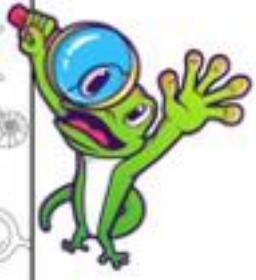

Select an animal which has been introduced into Australia in the last 200 years.
2. Roughly draw your pattern for the petroglyph in the box on the left below.
3. Ask your group what they think it represents.
4. Ask them to suggest improvements to make the image clearer and list the best two suggestions below.
5. Redraw your image incorporating these suggestions on the right.
6. Present your petroglyph to the class and find if they recognise the animal depicted.

Rough image	Improved image
Suggestions	Comments

Name _____

Petroglyphs - Student Worksheet

Materials

- 2 balls of different coloured plasticine. One should be about half the size of the other (Approximately 10mm and 20mm in diameter).
- A sharp pencil, toothpick or nail.
- Old newspaper to protect the desktop

Method

1. Flatten the smaller ball of plasticine between fingers and thumb to make an even, thin disc. This should be as thin as possible.
2. Repeat using the larger ball to make a disc the same size but about twice as thick.
3. Place the thinner disc on top of the thicker one and gently press them down onto the newspaper.

The thin upper layer of plasticine represents the outer weathered layer of the rock and the thicker layer is the unweathered underlying rock.

4.

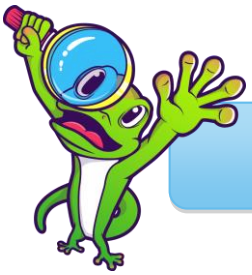

Cut through the upper layer to expose your image

Timeline - Teacher's Notes

Timeline

Many of our students do not realise the length of time that Aboriginal people and their culture have been in Australia. We can interpret changes in their life and culture through what is depicted in their art and how it is depicted. Olary rock art in the Pilbara dates from about 40,000 years. Aboriginal culture is the oldest consistent culture on Earth.
It has been suggested that the "dawn" of European culture is represented by the Lascaux cave paintings dated at about 20,000 years before present or by Saharan rock art at 6 to 8,000 years.

Cultural timeline

Events (ybp = years before present)	
Aboriginal people arrive in Australia	50,000ybp
European cave paintings at Lascaux	20,000ybp
European people arrive in Australia	200ybp
Start of petroglyph art at Murujuga	40,000bp
The great pyramids in Ancient Egypt were built	5,000ybp
Start of formal writing	3,500ybp
Start of formal agriculture in Golden Triangle	5,000ybp
End of the last Ice Age	17,000ybp

Method

1.

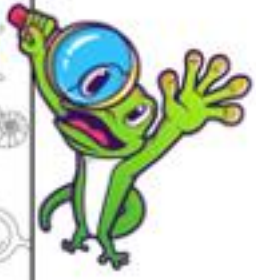

Draw a timeline outline covering all these time periods. It might be easiest to lay the page landscape.

50,000 ybp	40,000 ybp	30,000 ybp	20,000 ybp	10,000y bp

2. Organise these events in time sequence from oldest to most recent. Dates have been rounded to make location on the timeline easier.
3. Place the events on the timeline

Name _____

Timeline - Student Worksheet

Below is a list of important events through human history from which you will create a timeline.

Events (ybp = years before present)

Aboriginal people arrive in Australia	50,000ybp
European cave paintings at Lascaux	20,000ybp
European people arrive in Australia	200ybp
Start of petroglyph art at Murujuga	40,000bp
The great pyramids in Ancient Egypt were built	5,000ybp
Start of formal writing	3,500ybp
Start of formal agriculture in Golden Triangle	5,000ybp
End of the last Ice Age	17,000ybp

Method

1. Draw a timeline outline covering all these time periods. It might be easiest to lay the page landscape.

50,000ybp	40,000ybp	30,000ybp	20,000ybp	10,000ybp

2. Organise these events in time sequence from oldest to most recent. Dates have been rounded to make location on the timeline easier.
3. Place the events on the timeline

PALMS
PRIMARY AUSTRALIAN LITERACY MATHEMATICS AND SCIENCE
Santos & ESWA supporting earth science education

Physical Weathering

This activity can be performed in class or sent home as a Palms Parent Power project, so that parents can follow what is happening in Science this term.

It is very common for students to confuse weathering and erosion. Weathering is the destructive process by which rocks are broken into smaller pieces whereas erosion occurs when these small pieces are moved away from the parent rock.
Weathering can be due to:

1. **Physical processes** E.g. heat from the sun in summer or cold in winter This type of weathering only changes the size of the rock pieces. Frost can shatter damp rocks when the ice expands in cracks within the rock forcing it apart. Physical impact from other rocks or even meteorites can also break down, shatter into dust and even melt rocks.
2. **Chemical processes** E.g. when acid groundwater passing through limestone makes caverns underground.
3. **Biological processes** E.g. when tree roots growing into cracks in rocks force them farther and farther apart until the rock is broken into pieces.

Physical processes do not change the chemistry of the rocks.

Physical weathering due to cold temperatures.

Rock itself is not much affected by cold temperatures but any water trapped in cracks or pores in the rock will expand and force the pores and cracks apart. This is called "frost wedging"

ASIDE: Scientists were fascinated to discover that water actually expands when cooled. When most substances become cooler the kinetic energy of

their molecules decreases reducing their volume. Ice crystals take up more room than water molecules resulting in what is known as "***The anomalous expansion of water***". This explains why wine placed in the freezer to cool should never be left there. The expansion of water in the freezing wine forces out the cork or cracks the bottle!

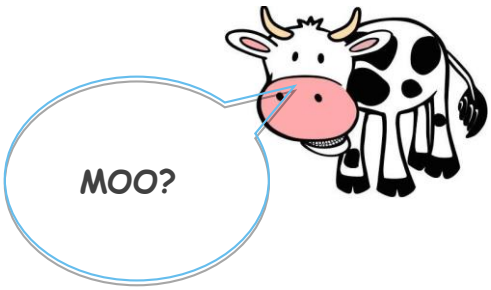

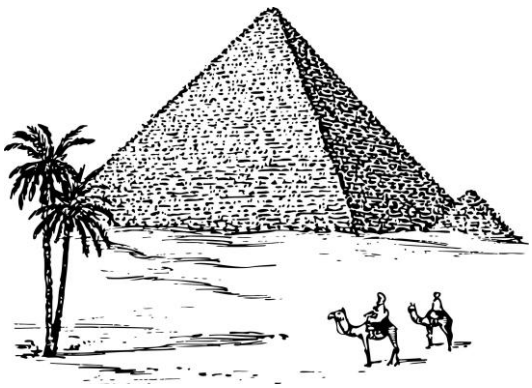

This activity requires empty cool drink bottles and a freezer. I have included a ***PPP*** (Palms Parent Power) worksheet for those students who can take it home and do the experiment with their parents. However, it can also be done in class or as a teacher demonstration.

It is probably a good idea to wash all the bottles in detergent or bleach before using them. Dissolved material in water causes it to freeze at a lower temperature. This is why salt is spread on road surfaces prone to freezing to reduce ice cover.

Good scientific data is observable and measurable.

To ensure this is a "Fair test" we have to ensure that the Cow Moos Softly

Change one thing
Measure one thing
Everything else Stays the Same

Materials per group

- Permanent marker or masking tape
- Ruler
- Two empty clean cool drink bottles
- Water
- Freezer
- Option - calculator

Method

1. Fill both bottles with water to a height of 10 centimetres, and write your group name on the base of each.
2. Place one bottle in the freezer overnight and leave the other in your classroom. The bottle in the classroom is the **CONTROL** against which any change due to freezing can be measured. This bottle is the ***same*** as the experimental bottle but will not be frozen. The bottle to go in the freezer is the **EXPERIMENTAL** bottle.

Predict what you think will happen after the bottle has been in the freezer overnight – answers will vary

3. The next day remove the bottle and measure the height of the ice in the bottle.

Observations

What was the one thing we changed? Temperature of the environment the bottles were in.
What was the one thing we measured? The height of water in the bottle.
Did everything else stay the same? Yes
Is this a "Fair Test?" Yes
What happened to the water level in the frozen bottle? It rose about 1cm.
What was the original height of water before freezing? 10cm
What was the height after freezing? 11cm
What fraction of the original height is this increase? 1/10 or one tenth

Extra for experts

If we had doubled the amount of the water in the experimental bottle would the fraction of increase be twice as much? No it would still be one

tenth of the original volume

Discussion

Water is the only liquid that expands when it gets cooler. How can trapped water freezing break up rocks?

In areas where cold weather causes frost cold can break up rocks and cause the ground to heave up and collapse on thaw. Water is the only substance that expands when it freezes. Earlier scientists would have called this "The anomalous expansion of water". When water molecules cool, unlike other chemicals, molecules rearrange so that they take on a new shape, which unusually (or anomalously) takes up more space than the original liquid. This explains "Frost Heave", when freezing temperatures causes building foundations to rise when the soil expands on freezing and collapses on thaw. Large stones, with water trapped under them slowly migrate upwards to the soil surface. Children on farms used to be sent out into the fields to pick up these stones and leave them at the sides of the fields to make spring ploughing and harrowing easier.

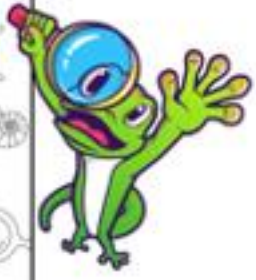

Ancient Egyptians poured water into channels they had chiseled into sandstone to let the cold desert nights split blocks for building the pyramids.

Name _____

Physical Weathering - Student Worksheet

Weathering is the ***destructive*** process by which rocks are broken into smaller pieces whereas erosion occurs when these small pieces are moved away from the parent rock.

Weathering can be due to:

1. **Physical processes** - Heat, cold and impact
2. **Chemical processes** - Dissolving and depositing
3. **Biological processes** - Living things

Physical weathering due to cold temperatures.
Rock itself is not much affected by cold temperatures but any water trapped in cracks or pores in the rock will expand and force the pores and cracks apart. This is called "frost wedging"

Good scientific data is observable and measurable.

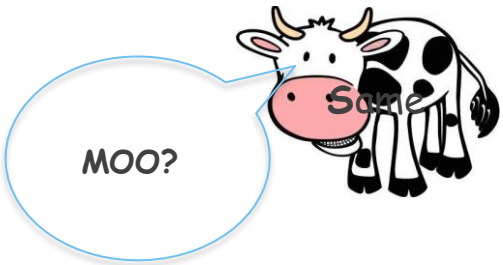

To ensure this is a "Fair test" we have to ensure Cows Moo Softly

Change one thing
Measure one thing
Everything else Stays the

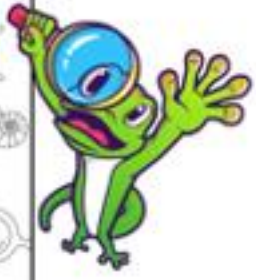

Materials per group

- Permanent marker or masking tape
- Ruler

Name _____

Physical Weathering - Student Worksheet

- Two empty clean cool drink bottles
- Water
- Freezer
- Option – calculator

Method

1. Fill both bottles with water to a height of 10 centimetres, and write your group name on the base of each.
2. Place one bottle in the freezer overnight and leave the other in your classroom. The bottle in the classroom is the **CONTROL** against which any change due to freezing can be measured. This bottle is the ***same*** as the experimental bottle but will not be frozen. The bottle to go in the freezer is the **EXPERIMENTAL** bottle.

Predict what you think will happen after the bottle has been in the freezer overnight

_____

_____

3.

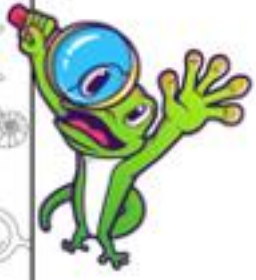

The next day remove the bottle and measure the height of the ice in the bottle.

Name _____

Physical Weathering - Student Worksheet

Observations

What was the **one** thing we changed? _____

What was the **one** thing we measured? _____

_____

Did everything else stay the same? _____

Is this a "Fair Test?" _____

What happened to the water level in the frozen bottle?

_____

What was the original height of water before freezing? _____

What was the height after freezing? _____

What fraction of the original height is this increase?

$$\frac{\text{Increase in height}}{\text{Original height}} \quad \_\_\_\_\_$$

Name _____

Physical Weathering - Student Worksheet

Extra for experts

If we had doubled the amount of the water in the experimental bottle would the fraction of increase be twice as much?

_____

_____

Discussion

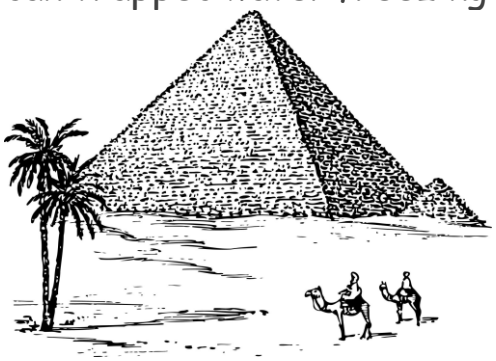

Water is the only liquid that expands when it gets cooler. How can trapped water freezing break up rocks for building stone?

Chemical Weathering - Acid Rain

Although our atmosphere is mostly nitrogen and oxygen, it usually also has about 1/100th or 1% water vapour at sea level. Water can dissolve naturally occurring gases such as carbon dioxide, sulphur dioxide and nitrous oxide to create acids, which can eat away lime rich rocks such as limestone and marble.

Carbon dioxide + water = carbonic acid
Sulphur dioxide + water = sulphuric acid
Nitrous oxide + water = nitric acid

When we place limestone in acid two ***process*** can be observed.

1. The limestone ***dissolves*** in the acid
2. A gas ***evolves***. Carbon dioxide gas can be seen to bubble through the acid. This is also called ***effervescence.***

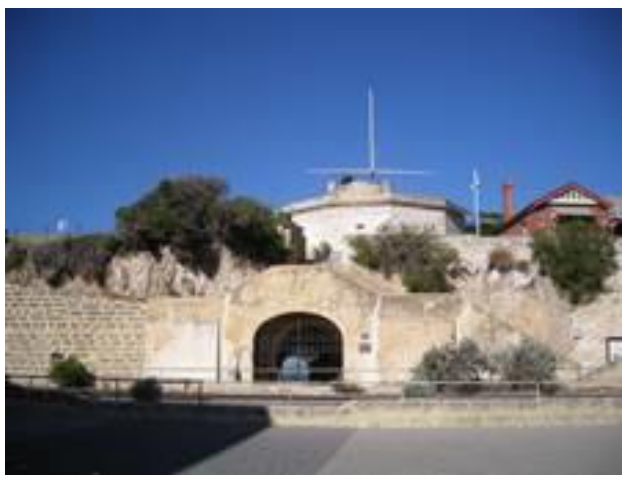

If we burn fossil fuels we increase levels of these acid forming gases and the acid rain weathering process is sped up. Limestone is commonly used to build walls and houses. Many of Fremantle's early houses were built of limestone blocks.

The limestone prison, retaining walls and tunnel in Fremantle

.

Overseas, in Rome and Athens, very much older cities that were built of marble or limestone, have been extensively damaged due to acid rain. The famous statue of David by Michelangelo has been replaced by a replica to stop the damaging effects of acid rain. Traffic is excluded from some town centres because car exhaust creates acid forming gases.

NOTE: most of our coastal limestone is sandy limestone. When the acid dissolves lime the sand falls out.

Materials

- Two lumps of limestone (or cement can be used as it is partly made from limestone)
- Two clear drinking glasses, jam jars or Petri dishes
- 2 cups of vinegar (acetic acid)

Method

1. Place the first piece of limestone in plain water. This is the **CONTROL** against which any change is measured
2. Place the second piece of limestone in vinegar to the same height as the first. This is the experiment where we expect change.
3. Leave the experiment for 5 minutes so that the acid can fill any air spaces in the rocks.
4. Observe any changes
5. Leave for a day and repeat your observations

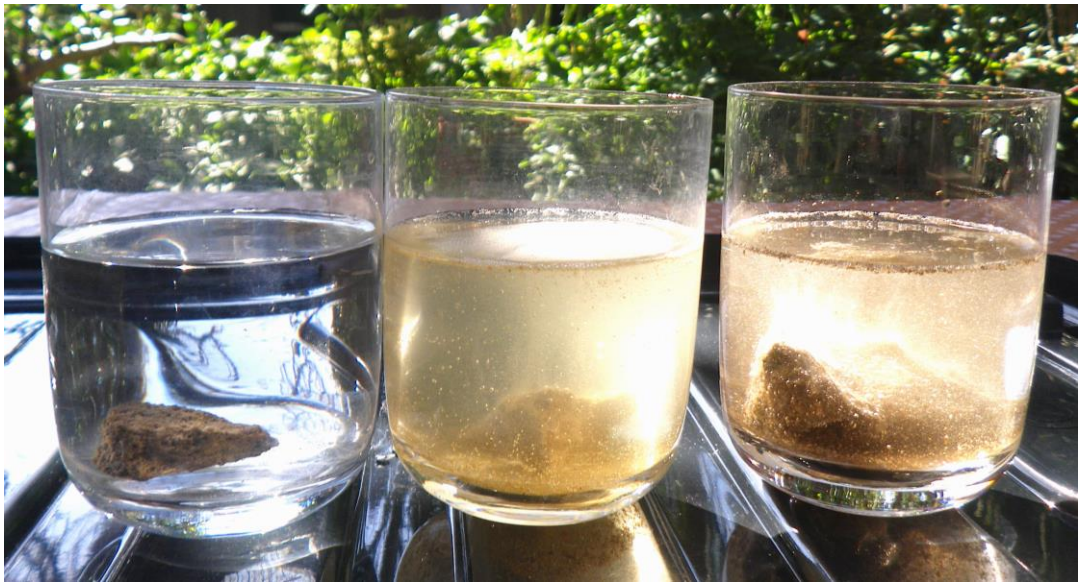

Limestone & water **limestone & acetic acid** **Cement & acetic acid**

Observations

Limestone/cement and water The limestone/cement did not dissolve and the water remained still.

Limestone/cement and acid The limestone started to dissolve in the acid. Sand grains fell out and fell to the bottom of the glass. Bubbles of gas rose to the surface/ the limestone effervesced.

Discussion

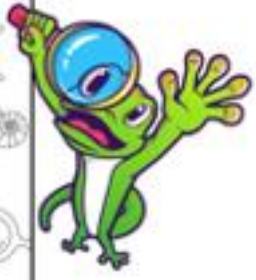

Why are ancient Greek marble statues removed from their temples, replaced by copies and kept in closed rooms in museums? They were being damaged by acid rain.

Acid rain also kills growing plants and harms animals, including humans.

Name _____

Chemical Weathering - Student Worksheet

Chemical Weathering - Acid Rain

Water in the atmosphere can dissolve naturally occurring gases such as carbon dioxide, sulphur dioxide and nitrous oxide to create acid rain, which can eat away lime rich rocks such as limestone and marble. Burning fossil fuels such as petrol, gas and coal releases these gases.

Carbon dioxide + water = carbonic acid
Sulfur dioxide + water = sulfuric acid
Nitrous oxide + water= nitric acid

When we place limestone or marble in acid two ***process*** can be observed.

1. The limestone ***dissolves*** in the acid
2. A gas ***evolves***. Carbon dioxide gas can be seen to bubble through the acid. This is also called ***effervescence***.

Many of Fremantle's early houses were built of limestone blocks.

Name _____

Chemical Weathering - Student Worksheet

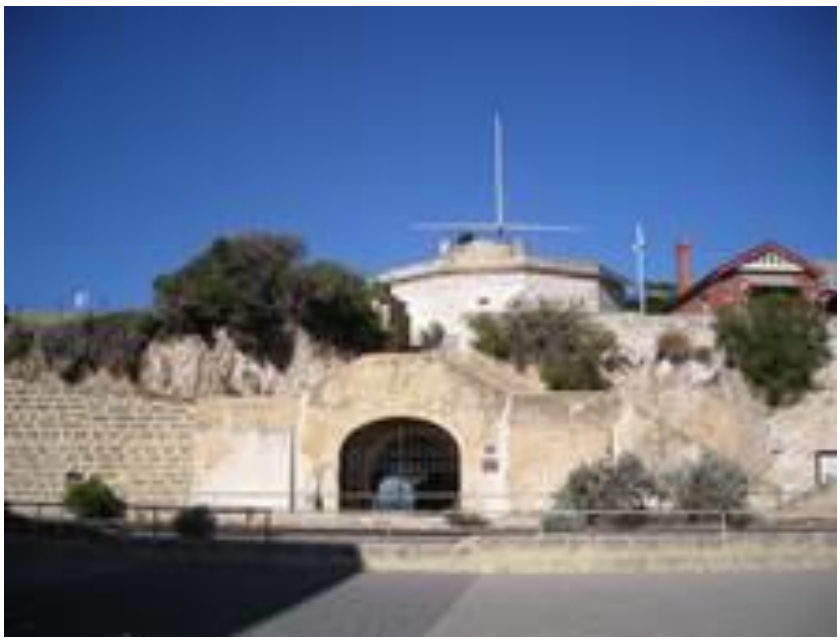

The limestone prison, retaining walls and tunnel in Fremantle

Materials

- Two small lumps of limestone
- Two clear drinking glasses, jam jars or Petri dishes
- 2 cups of vinegar (acetic acid)

Method

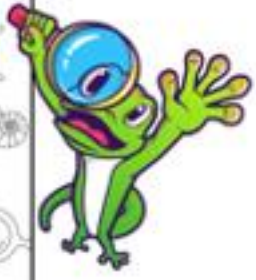

1. Place the first piece of limestone in plain water. This is the **CONTROL** against which any change is measured
2. Place the second piece of limestone in vinegar to the same height as the first. This is the **EXPERIMENT** where we expect change.
3. Leave the experiment for 5 minutes so that the acid can fill any spaces in the rocks and drive out air.

Name _____

Chemical Weathering - Student Worksheet

4. Observe any changes
5. Leave for a day and repeat your observations

Observations

Limestone/cement and water

_____

_____

Limestone/cement and acid

_____

_____

Discussion

Why are ancient Greek marble statues removed from their temples, replaced by copies and kept in closed rooms in museums?

_____

_____

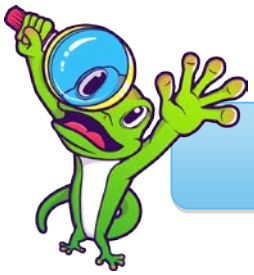

Oxidation - Teacher's Notes

Chemical Weathering - Oxidation

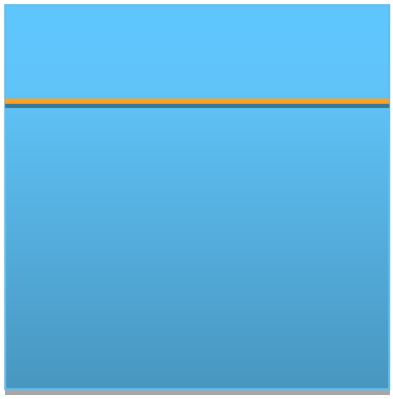

Composition of dry air

Nitrogen	78.09%
Oxygen	20.95%
Argon	0.93%
Carbon Dioxide	0.93%
Others	0.03%

Students often talk about breathing in oxygen but the air we breathe is not all oxygen. Indeed about 4/5 of it is nitrogen and most of the rest is oxygen. If the square on the left was air, mark off and label how much of it would be nitrogen and how much oxygen.

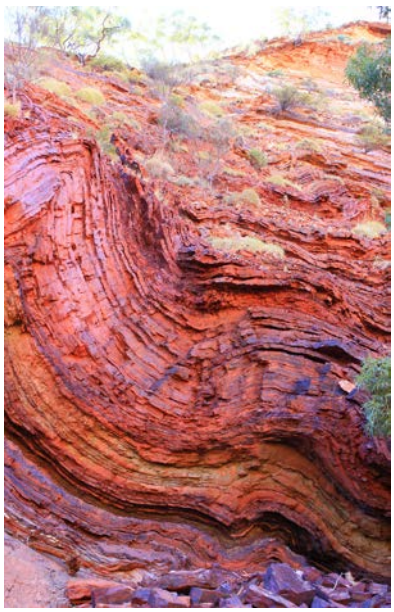

Nitrogen is very important, as it does not easily bond with other elements. Oxygen is mostly released when green plants make food. Earth's very early atmosphere had only 0.2% oxygen because simple bacterial mats similar to the stromatolites we can see now at Shark Bay, produced oxygen through photosynthesis. This restricted the development of complex life forms, which would have needed more oxygen. When volcanoes erupted during those times their iron rich lava flows would not have been oxidised (rusted) away. This created the conditions, which made our wonderful Banded Iron Formations in this state's north, which are the source of rich iron ore for export.

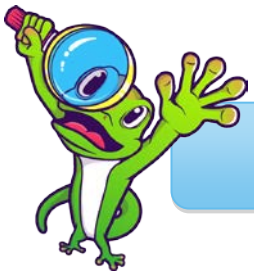

Oxidation - Teacher's Notes

As plants increased in numbers populating the oceans our atmospheric oxygen levels rose first to 2% about 540 million years ago, then higher. This corresponds to the appearance of complex creatures with hard skeletons in our oceans. With the increase of oxygen, iron rich deposits could no longer be made.

Half of the oxygen in our present atmosphere is still produced by tiny marine plankton and algae. The level of oxygen in the atmosphere is critical to the survival of living organisms. At 15% oxygen fires will not burn whereas at 25% organics (living things including ourselves) would spontaneously combust!

Curious coins

Metal mixes (alloys) for coins are chosen because they are fairly resistant to oxidation. However they weather faster than most rocks!

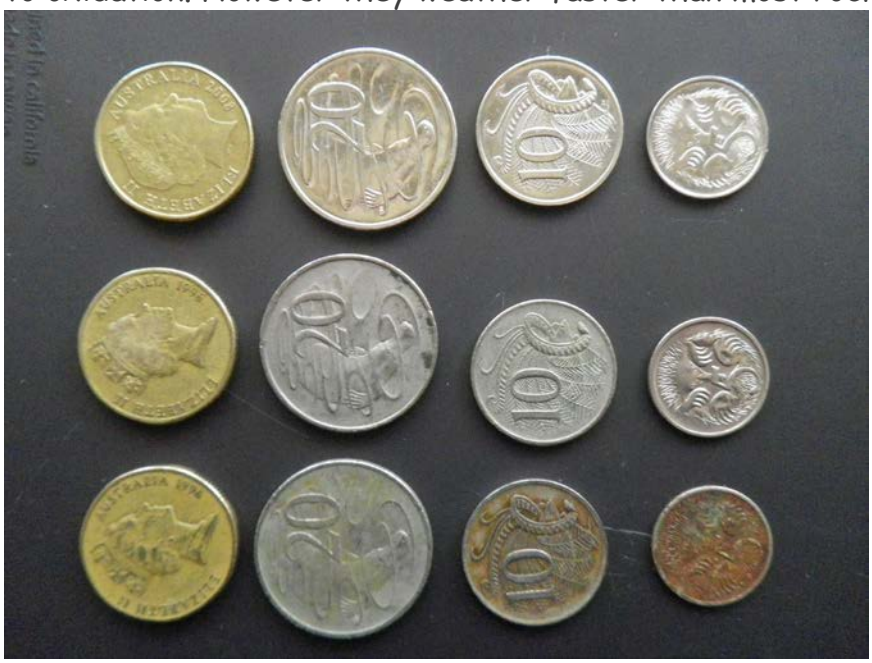

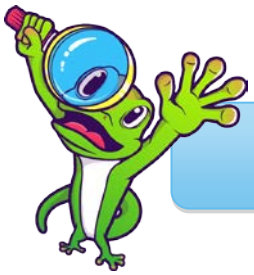

Older to Younger

Draw an arrow indicating the direction of oldest to youngest.

Oxidation - Teacher's Notes

What clues did you use to guide you? Change in reflection/shininess, damage to rim, change in colour.
What other clues could you have used? Coins have their date stamped on them.

EXTRA for EXPERTS - (This has not been included in the student worksheet – could be a good discussion point)
What does painting houses have to do with weathering? Painting protects wood and iron by isolating it from weathering due to oxidation, fungal and bacterial attack, which can rot wood.
If your classroom has aluminium windows, rub your finger on the surface and the white dust that rubs off is aluminium oxide. This layer of dust actually protects the underlying aluminium from oxygenation.

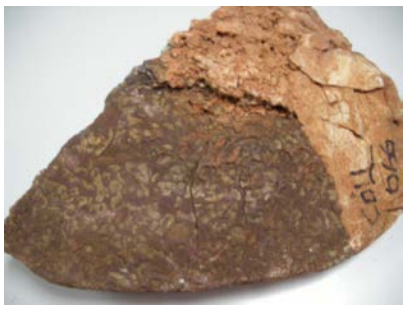

Oxygen in our atmosphere bonds with our rocks and helps break them down. The process may take several thousand years or more. If you break open a weathered rock you can see its unweathered core. Note the light weathered crust on this mudstone from behind Geraldton.

The student worksheets show some amazingly coloured Banded Iron formation rocks from the Hamersley Range.

Oxidation - Teacher's Notes

Label the weathered and un-weathered parts of the following rocks.

Picture	Comment
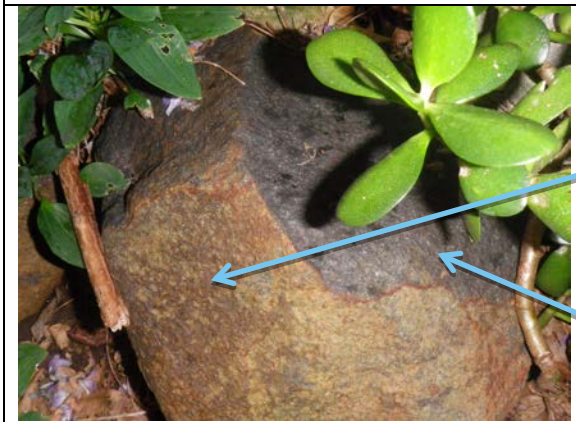	Dolerite (an igneous rock) from near Northam Weathered outer edge is orangey brown caused by the iron in the rock rusting (oxidising). Unweathered dark core.
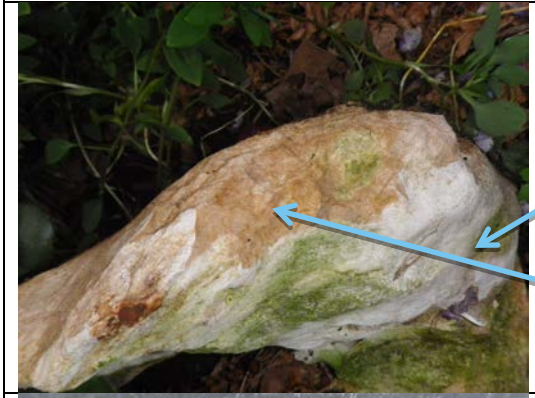	Yellow coastal Tamala Limestone from Fremantle The white weathered fine grained outer weathered rim has been colonised by green moss. The inner unweathered rock is yellowish.
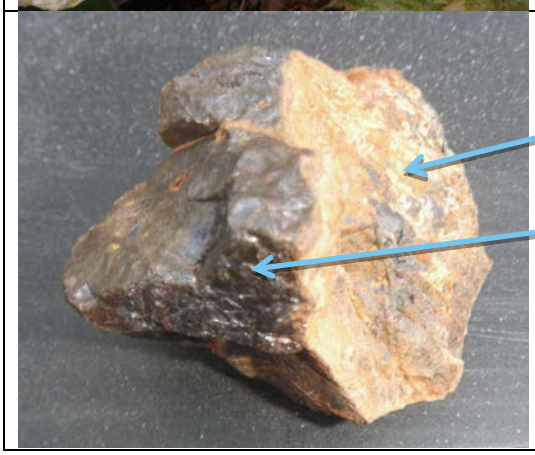	Chert from the Pilbara. The white outer crust is weathered. The silica and iron rich core is darker and un-weathered

Name _____

Oxidation - Student Worksheet

Chemical Weathering - Oxidation

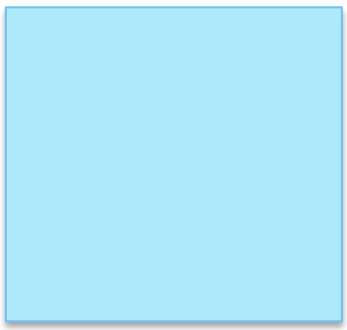

The air we breathe is not all oxygen. Indeed about 4/5 of it is the gas nitrogen. The rest is oxygen and small amounts of other gases, such as argon and carbon dioxide.
If the square on the left was air, mark off and label how much of it would be nitrogen and how much oxygen.

A major source of oxygen is green plants. Oxygen finds it easy to bond with other chemicals. You have probably noticed how easily unpainted iron rusts in the open air. Many rocks contain iron. Metal coins can also age (weather) due to oxygen in the atmosphere.

Curious coins

Draw an arrow beside the picture below indicating the direction of oldest to youngest coins.

Name _____

Oxidation - Student Worksheet

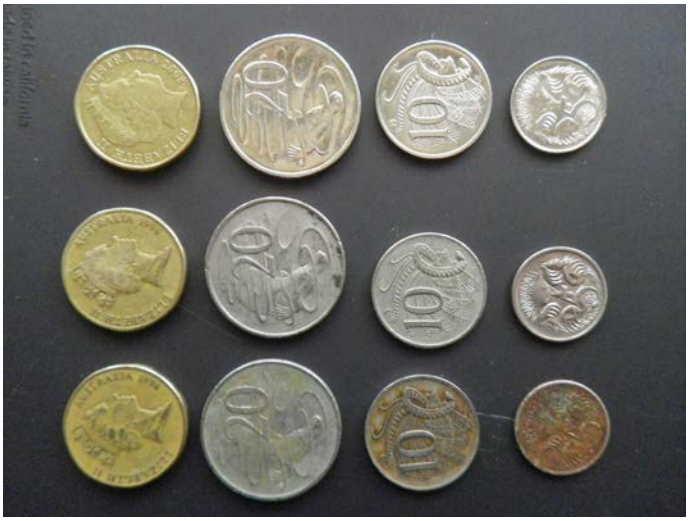

What clues <u>in the picture</u> did you use to guide you?

_____

_____

What other clues could you have used?

_____

_____

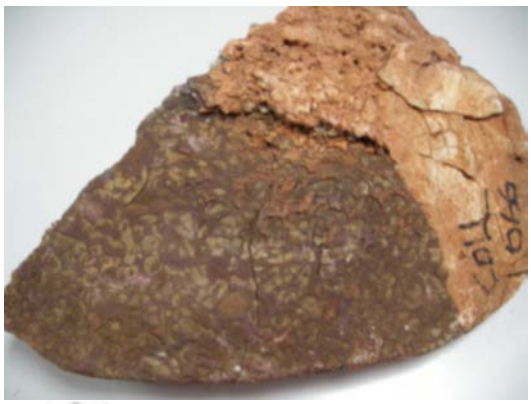

Rocks are made up of minerals, which contain metal elements. These can be oxidised when exposed to the air. This process can take thousands or even millions

PALMS
PRIMARY AUSTRALIAN LITERACY MATHEMATICS AND SCIENCE
Santos & ESWA supporting earth science education

Name _____

Oxidation - Student Worksheet

of years. The lighter rusty, crusty rind on the outside of part of the rock pictured above is due to oxidation weathering.

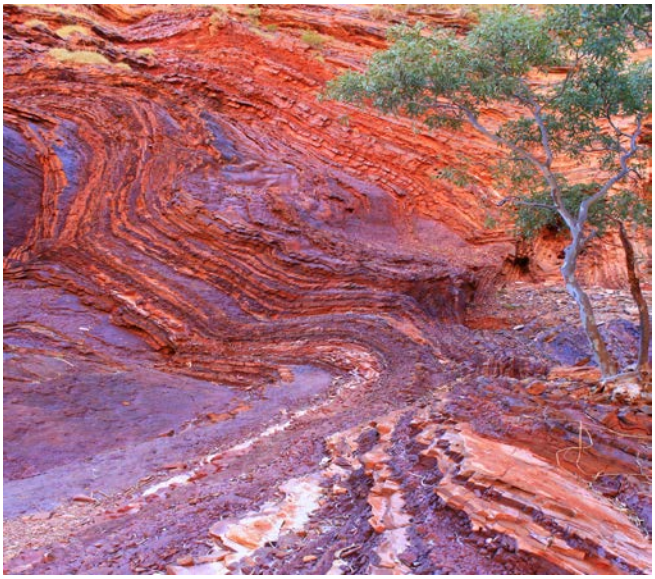

These amazing bands of purple, red and orange colour in rock from the Hammersley Ranges are due to oxidation of beds rich in iron and manganese.

Name _____

Oxidation - Student Worksheet

Label the weathered and un-weathered parts of the rocks below

Picture	Comment and labels
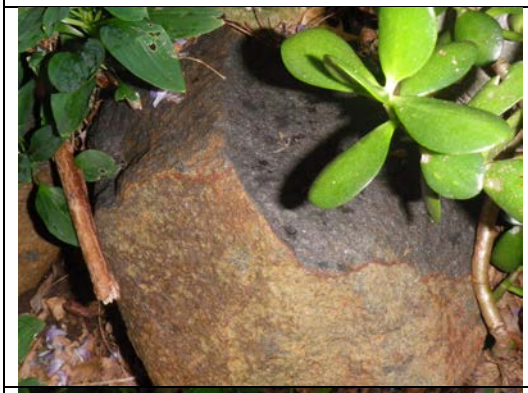	Dolerite (an igneous rock) from near Northam
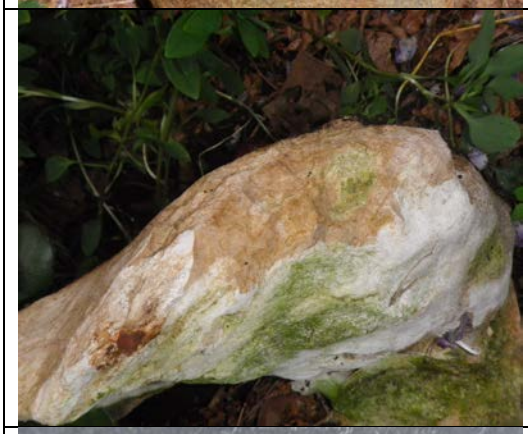	Yellow coastal Tamala Limestone from Fremantle
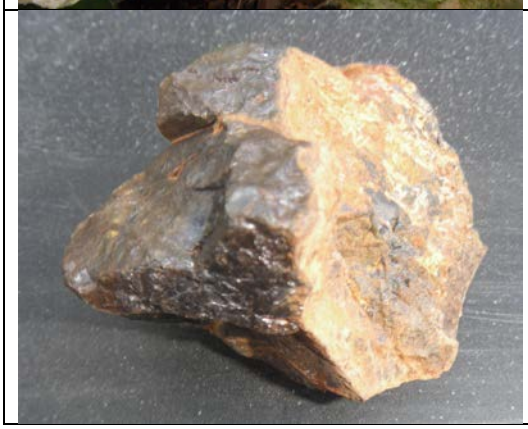	Chert from the Pilbara.

PALMS
PRIMARY AUSTRALIAN LITERACY MATHEMATICS AND SCIENCE
Santos & ESWA supporting earth science education

Biological Weathering

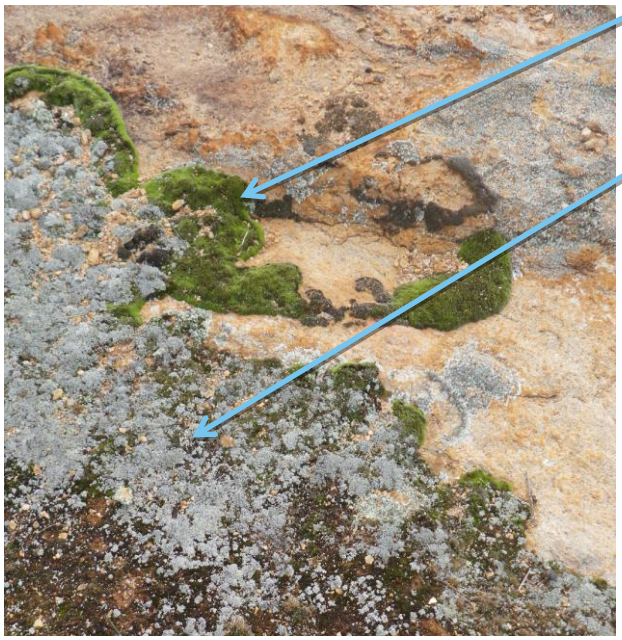

Mosses and lichen (pictured) are often the first of a series of colonising plants that break down rocks. These ancient simple plants use their roots to exploit any cracks or weakness in rocks to break them into sand and gravel. Sand and gravel is then colonised by more complex plants such as sundews and flowering plants.
Mosses and lichens need constant moisture because they have very simple root systems.

Moss and lichen on a rock near Wyalcatchem

Moss Graffiti

Select an outside wall in your school that does not get too hot or use an old piece of plasterboard. If you are using a wall, it is a good idea to inform school management and the cleaners first or your living graffiti may be cleaned off! There is no student worksheet for this but many short You Tube clips are available.

Materials

- A bucket half full of water
- About a handful of moss. (Look between the cracks of pavers or on the south side of walls and trees)
- Half a tub of yoghurt

- A blender or very hard working student with scissors
- A thick paint brush
- A water spray bottle

Method

1. Wash all the soil and grit out of the moss by sloshing it about in a bucket of water.
2. Blend the yoghurt and moss together.
3. You may need to add a little water to mix the green sludge to a paint-like consistency
4. Thickly paint a message in sludge on the wall or plasterboard. (Earth Science ROCKS!)
5. Spray with water to keep damp
6. Your success depends on local climate. Moss likes cool damp air.

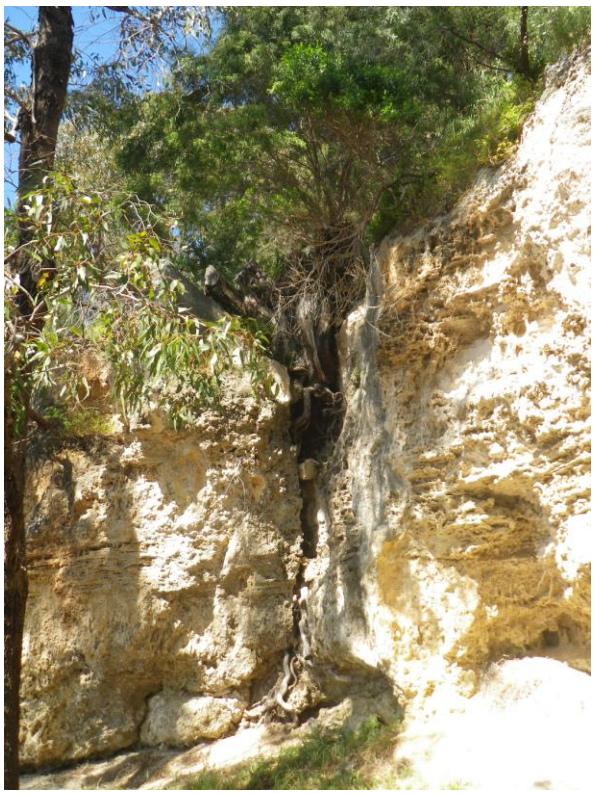

Root systems are very efficient at slowly moving apart rocks. This tree root has prized apart the limestone cliff in Mosman Park on the Swan River.
This crack in coastal limestone may have taken a couple hundred years to reach its present size.

There may be areas in your schoolyard or on the pavement outside your school where tree roots are splitting sealed pathways or games areas.

Erosion by Wind and Water

The two main vectors (carriers) for erosion are wind and water. In both cases the erosive forces are strongest near the base of the flow. Soil that is damp and held together by plant roots is least likely to be eroded. This activity is best done outside on grass or in the sink or trough.

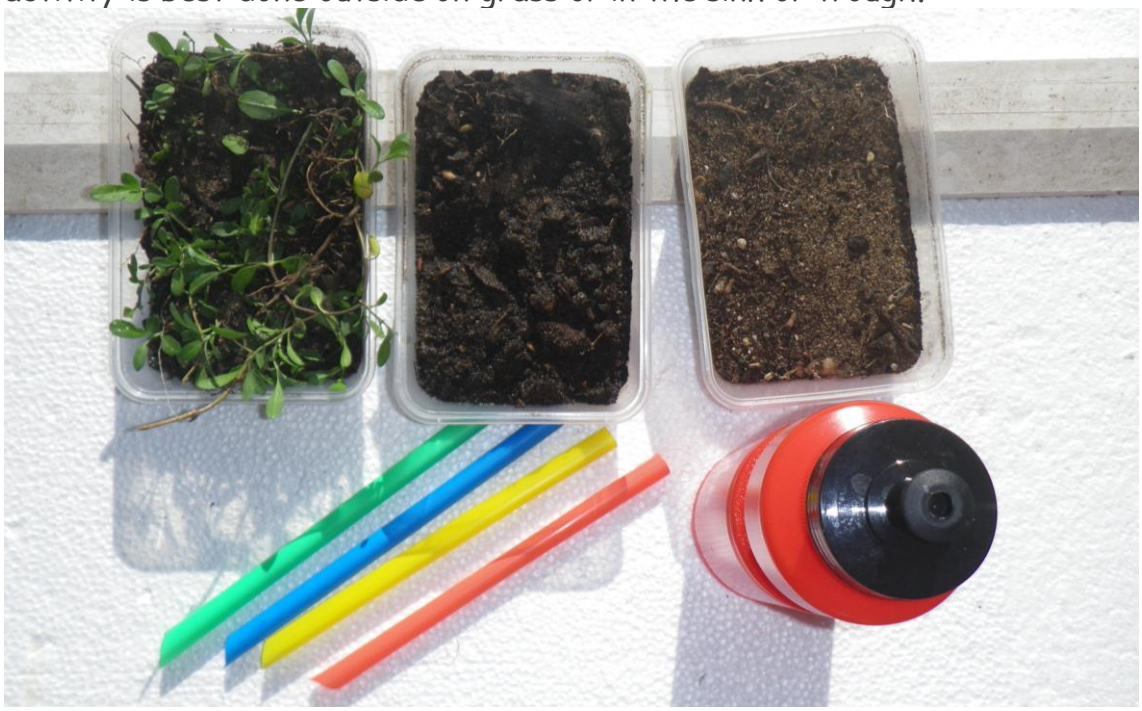

Materials

- A take away container of dry soil.
- A take away container of wet soil.
- A sod of turf/grass or other closely grown vegetation in a take away container.
- Something to raise one end of the containers. I used an old piece of wood.
- Two straws.
- A jug of water or drinking water bottle.

- Two student demonstrators.

Method

1. Set up your containers so that they have a drainage hole at one end and are slightly raised at the other.
2. The demonstrators take turns to blow on the contents of all three containers. This is modeling wind erosion.
3. Note what happened in the table below.
4. The demonstrators trickle water onto the top of the contents of all three containers. This is modeling water erosion.
5. Note what happened in the table below.

Observations

Content of container	Wind erosion	Water erosion
Dry soil	The soil blew away	The soil washed away
Wet soil	Less soil blew away	Less soil washed away
Turf	Very little soil blew away	Very little soil washed away

Discussion

Which container was most resistant to erosion? The turf/grassed one.
Why did we have two demonstrators instead of just one? In Science we repeat our experiments to provide more accurate results.
If we found an area suffering from erosion. What would the results of this experiment suggest we should do to make things better? Plant more plants to hold the soil together.
Some students may have seen re-vegetation sites near the beach, at reclaimed industrial areas or mine sites.

Extra for experts

You can extend this activity by examining the colour of water draining from the containers.

Dry soil	Lots of dusty coloured water quickly drains away. Dry soil has little water retention.
Wet soil	Less but more strongly coloured water drains away. Wet soil already has some water which has absorbed material and been coloured by it.
Turf	Mostly clear water drains away but less than either than the other two containers.

Banks of vegetation are used for initially purifying industrial waste water.

Name _____

Erosion by Wind and Water - Student Worksheet

The two main vectors (carriers) for erosion are wind and water. In both cases the erosive forces are strongest near the base of the flow.

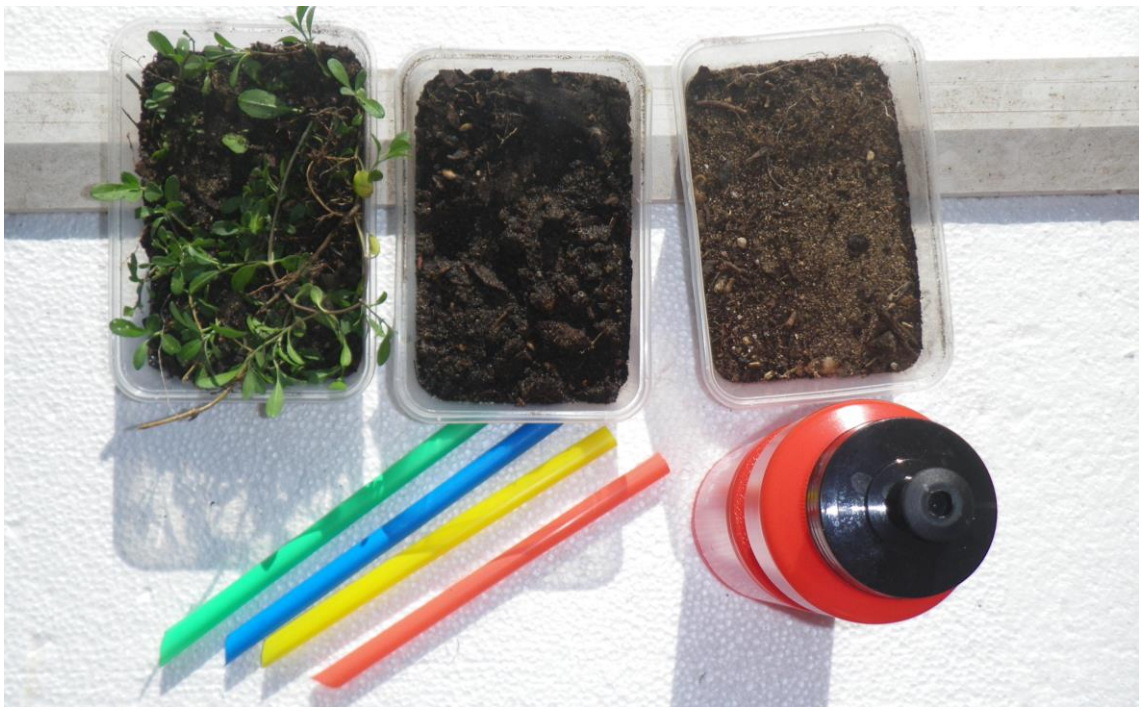

Materials

- A take away container of dry soil.
- A take away container of wet soil.
- A sod of turf/grass in a take away container.
- Something to raise one end of the containers.
- Two straws.
- A jug of water or drinking water bottle.
- Two student demonstrators.

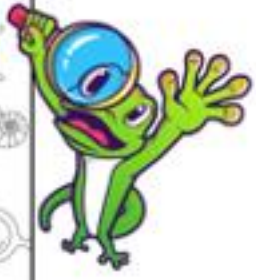

Name _____

Erosion by Wind and Water - Student Worksheet

Method

1.

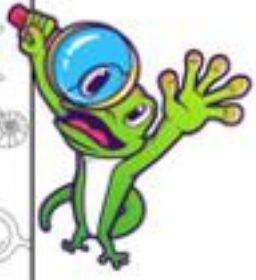

Set up your containers so that they have a drainage hole at one end and are slightly raised at the other.
2. The demonstrators take turns to blow on the contents of all three containers. This is modeling wind erosion.
3. Note what happened in the table below.
4. The demonstrators trickle water onto the top of the contents of all three containers. This is modeling water erosion.
5. Note what happened in the table below.

Observations

Content of container	Wind erosion	Water erosion
Dry soil		
Wet soil		
Turf		

Name _____

Erosion by Wind and Water - Student Worksheet

Discussion

Which container was most resistant to erosion?

_____

Why did we have two demonstrators instead of just one?

_____

_____

If we found an area suffering from erosion. What would the results of this experiment suggest we should do to make things better?

_____

_____

_____

_____

Rainwater at Home

Rainwater falling on the garden or the bush usually seeps into the soil. Built structures like houses, schools, supermarkets, roads and parking lots can collect rainfall and channel it into a fast flowing stream of water that can cause soil erosion.

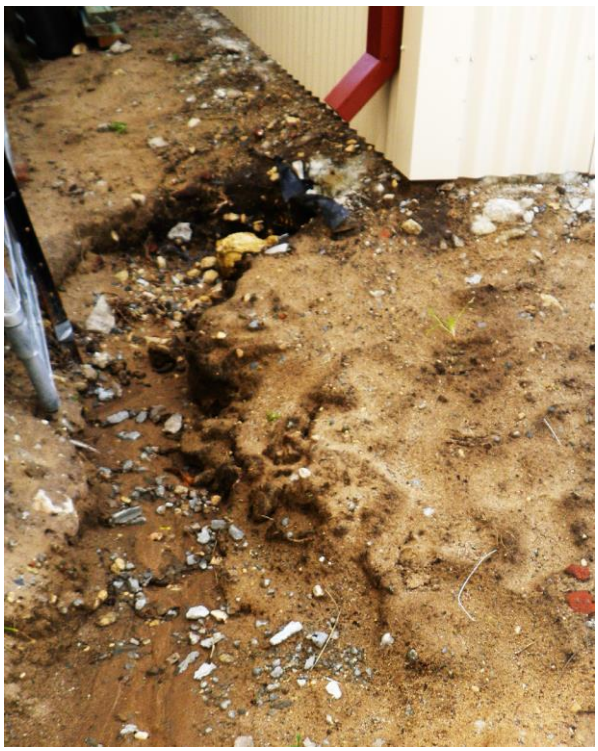

All the rainwater from the roof of our houses is collected in gutters and then channeled into downpipes. During the drop from the roof to ground level, water gains a lot of energy and erosive power.
A near neighbor recently built a garage in their back garden. Before they had time to dig proper drains and sink wells where the downpipes met the ground it rained heavily. The damage under just one downpipe can be seen in the photograph on the right. Rushing water carried away part of their back garden and spread it downhill through the back lane. The fence between them and their neighbour was undercut, and became unstable. Worse still, some water started eroding away the foundation pad of the new garage.

What did they have to do to solve this problem and save their new garage?
They would have had to dig soak wells under the downpipes or channel the

rainwater into drains.

Are there any eroded areas around downpipes in your school? (very likely)
Where are they? (list of locations)

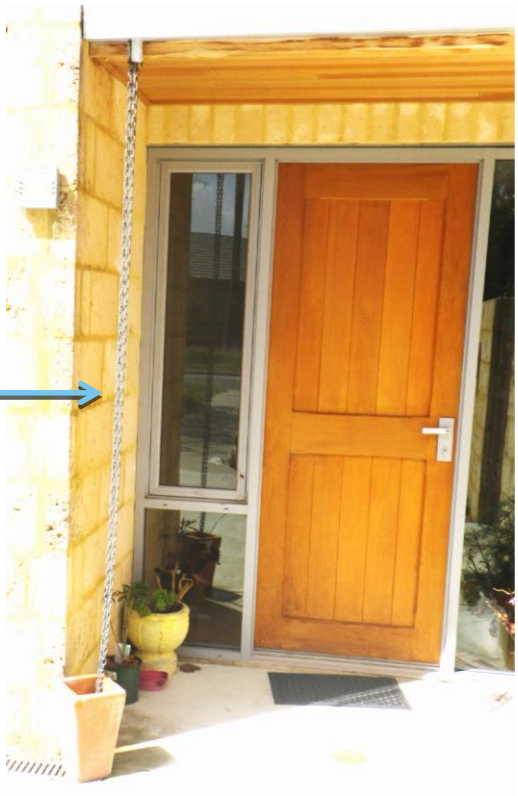

If there is only a little water collected, or if a drain or soak cannot be built, then a rain chain can be used to slow down the falling water and therefore erosion. The photograph on the left shows how a chain to the left of the door diverts water from a small roof over the front door.

Often the bottom of the chain is placed in a plant pot or urn filled with pebbles to further break the impact of the falling water.
Link chains are not as effective as cup chains.
The sound of splashing water is a feature of Japanese gardens. Some landscape gardeners also hang chains from tree branches because they like the sound of splashing water. There is a short simple STEM activity on making rain chains in this package.

Why do we not use rain chains to help stop water erosion all the time?
Rain chains can only carry a little water, much less than downpipes. If there is a lot of water it just cascades down and causes erosion.

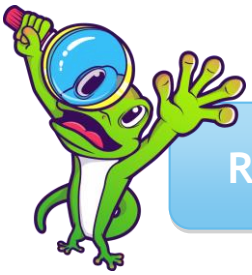

Rainwater at Home - Teacher's Notes

ACTIVITY - To test the effectiveness of a water chain

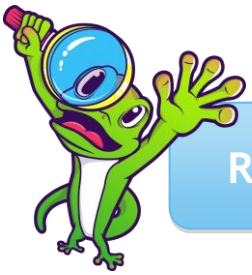

(A diagram is given at the end of this activity)

Materials per group

- A small empty cool drink bottle with the cap removed and the bottom cut off (pre-prepared - a bread knife works well).
- A length of chain or knotted rope. A dog's lead can also be used
- A measuring jug
- A piece of string
- Water
- Sandpit or garden bed with level ground
- A ruler

Method

To make the Control

1. Fill the jug with 250ml of water
2. Stand in the sandpit holding the bottle upside down. Extend your arm so your feet do not get wet.
3. Measure so that the bottom of the bottle is half a metre above ground level.
4. Pour the water into the upturned bottle and observe and measure any changes at ground level. A simple sketch or photograph may help This is the measurement and observations against which any change due to the chain will be measured. This is the CONTROL

To make the experiment

1. Tie the string to the pencil and thread it through the bottle
2. Tie the chain to the string
3. Refill the jug with 250ml water and hold the bottle and chain above a new piece of ground
4. Empty the water into the bottle and observe the effect of falling water on the ground when it has passed over a chain.

Repeat the experiment for a more accurate result.

Rainwater at Home - Teacher's Notes

Observations

Bottle	Bottle + chain	Measurements

The chain breaks the impact of falling water and makes a much shallower and wider spread depression rather than the deep hole eroded by the bottle (downpipe). The drops have less erosive energy and are splattered over a wider area

There is a short delightful video on YouTube demonstrating 20 creative water chains including ones featuring plastic plant pots and pinecones.
https://www.**youtube**.com/watch?v=F1_RRV1OPjQ
Some other suggestions for experiments could be plastic cups along garden twine, knotted and plaited plastic shopping bags, empty tins and yoghurt tubs,
The strengths and weaknesses of each trial material could be discovered by groups of students in the short STEM experiment at the end this package.

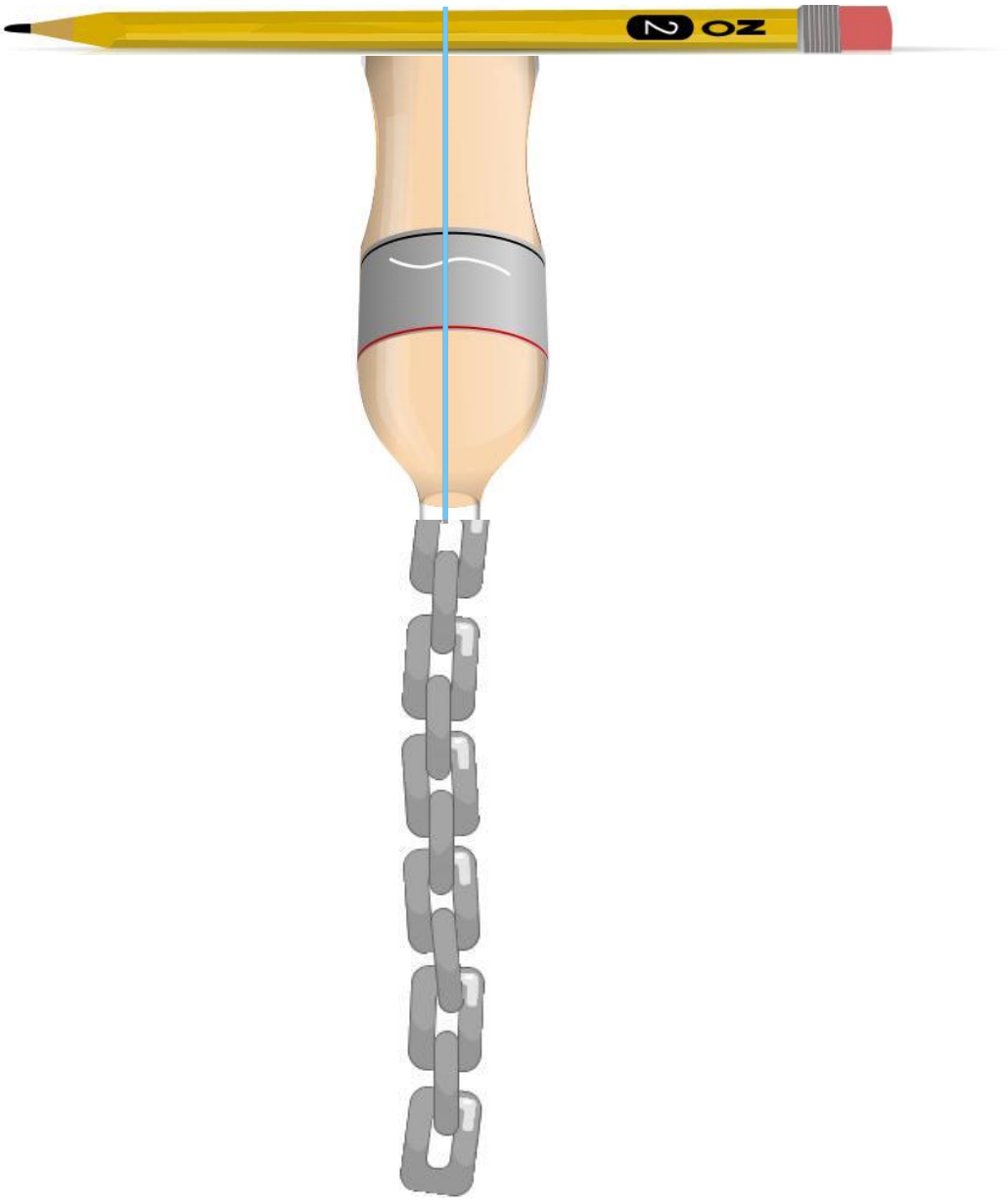
2 OZ

Name _____

Rainwater at Home - Student Worksheet

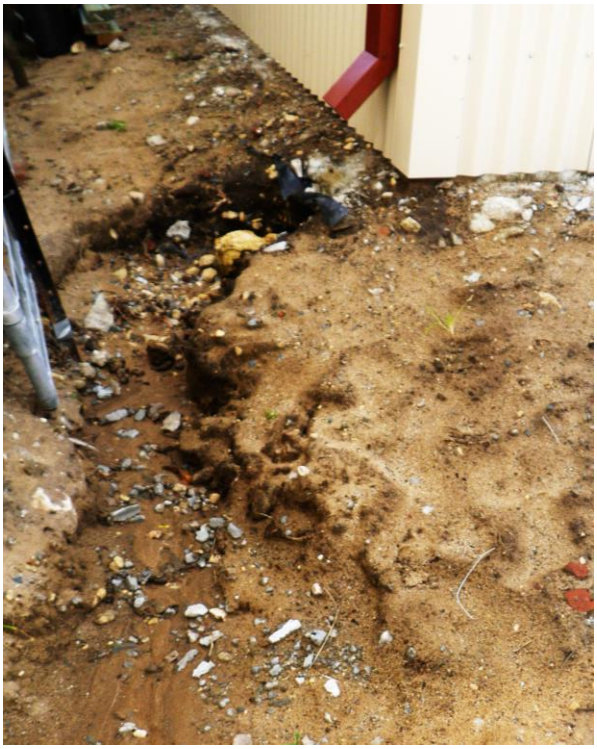

A near neighbour recently built a garage in their back garden. Before they had time to dig proper drains and sink wells where the downpipes met the ground it rained heavily. The damage under just one downpipe can be seen in the photograph on the right. Rushing water carried away part of their back garden and spread it downhill through the back lane. The fence between them and their neighbour was undercut and became unstable. Worse still, some water started eroding away the foundation pad of the new garage.

What did they have to do to solve this problem and save their new garage?

_____

_____

Are there any eroded areas around downpipes in your school?

_____

Name _____

Rainwater at Home - Student Worksheet

Where are they?

_____

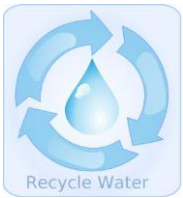

Is any of the water from the school's roof saved at your school?

_____

If there is only a little water collected, or if a drain or soak well cannot be built, then a rain chain can be used to slow down the rate of water falling and erosion.

Why do we not use rain chains to help stop water erosion all the time?

_____

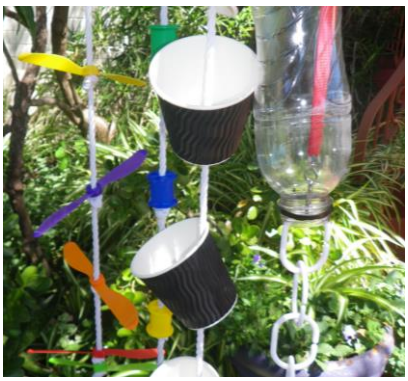

Rain chains

Name _____

Rainwater at Home - Student Worksheet

***ACTIVITY* - To test the effectiveness of a rain chain**

Materials per group

- A small empty cool drink bottle with the cap removed and the bottom cut off
- A length of chain or knotted rope.
- A piece of string
- A jug
- Water
- Sandpit or garden bed with level ground
- A ruler

Method

To make the Control

1. Fill the jug with 250ml of water.
2. Stand in the sandpit holding the bottle upside down. Extend your arm so your feet do not get wet.
3. Measure so that the bottom of the bottle is half a metre above ground level.
4. Pour the water into the upturned bottle and observe and measure any changes at ground level. This is the **CONTROL.**

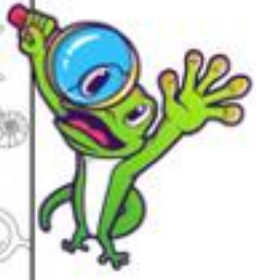

To make the experiment model

1. Tie the string to the pencil and thread it through the bottle.
2. Tie the chain to the string.

Name _____

Rainwater at Home - Student Worksheet

3. Refill the jug with 250ml water and hold the bottle and chain above a new piece of ground.
4. Empty the water into the bottle and observe the effect of falling water on the ground when it has passed over a chain.

Repeat the experiment if you want to get a more accurate result.

Observations

Bottle	Bottle +chain	Measurements
First test		
Second test		

Conclusion

What does the data above suggest about the usefulness of the rain chain?

_____

_____

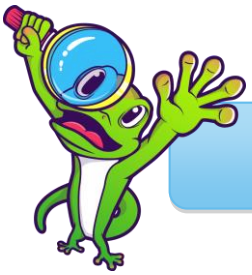

Dirt Roads - Teacher's Notes

Dirt Roads

Activity: Dirt Road Rules

Materials per group

- Access to sandpit
- Watering can or bottle of water with holes in base to create a sprinkler. Thumbtacks pierce the thinner sections of the base easily.

Method

1. Ask students to use their hands to scoop out a level stretch of road into the surface of the sandpit.
2. Rain about 200mL of water over the surface.
3. Observe and either photograph the effect of rain on the surface or describe it in words.
4. Ask the students to make a raised flat road of compacted sand and observe the effects of rain.
5. Repeat, but make the road surface slightly domed to shed water from the center of the road. Compact the sand well.

Which design is most efficient in shedding water from the road surface?

Road design	Observations
1. Road cut into surface	Filled with water - boggy
2. Flat raised road	Some water run off but still boggy
3. Domed raised road	Efficiently shed rain

Suggest improvements in this design. Better compaction, gravel would drain better, many small gutters leading away to stop water flow building up and erosion increasing.

Why are dirt roads often closed after heavy rain?

The surface can be ruined by vehicle tracks being cut into the muddy surface and then hardened.

Dirt Roads - Teacher's Notes

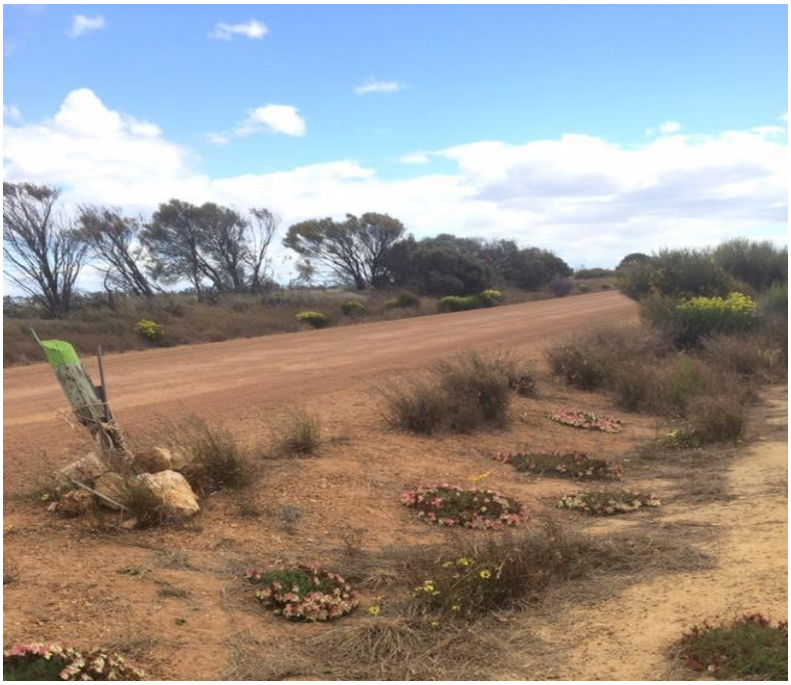

Why is the level of the road above the level of the adjoining countryside? To allow rain water to drain away

Why has gravel been added to the road surface? To make it harder for vehicle tyres and to make it more difficult to erode by wind and rain

Why are there wreaths of wildflowers growing alongside the road in the gutters? Any water from the road drains into these gullies and keeps plants well watered.

Teachers may like to suggest that students research Len Beadell, an Australian hero who built the Gun Barrel Highway to support Australian and Commonwealth rocket development from the mid-1950s. The track is named after his construction party who aimed to build roads straight as a gun barrel. His famous book "Too long in the bush" is a pleasure to read.

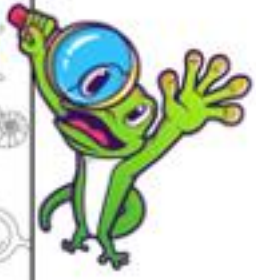

Name _____

Dirt Roads - Student Worksheet

Activity: Dirt Road Rules

Materials per group

- Access to sandpit
- Watering can or bottle of water with holes in base to create a sprinkler.

Method

1. Use your hands to scoop out a level stretch of road into the surface of the sandpit.
2. "Rain" about 200mL of water over the surface of the excavated road.
3. Observe and either photograph the effect of rain on the surface or describe it in words in the table provided.
4. Make a raised flat road of compacted sand. And observe the effects of rain.
5. Repeat, but make the road surface slightly domed to shed water from the center of the road. Compact the sand well.

Which design is most efficient in shedding water from the road surface?

Road design	Observations
1. Road cut into surface	

Name _____

Dirt Roads - Student Worksheet

2. Flat raised road	
3. Domed raised road	

Suggest improvements in this design.

_____

_____

_____

Why are dirt roads often closed after heavy rain?

_____

_____

_____

Name _____

Dirt Roads - Student Worksheet

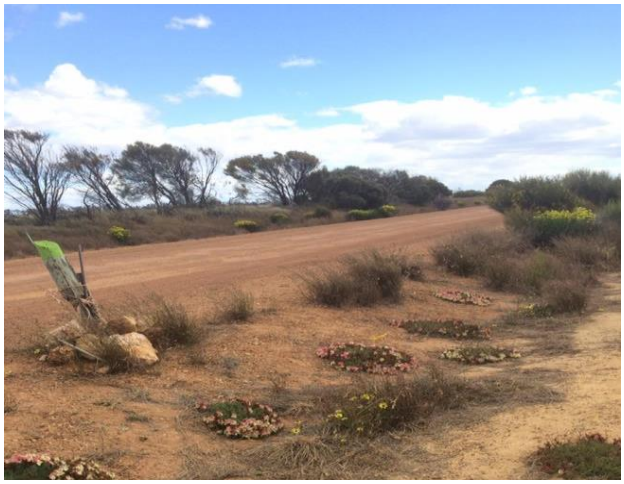

Why is the level of the road above the level of the adjoining countryside?

_____

_____

Why has gravel been added to the road surface?

_____

_____

Why are there wreaths of wildflowers growing alongside the road in the gutters?

_____

_____

City Lanes

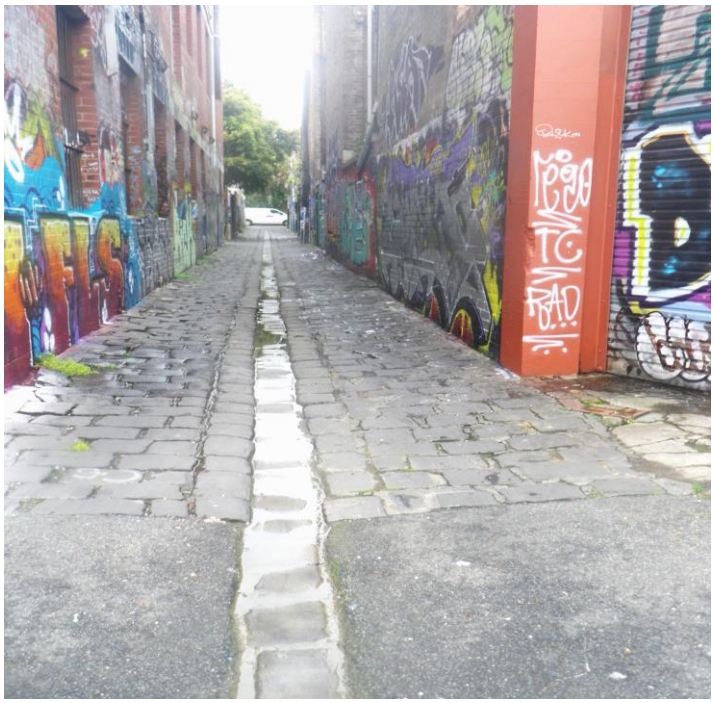

These tall warehouse buildings were built about in 1840 in Melbourne. Their huge slate roofs collect lots of rain and channel it into a few downpipes. These pour fast flowing water into little lanes like this one. Eventually the water is channeled into drains under the pavement
The lanes were also used to gain access to the back of the buildings for people, horses and carts.

1. What is a warehouse? A warehouse is where things are stored before they are sold. These warehouses were used to store things for the original Coles shops before there were "Coles supermarkets". Things would have been moved about in wheelbarrows and also by horses and carts.

2. Do you think that rainwater channeled into downpipes would have more or less power to erode? More because instead of individual raindrops, all the water is channeled together.
3. Why did they have to cover the original dirt lanes with hard cobblestones? Water from the downpipes would have eroded any loose soil in the lanes and carried it away. The lanes would have become waterlogged and carts and wheelbarrows could not have moved through them easily. These stones are hard and mostly waterproof and they would have moved the rainwater onwards downhill. Gaps between the cobblestones would allow some water to seep into the soil
4. Why is there a low line of cobbles down the middle of the lane? This is to collect rainwater and lead it away into major drains.
5. At the end of the lane, just before it meets the main street, the water is directed through a bed of broken rocks and boulders before it enters small patches of garden with grass, flowers and reeds. Why?
   The rocks slow the water flow and reduce its power to erode away the soil in the garden beds.

Storm water sumps and sinkholes

You may find some students and their parents are confused between sink holes and storm water drains. In Australia we often have storms which drop more water than our soils can absorb and our drainage systems can handle. Councils fence off and reduce vegetation in deeply excavated hollows near suburban roads and laneways. Storm water running into the road drains is directed into these holding areas to reduce the erosive force of running water. The drains allow water to seep into soil slowly.
Sink holes are caused by subsidence due to the collapse of underground caves or mines. In permafrost areas they can be caused by melting of frozen methane gas naturally trapped in soil.

Name _____

City Lanes - Student Worksheet

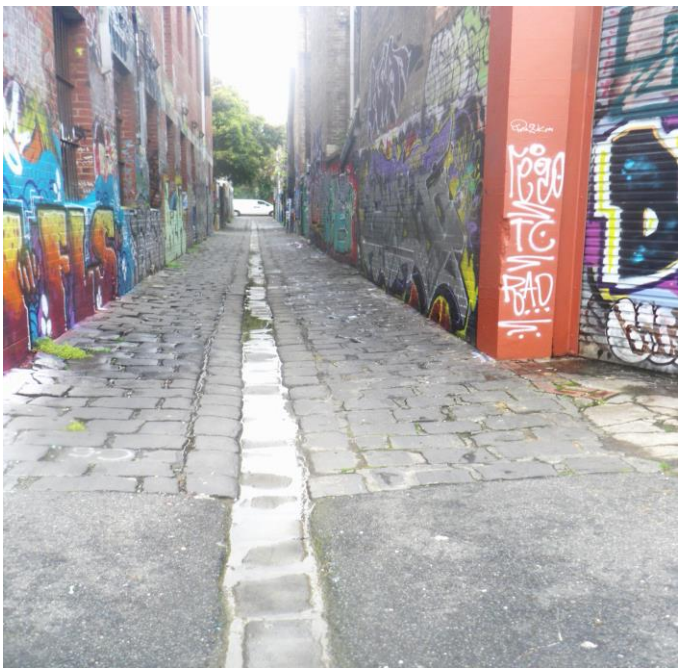

These tall warehouse buildings were built in about 1840 in Melbourne. Their huge slate roofs collect lots of rain and channel it into a few downpipes. These pour fast flowing water into little lanes like this one. Eventually the water is channeled into drains under the pavement

The lanes were also used to gain access to the back of the buildings for people, horses and carts.

1. What is a warehouse?

_____

_____

2. Do you think that rainwater channeled into downpipes would have more or less power to erode? (Explain your answer).

_____

_____

PALMS
PRIMARY AUSTRALIAN LITERACY MATHEMATICS AND SCIENCE
Santos & ESWA supporting earth science education

Name _____

City Lanes - Student Worksheet

3. Why did they have to cover the original dirt lanes with hard cobblestones?

_____

_____

4. Why is there a low line of cobbles down the middle of the lane?

_____

_____

5.

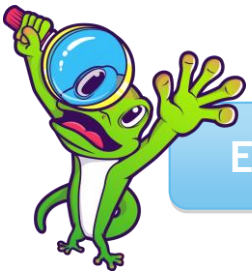

At the end of the lane, just before it meets the main street, the water is directed through a bed of broken rocks and boulders before it enters small patches of garden with grass, flowers and reeds. Why?

_____

_____

_____

_____

Erosion by Humans - Teacher's Notes

Erosion by Humans

Erosion is the transport of rock fragments and soil

Provided groups of three or less students one of the following topics to create a poster about erosion on.

1. **Economic removal of material** E.g. Quarrying and mining minerals, rock, sand and soil for profit.
2. **Smoothing out landscape for construction** E.g. Road, rail and port construction, building cities, industrial areas and building homes,
3. **Agriculture** E.g. Removing natural vegetation, large rocks and draining wetlands results in loss of topsoil and desertification
4. **Changing water flow** E.g. Dredging rivers and ports changing water flow patterns, dams for agriculture/drinking water divert river systems and groynes built out into the sea.
5. **Thoughtless recreational activities** E.g. 4WD tracks cutting across dunes, taking short cuts when visiting parks, riding bicycles across grass and running skateboards along the top of walls.

HINTS - Good posters have:

- FEW Words
- FEW colours
- Your name on the back
- Make a rough copy first

Investigation Report

A simple field report of an area that has changed because of natural processes.

A simple field report explains where and what has happened and what can be done to try and repair any damage. Scientists take rough field notes and sketches then return to the office to make a good copy.

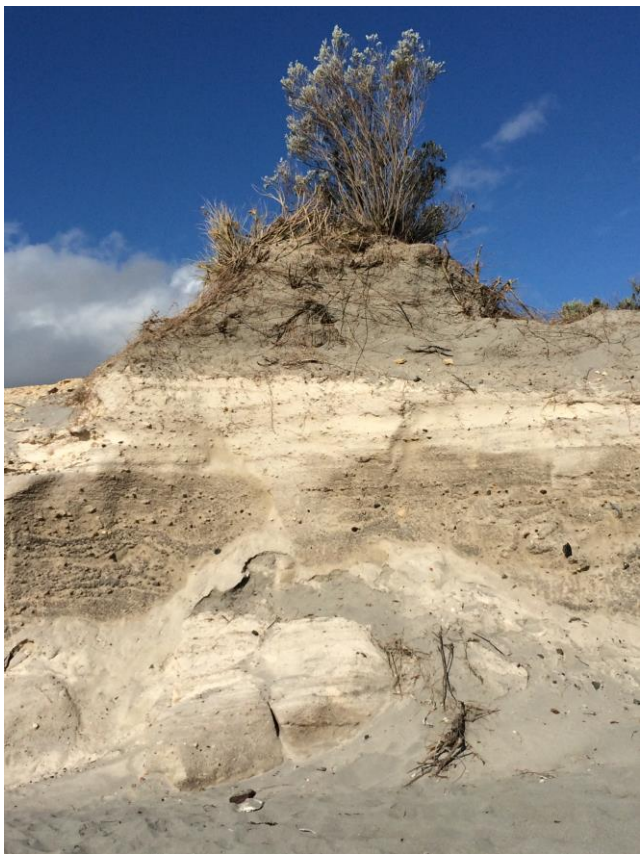

This picture is of a dune near the South Fremantle beach, which has been eroded by wave action during a spring storm. It was taken on the 3rd of October 2016. The "cliff" face is 2.4m high.

Topsoil and sand have been blown away by wind and plants have been destroyed and swept out to sea by storm waves. Plant roots have been exposed by cliff collapse shown at the bottom of the picture.

This area needs to be fenced off then covered with tree branches to stop further erosion by wind and to keep people from damaging it. It will later be planted with deep-rooted grasses to hold the remaining soil together.

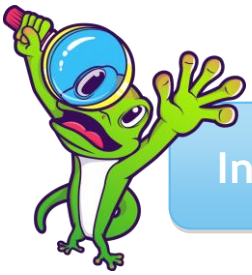

Investigation Report - Teacher's Notes

Groynes have been built out into the sea to try and reduce seawater current strength and minimise further erosion during storms.

Suggestions for field study

- A local gully, riverbank, beach or roadside eroded by rainwater,
- Natural tree-fall causing damage and exposing soil
- A landslide due to storm water
- Topsoil loss after high winds or a drought
- Fire damage
- Flooding

Field report on The name of the area

Name of investigator Both first and last names please. (1 mark)

Date of investigation (1 mark)

Where is the area you are investigating? E.g. Bush land at the corner of Grace Street and Main Street in White Gum Valley (2 marks)

What things have changed? E.g. a quarter of the grassy area has been washed away leaving a gully 4m long and 20cm deep. Roots of wattle bushes have been exposed and they are now dying. The washed-away soil has covered and killed button grass downslope. (3 marks)

What natural processes caused the changes? E.g. Heavy rain last week was channeled downhill and cut into the soil. It has eroded the surface and washed soil away. Only some larger stones have been left behind. (2 marks)

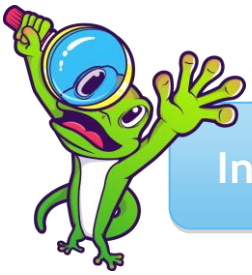

How can we measure the changes? E.g. rulers can measure the height and width of gullies. Tape measures can be used for larger areas. (1 mark)

Investigation Report - Teacher's Notes

Sketch or photograph of the changed area. (Label the important parts clearly). (5 Marks)

What can be done to stop these changes happening again? Build walls, change the position of the path, fill in the hole, plant more vegetation, put old branches on the top of the dunes to reduce erosion and deter animals tracking across them. (2 marks)

Field notes attached (3 marks)

Total marks /20

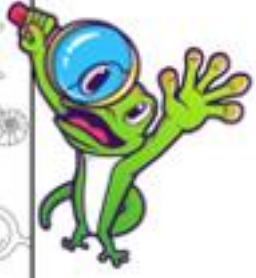

Name _____

Investigation Report - Student Worksheet

A simple field report explains where and what has happened and what can be done to try and repair any damage. Scientists take rough field notes and sketches then return to the office to make a good copy.

Field report on _____

Name of investigator _____

(1 mark)

Date of investigation _____

(1 mark)

Where is the area you are investigating? _____

_____

(2 marks)

What things have changed? _____

_____

_____

(3 marks)

Name _____

Investigation Report - Student Worksheet

What natural processes could have caused these changes?

_____

_____

_____

(2 marks)

How can we measure the changes? _____

_____

(1 mark)

Name _____

Investigation Report - Student Worksheet

Sketch or photograph of the changed area. (Label the important parts clearly). (5 marks)

What can be done to stop these changes happening again?

_____

_____

(2 marks)

Field notes attached (3 marks)

Total marks /20

Soil, Dirt and Dust

Note: this is not for the squeamish!

Definitions

Soil is the topmost layer of the Earth's crust consisting of unconsolidated products of rock erosion and organic decay, along with bacteria and fungi.

Dirt is soil in the wrong place.

Household dust is fine, dry loose material found in houses. (See below for gross information about household dust). Approximately 70-90% of it is made of dead skin cells that healthy humans shed every day. The rest is fine soil.

Skin The largest organ of our body is skin. (16% of your bodyweight). Skin is the bodys' first barrier against disease and provides a natural layer of waterproofing. We continuously replace the lost outer layer of dead cells from new cells grown below. It takes about a month for a new cell to work its way to the surface. Humans lose between 30 to 40,000 dead skin cells each hour. We lose 4kg of skin per year.

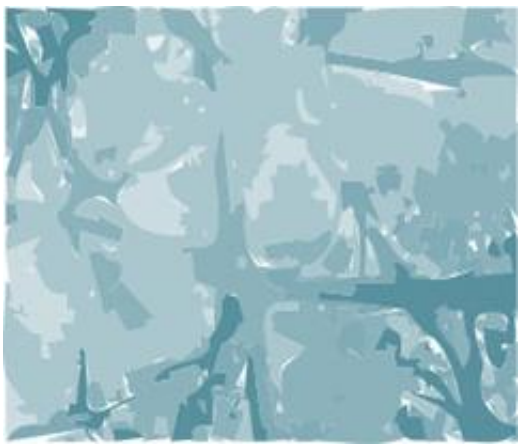

Skin texture magnified 400 times

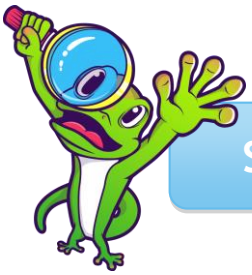

Activity: My dead skin

Materials

- Dry skin on the back of a human hand.
- Hand lens or magnifying glass.
- A strip of clear sticky tape about 3cm long.

Method

1. Ensure students' hands have been dry for some time, as wet skin does not provide sufficient information.
2. Remind students to hold the glass in front of their eye (resting on their cheekbone) so that they can look through the eyepiece.
3. Then they bring the back of their other hand close to their face until the skin of the back of their hand comes into clear focus. This is usually about 2cm away. The eyepiece has not moved from the cheekbone. Only the object viewed moves.
4. Make sure the skin is well lit and not in shadow. (Usually this means having a light behind you). If classroom illumination is low, move students outside.
5. Sketch what the skin surface looks like in the circle below.
6. Cut off about 3cm of clear Sellotape or sticky tape and view the sticky side with the lens.
7. Place the tape over the skin at the back of your bent elbow. Rub gently and remove.
8.

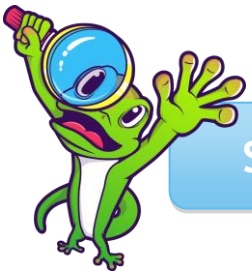

Look at the tape surface and see if it has changed. The tape will be covered with a fine dusting of dead skin cells.

Soil, Dirt and Dust- Teacher's Notes

Observations

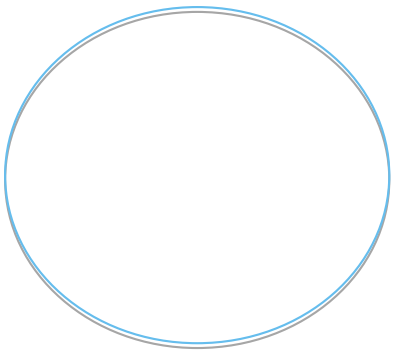

Skin on the back of my hand

The skin from my hand looked pale, flaky, made up of many cells.

The tape had changed. It was covered with a fine white dusting of dead skin cells.
A generous teacher may allow students to study fine the hairs on the back of their hands and view the skin on their knees. Scars and freckles are particularly noteworthy!

If you lose 30,000 skin cells per hour and you sleep for 8 hours per night, how many skin cells would you lose every night?
8 X 30,000 = 240,000 cells

Gross information about household dust:

1. When we shower some of our skin cells are washed off and go down the drain. Other dead cells are rubbed away by the towel. Regular washing is important as old dead cells can mix with sweat and create a very attractive meal for bacteria that live on your skin. As these bacteria digest their food they produce a foul smell that we call body odour or BO.
2. Some people wash and exfoliate too much and remove their protective layer of cells. They open their bodies to infection.

3. House mites are tiny arthropods, which feed on our dead skin cells.
4. Mite faeces (poo) and body parts commonly cause asthma and other allergic reactions.
5. Mites thrive in temperatures over 21°C and humidity over 50%, so our hot sweaty bodies and beds are perfect for them.
6. Up to a third of your pillow could be made of bugs, dead skin, house mites and their faeces. That is why it should be washed regularly and replaced every two years.
7. All bed linens, including pillows, should be washed in very hot water to remove mites and their eggs. Water must be above 50°C. Sheets should be washed at least every two weeks. Pillows should be aired in sunshine to kill mites and decrease humidity.

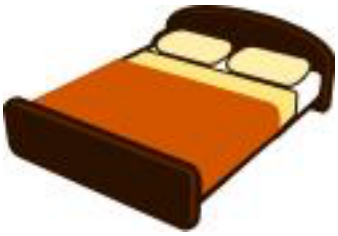

8. Bed linen should be aired every day – so that's a good excuse for not making your bed but don't just crawl out of it, throw back the sheets to expose the little beasties to drying air.

Quick class survey

Enter your results a scale of one to five, one being "not at all" and five being "lots",

	1	2	3	4	5
How much did you learn about dust?					
How much did you enjoy the activity?					

Collect all the students results so they may see how their answers varied from others.

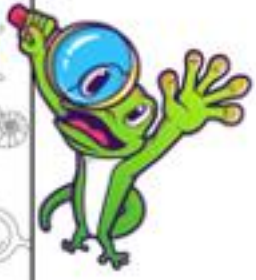

We all did the same experiment. Why do you think our results varied?

Everybody started with a different level of prior knowledge. Enjoyment is a very personal experience.

Name _____

Soil, Dirt and Dust - Student Worksheet

Definitions

Soil is the topmost layer of the Earth's crust consisting of unconsolidated products of rock erosion and organic decay, along with bacteria and fungi.

Dirt is soil in the wrong place.

Household dust is fine, dry loose material found in houses. Approximately 70-90% of it is made of dead skin cells that healthy humans shed every day. The rest is fine soil.

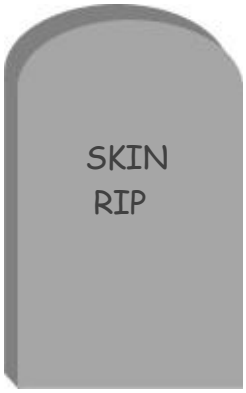

Skin The largest organ of our body is skin. (16% of your bodyweight). Skin is the bodys' first barrier against disease and provides a natural layer of waterproofing.

Activity: My dead skin

Materials

- Dry skin on the back of a human hand.
- Hand lens or magnifying glass.
- A strip of clear sticky tape about 3cm long.

Method

1. Ensure hands are dry.
2.

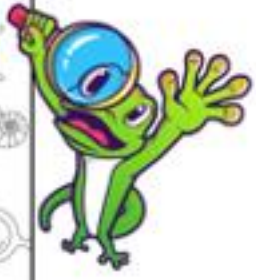

Hold a hand lens in front of your eye (resting on your cheekbone) so that you can look through the eyepiece.

Name _____

Soil, Dirt and Dust - Student Worksheet

3. Bring the back of your other hand close to your face until the skin of the back of your hand comes into clear focus.
4. Make sure the skin is well lit and not in shadow. (Usually this means having a light behind you). If classroom illumination is low, move students outside.
5. Sketch what the skin surface looks like in the circle below.
6. Cut off about 3cm of clear Sellotape or sticky tape and view the sticky side with the lens.
7. Place the tape over the skin at the back of your bent elbow. Rub gently and remove.
8. Look at the tape surface and see if it has changed.

Observations

Skin on the back of my hand

The skin from my hand looked _____

_____

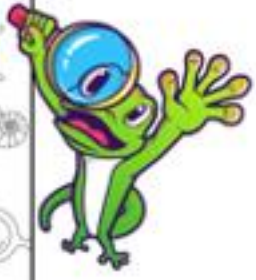

Name _____

Soil, Dirt and Dust - Student Worksheet

The tape had changed. It _____

_____

If you lose 30,000 skin cells per hour and you sleep for 8 hours per night, how many skin cells would you lose every night?

_____

Gross information about household dust:

1. When we shower some of our skin cells are washed off and go down the drain. Other dead cells are rubbed away by the towel. Regular washing is important as old dead cells can mix with sweat and create a very attractive meal for bacteria that live on your skin. As these bacteria digest their food they produce a foul smell that we call body odour or BO.
2. Some people wash and exfoliate too much and remove their protective layer of cells. They open their bodies to infection.
3. House mites are tiny arthropods, which feed on our dead skin cells.
4. Mite faeces (poo) and body parts commonly cause asthma and other allergic reactions.
5. Mites thrive in temperatures over 21°C and humidity over 50%, so our hot sweaty bodies and beds are perfect for them.

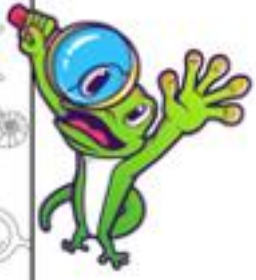

Name _____

Soil, Dirt and Dust - Student Worksheet

6. Up to a third of your pillow could be made of bugs, dead skin, house mites and their faeces. That is why it should be washed regularly and replaced every two years.
7. All bed linens, including pillows, should be washed in very hot water to remove mites and their eggs. Water must be above 50°C. Sheets should be washed at least every two weeks. Pillows should be aired in sunshine to kill mites and decrease humidity.
8.

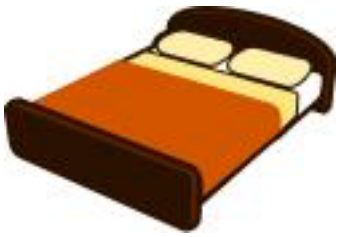

Bed linen should be aired every day – so that's a good excuse for not making your bed but don't just crawl out of it, throw back the sheets to expose the little beasties to drying air.

Quick class survey

Enter your results on a scale of one to five, one being "not at all" and five being "lots",

	1	2	3	4	5
How much did you learn about dust?					
How much did you enjoy the activity?					

Collate the results.

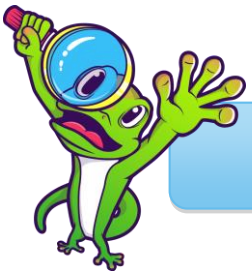

We all did the same experiment. Why do you think our results varied?

Soil Profiles - Teacher's Notes

Soil Profiles

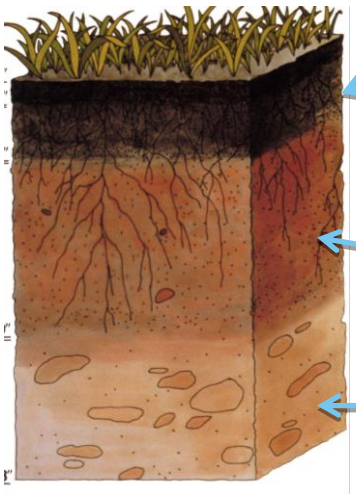

Below is a generic soil profile where progressive weathering grades upwards from the parent rock.

Topsoil with mulch at the top and humus and broken bits of rock below. This is the most fertile part of the profile.

Less fertile subsoil

Weathered parent rock

(Credit: World Science Image Bank http://www.earthscienceworld.org/images)

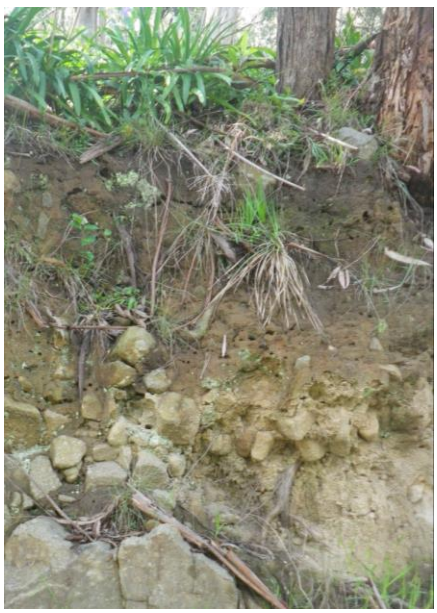

This soil profile demonstrates the progressive weathering of a hard basalt rock into soil in a cool wet climate. It represents only about 20,000 years of weathering and the soil is very fertile. The dark brown layer of rich topsoil is the result of the breakdown of a rock rich in minerals such as iron and aluminium. This profile is 2m deep.

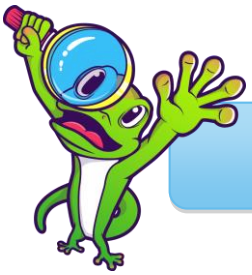

In the tropics a similar depth of weathering may take less than a hundred years.

Soil Profiles - Teacher's Notes

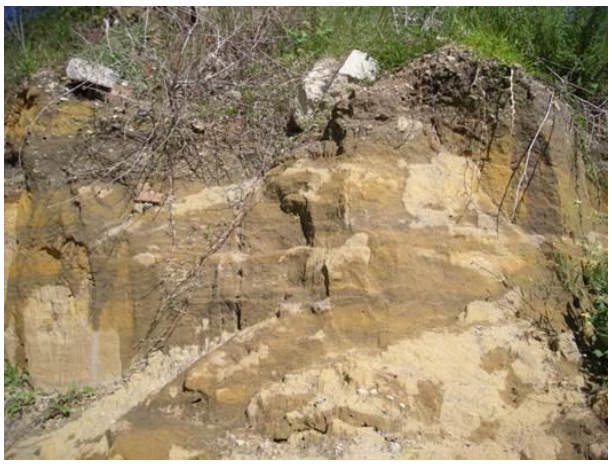

This profile is of yellow coastal limestone weathering to poor yellow and grey soils near Fremantle. These soils developed under drier and harsher conditions and only support Australian native plants unless fertilised, watered and mulched. This profile is 2m deep.

Inland Western Australia has soils that have been progressively weathered over millions of years. It can be very difficult to see the classic profile as water has moved minerals such as salt, gypsum and lime into and out of the rock. These regoliths (layers of unconsolidated soil) can be bleached and mottled due to water movement during different climates so that soil colour cannot be used to interpret parent rock. Geologists in Europe can often map geology by looking at aerial photographs. Movement of water between different rock types completely blurs any clues as to what lies beneath in most of inland Australia. Geologists have to rely on deep drilling and geophysical surveys to interpret the geology of this region. Dissolved materials such as salt, gypsum and lime come to the surface and dry out to form hard duricrust. They can provide a capping against later weathering.

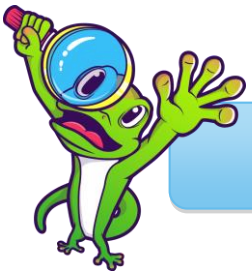

If you have a road cutting near your school or are able to dig into the ground to produce a soil profile, students can see the progression from weathered rock through the varying layers from sub-soil to surface humus. Students are asked to create a profile sketch or annotated photograph. If a measuring tape is hung down the profile this will help students select a suitable scale.

Soil Profiles - Teacher's Notes

What scale will you use for your drawing? Consider the size of the original profile and the size of your drawing.
If the drawing is the same size as real life the scale is 1:1 or 1 to 1
If the drawing is half the size then the scale is 1:2 or 1 to 2

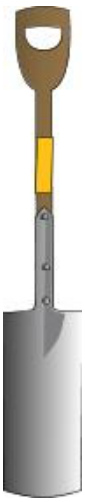

What words can you use to describe the differences between the layers in the soil profile? Colours such as grey, red brown and shades such as dark and light, textures such as coarse and fine.

Materials

- Spade
- Measuring tape (optional)
- Worksheet
- Pen, pencil, ruler, eraser
- Folder or book to lean on

Method

1. Write your name, location chosen and date at the top of your worksheet.
2. Observe the soil profile.
3. Discuss a reasonable scale to use and enter that at the foot of the worksheet
4. Sketch the profile to scale

Soil profile

Location	Description and comments

Scale

Alternative Activity: If you cannot leave the classroom then use one of the photographs in these notes and either print copies or project it and ask students to draw and describe it.

Soils formed in sedimentary basins such as the Canning and Eucla basins or in present river plains.

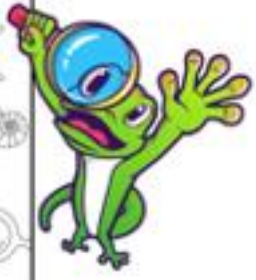

Soils formed from sediments laid down by wind and water often exhibit layering or horizons. This layering is the result not of weathering but of deposition processes The heaviest materials are deposited first and later, higher deposits decrease in size upwards.

Name _____

Soil Profiles - Student Worksheet

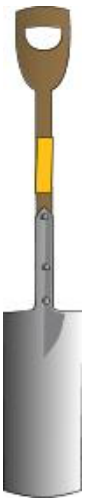

You will be digging a trench to see how soil changes with depth. This is called a soil profile

Materials

- Spade
- Measuring tape (optional)
- Worksheet
- Pen, pencil, ruler, eraser
- Folder or book to lean on

Method

1. Write your name, location chosen and date at the top of your worksheet.
2. Observe the soil profile.
3. Discuss a reasonable scale to use and enter that at the foot of the worksheet
4. Sketch the profile to scale

Select a suitable scale for your sketch.
If the drawing is the same size as real life the scale is 1:1 or 1 to 1. If the drawing is half the size then the scale is 1:2 or 1 to 2

What words can you use to describe the differences between the layers in the soil profile?

_____

_____

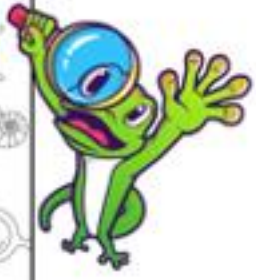

Name _____

Soil Profiles - Student Worksheet

Soil Profile

Location _____

Date _____

Profile	Description

Scale _____

SAFETY! Remember to fill the trench in afterwards

PALMS
PRIMARY AUSTRALIAN LITERACY MATHEMATICS AND SCIENCE
Santos & ESWA supporting earth science education

Soil & Parent Rock

The surface of the Earth is constantly changing due to natural processes such as weathering and erosion and human activity. The results of the changes can be beneficial to humans such as the formation of soils or the building of schools but others, such as storms that erode soil and earthquakes that cause buildings, are damaging to humans.
Soils contain soluble minerals that feed plants and animals both on land and, when carried to the sea by rivers and groundwater, feed the plants and animals there too. Early civilisations grew where rivers brought in fresh soil and water was available.
Although the planet is over 4.5 billion years old most soil only dates from the end of the last Ice Age, about 1 million to 70,000 years ago when great glaciers scoured away old soils and then as they melted replaced them with new mineral rich soils from freshly exposed rock. Most of these soils are very fertile.
In Australia, however, our soils have been exposed to weathering and erosion for about the last 300 million years. Glaciation only affected Tasmania, the Eastern Alps and a very small area south of the Stirling Ranges in WA. There has been no replenishment by significant volcanism or earth movement. Our inland soil has been directly derived from the granite-like rocks below and remained in situ as dry red and grey plains, depleted by many years of weathering. Soil depth can range from a few centimetres to over 100 metres. Where cut by rivers old hard land surfaces form flat-topped mesas. The coastal plains are mostly bleached grey sandy subsoil overlaying organic and ferruginous hardpan. These are one of the least fertile soils in the world.

Minerals are the building blocks of rocks. Weathering breaks rocks into smaller pieces. Erosion sorts these out and some minerals survive these processes better than others. The sediment deposited only contains a

fraction of the minerals present in the parent rock.

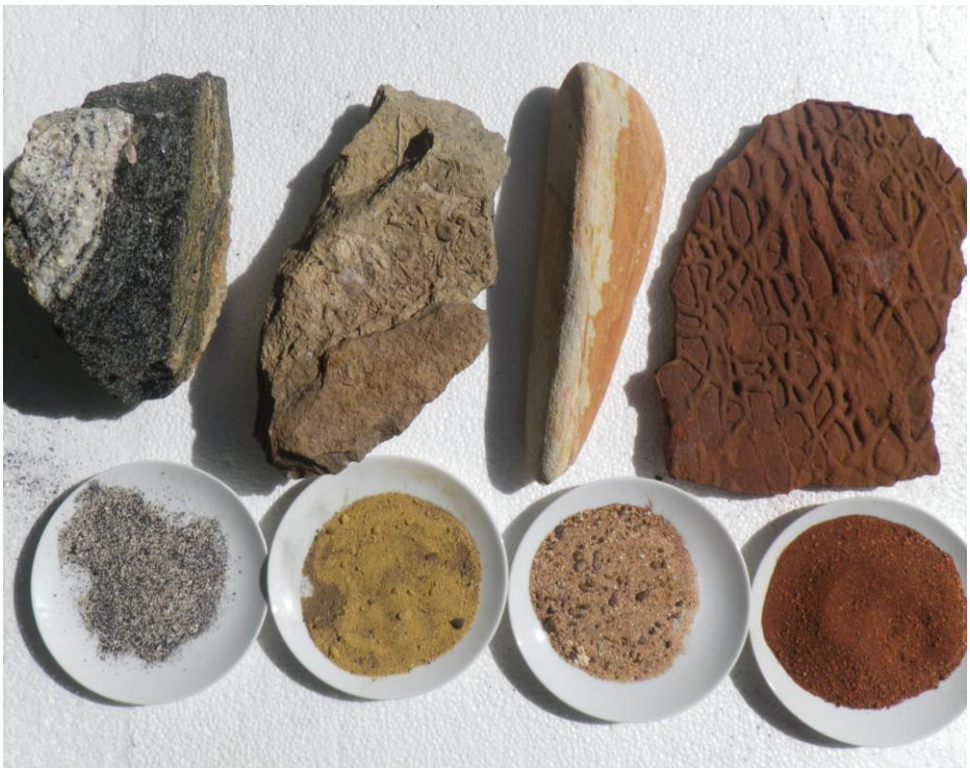

Gneiss	*Limestone*	*Sandstone*	*Banded Iron Formation*
SW of WA	*Mid west*	*Broome*	*Hamersley Ranges*

The chemical composition and colour of soils depends on minerals present in their parent rocks and on the climate or climates under which they formed. The student worksheet asks students to match the sediment with its parent rock and to guess where they came from.

Some background for teachers

The rock on the left is **gneiss**. This was formed when hard bands of igneous rocks such as granite and dolerite were buried at about 5km depth in the earth about 1.8 billion years ago. They were squashed together and heated.

Some of the minerals which formed at these amazingly high temperatures and pressures are weathered out of the rock and form the mineral sands we now mine as titanium for colouring paint, lithium for modern batteries, garnet for abrasives and zircon for making ceramics.

The rock second from left is **fossiliferous limestone** laid down just before the time of the dinosaurs about 290 million years ago. It was deposited in warm seas where lime dissolved from weathered rock entered the seas and was used for skeletons and shells by sea creatures. When they died, their hard parts fell to the bottom of the sea making lime rich rocks. Some of the fossils can be found in the soil.

The rock second from right is sedimentary **sandstone** and was made from layers upon layers of sandy sediments weathered from hard igneous rocks such as granites and swept out to sea by great rivers flowing from the Canning Basin about 5 million years ago.

The rock on the right is part of the world famous **Banded Iron Formations** of our Pilbara. Great volcanoes threw out iron rich rocks, which did not weather away like they would nowadays. 2.4 billion years ago there was hardly any free oxygen in the atmosphere so when these rocks weathered they did not "rust" and lose their rich iron content. Later weathering removed most of the other minerals so their iron content increased further. This is the source of much of our export iron. Since plants have evolved in the sea and on land we now no longer have the conditions under which they formed.

Match the soil with its parent rock

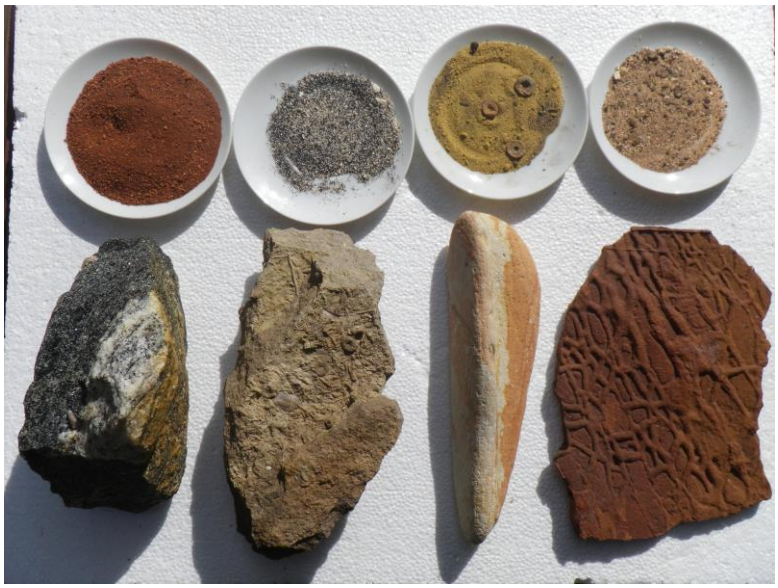

A B C D

These soils are not matched to their parent rock.

1 2 3 4

Minerals are the building blocks of rocks. Soils are made of minerals from weathered rock, living things such as worms, bacteria and fungi, and moisture. We can often match the soil to its parent rock by comparing mineral content and colour.

Materials

1. Projected image above
2. Scraps of paper to be used as voting slips

Method

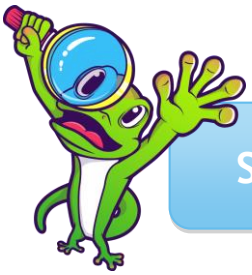

Soil & Parent Rock - Teacher's Notes

1. Copy the image and display it by projector or Smart Board or use the worksheet provided
2. Label the rocks from left to right A, B, C and D
3. Label the soils from left to right 1, 2, 3 and 4
4. Ask student groups to discuss strategies for deciding which soil belongs to which rock such as colour for colour or choose the easy ones first and "best guess" the ones remaining
5. Ask each group to write down their choice on the voting slip
6. Board the class answers

Correct matches are A4 B1 C2 D3

Observations

	A	B	C	D
1				
2				
3				
4				

What fraction of the class got all the correct answers?

What strategies were used to get the correct answer?

Name _____

Soil & Parent Rock - Student Worksheet

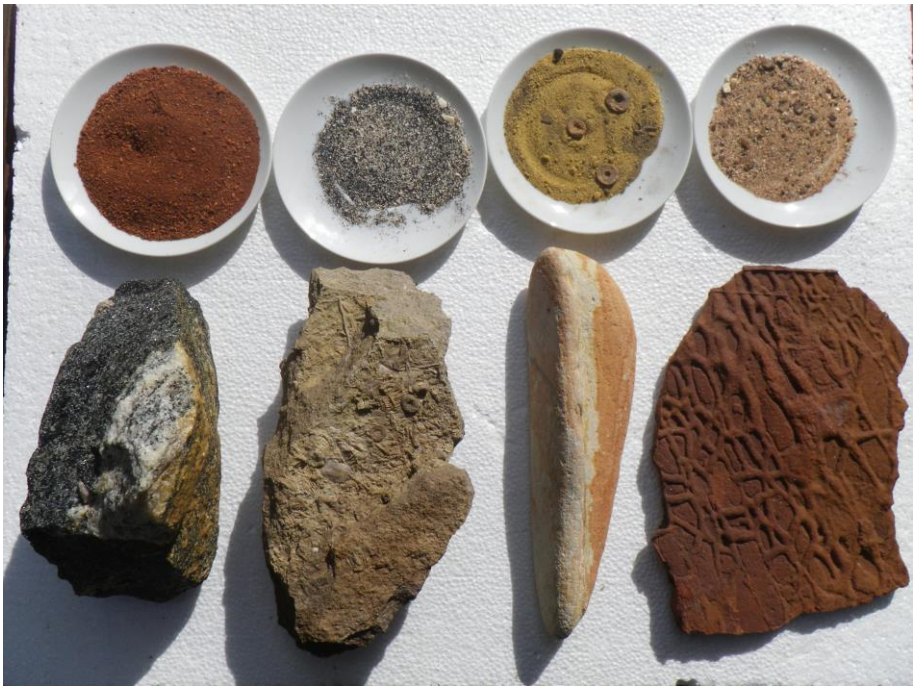

These soils are not matched to their parent rock.

Minerals are the building blocks of rocks. Soils are made of minerals from weathered rock, living things such as worms, bacteria and fungi, and moisture.

Method

1. Label the rocks from left to right A, B, C and D
2. Label the soils from left to right 1, 2, 3 and 4
3. Discuss strategies for deciding which soil belongs to which rock
4. Each group writes down their choice on a voting slip
5. Share your answers with the class and enter them in the table provided

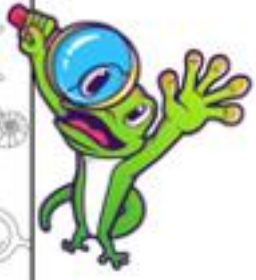

Name _____

Soil & Parent Rock - Student Worksheet

Our choices

_____

_____

Class answers

	A	B	C	D
1				
2				
3				
4				

What fraction of the class has all correct answers? _____

What strategies were used to get the correct answer?

_____

_____

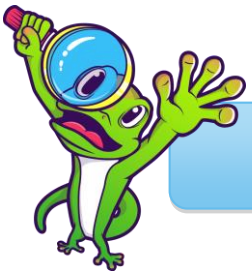

Soil Components - Teacher's Notes

Soil Components

Garden soil is part:

1. Minerals (broken bits of rock. Non-living things)
2. Humus (living things and their products)
3. Water and air
4. Mulch

Please note that in Science we classify as "living things" anything that has ever lived. Things that are alive, are dead or are their products are all classified as "living".

Minerals are broken pieces of rock, usually the product of weathering and erosion.
Humus is mostly dead and decaying plant and animal material, which has been decomposed. It conditions the soil to improve its water holding power and help it gain nitrogen from the atmosphere. (Compost is mulch in the making).
Mulch is anything added on top of soil to hold it in place, keep plant roots cool or reduce evaporation. Mulch can be tree bark, black plastic or even rocks. Mulch does not necessarily add anything to the soil.

We can measure the amount of these three components of soil by moving dry soil about in a controlled way. This yandying or dry panning separates things according to size and density. Aboriginal people used to separate edible seeds from sand by "panning" them in a flattened container called a "yandy". If you can convince a female Aboriginal elder (or auntie) to demonstrate – so much the better.

Teacher demonstration:

- A tray. The trays under student's desks are perfect but take away

containers or flat soup dishes will do

- A mixture of dried materials. I have used dry builder's sand, rice dried peas, rice, quandong nuts and metal jewelry.

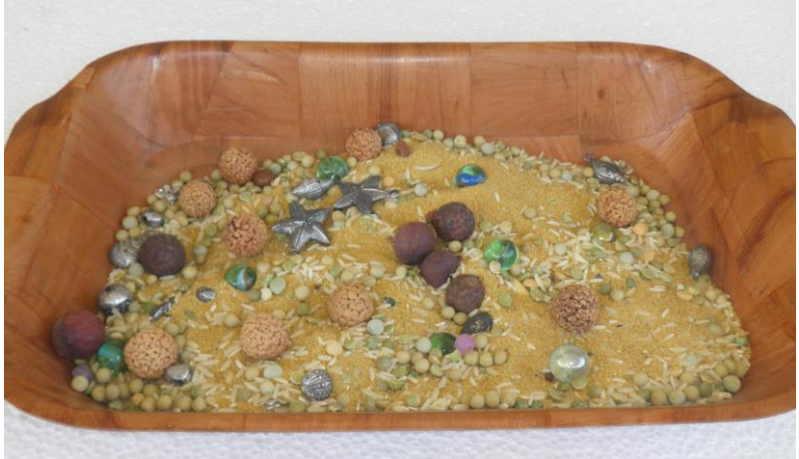

1. Slightly raising one side of the tray make a smooth, circular shaking movement with the dish for about one minute. (Think – Hula-hoop). The larger and lighter pieces will move to the lower end of the tray (See below).

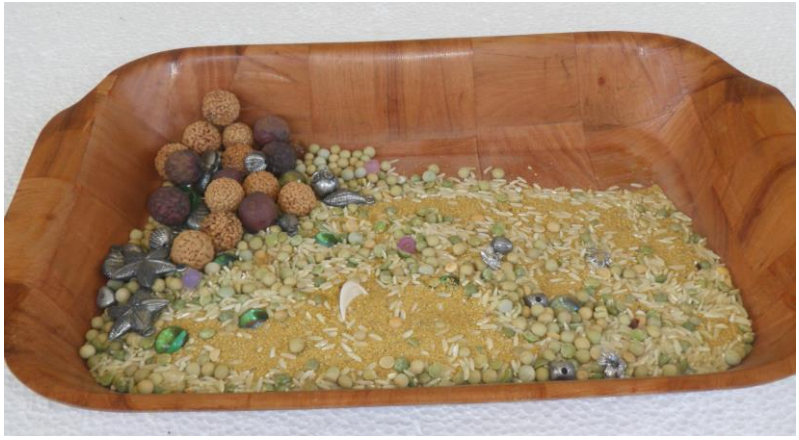

If you were using soil the larger lighter material would be the mulch.

2. Remove the mulch with your fingers

3. Return to panning/yandying the tray as before

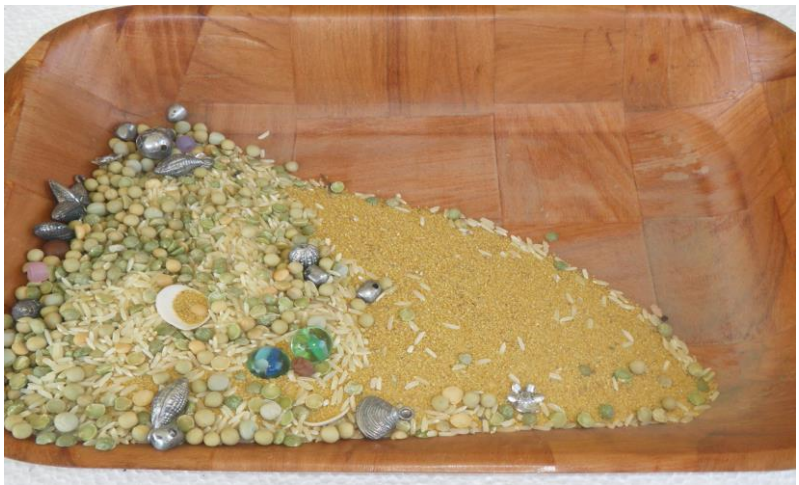

4. The lighter "living" material will move to the lower side. This represents the rich humus and silt components of soil. The heavier minerals separate to the right

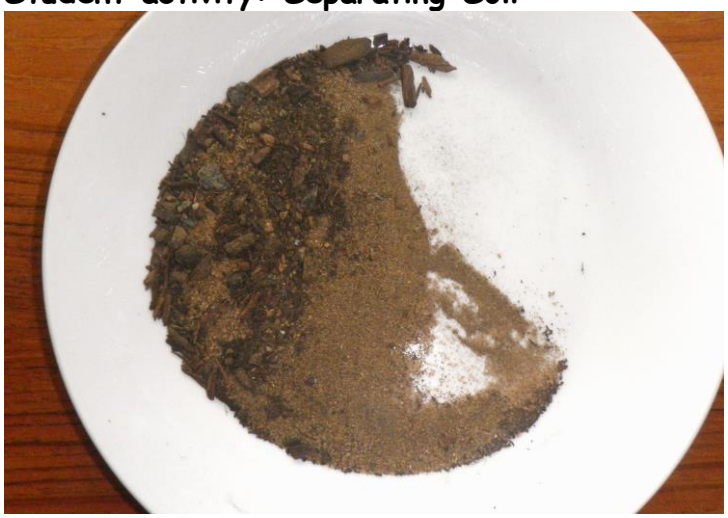

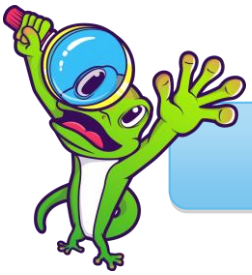

Student activity: Separating Soil

Soil Components - Teacher's Notes

Materials per group

ETHICS: Please remove any worms or insects from the soil before starting.

- White plates (paper, plastic or ceramic)
- Dry garden soil
- Hand lens or magnifying glass
- Old newspaper to collect any accidental overflow

Method

1. Place plate on newspaper on desk
2. Add some soil to each student's plate
3. Ask them to gently rotate the plate with one side slightly raised until the parts or components of the soil start separating.
4. They should then observe, using a hand lens or magnifying glass.

Observations

Students should be able to see the three components of dry soil, mulch, humus and minerals. They will have different colours and textures.

Activity 3 Using water movement.

(An annotated photograph is at the end of this activity)

Materials per student or group

- About two tablespoons of garden soil
- A piece of scrap paper to make a cone
- A test tube or small jar with lid
- Water.
- A ruler
- Newspaper to protect the desk

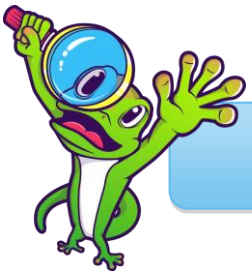

Soil Components - Teacher's Notes

Method

1. Place the paper cone with the open end downwards leading into the test tube or jar.
2. Feed soil down the cone into the test tube or jar until it is one third full.
3. Fill the test tube or jar with water until it is two thirds full.
4. Draw what you see in the before column.
5. Place your thumb over the top of the test tube to seal it or screw the lid firmly onto the jar. If your thumb is too narrow to seal the top of the test tube you can use the pad of flesh at the base of your thumb.
6. Shake the tube or jar well (Cocktail!) for 30 seconds. Make sure the water and soil are well mixed.
7. Hold the container upright and immobile for at least two minutes.
8. Observe what has happened and draw this into the worksheet provided.
9. Label the layers

Observations

Before	After
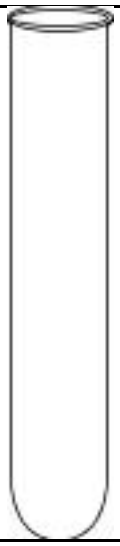	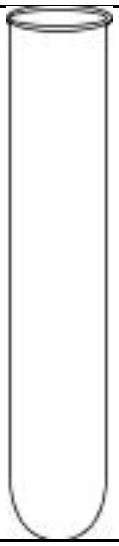

Estimate the percentage or fraction of soil is humus

Height of soil including humus _____mm
Height of humus alone _____mm
Answers will vary with areas but will likely be between 5 and 20%.

$$\text{Percentage humus} = \frac{\text{Height of humus alone}}{\text{Height of soil including humus}} \times 100$$

= _____%

To be able to grow plants, soil should be over 10% humus.

Do you have good garden soil? Yes if over 10% humus

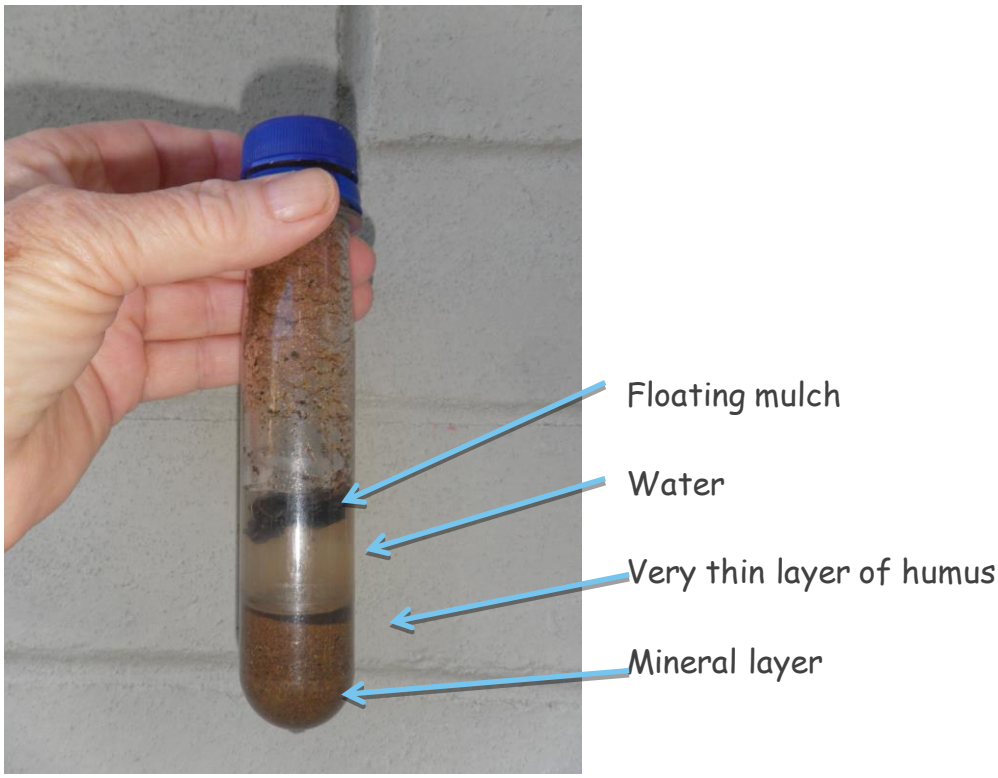

A very poor coastal sandy soil.

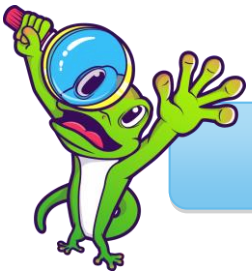

Soil Components - Teacher's Notes

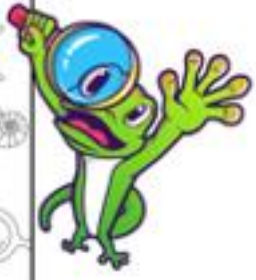

You may like to ask students to draw a column graph of the composition of their soil.

Hints

Always give any graph a title.
Label the axes clearly.
Use a sharp black pencil and a ruler to draw lines.
Colour in the different components of the soil and draw a key for the colours.

Name _____

Soil Components - Student Worksheet

Garden soil is part:

1. Minerals (broken bits of rock. Non-living things)
2. Humus (living things and their products)
3. Water and air
4. Mulch

Please note that in Science we classify as "living things" anything that has ever lived. Things that are alive, are dead or are their products are all classified as "living".

We can measure the amount of these three components of soil by moving dry soil about in a controlled way. This yandying, or dry panning, separates things according to size and density. Aboriginal people used to separate edible seeds from sand by "panning" them in a flattened container called a "yandy" or "coolomon". Your teacher may demonstrate this.

Separating Soil

Materials per group

- White plates
- Dry garden soil
- Hand lens or magnifying glass
- Old newspaper to collect any accidental overflow

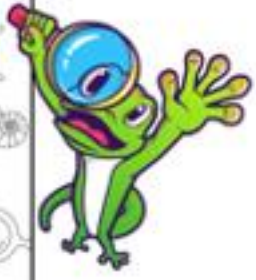

Name _____

Soil Components - Student Worksheet

Method

1. Place plate on newspaper on desk.
2. Your teacher will add some soil.
3. Gently rotate the plate with one side slightly raised until the parts or components of the soil start separating.
4. Observe using a hand lens or magnifying glass.

Observations

Separation using water movement

Materials per student or group

- About two tablespoons of garden soil
- A piece of scrap paper to make a cone
- A test tube or small jar with lid
- Water
- A ruler
- Newspaper to protect the desk.

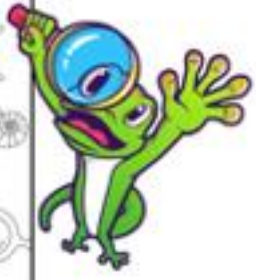

Name _____

Soil Components - Student Worksheet

Method

1. Place the paper cone with the open end downwards leading into the test tube or jar.
2. Feed soil down the cone into the test tube or jar until it is one third full.
3. Fill the test tube or jar with water until it is two thirds full.
4. Draw what you see in the before column.
5. Place your thumb over the top of the test tube to seal it or screw the lid firmly onto the jar. If your thumb is too narrow to seal the top of the test tube you can use the pad of flesh at the base of your thumb.
6. Shake the tube or jar well for 30 seconds. Make sure the water and soil are well mixed.
7. Hold the container upright and immobile for at least two minutes.
8. Observe what has happened and draw this into the worksheet provided.
9.

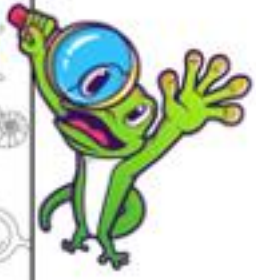

Label the layers

Name _____

Soil Components - Student Worksheet

Observations

Before	After

Estimate the percentage or fraction of soil is humus

Height of soil including humus _____mm

Height of humus alone _____mm

$$\text{Percentage humus} = \frac{\text{Height of humus alone}}{\text{Height of soil including humus}} \times 100$$

= _____%

To be able to grow plants, soil should be over 10% humus.

Do you have good garden soil? _____

PALMS
PRIMARY AUSTRALIAN LITERACY MATHEMATICS AND SCIENCE
Santos & ESWA supporting earth science education

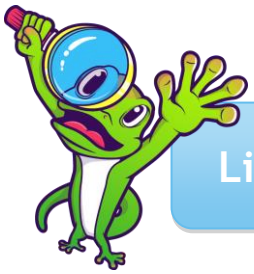

Living Things in Soil - Teacher's Notes

Living Things in Soil

There are more living things in a handful of soil than there are humans on the surface of this Earth. Most of these live in the top 30cm of soil and are too small to see without the aid of a microscope. These microorganisms are mostly bacteria and fungi.

Scientists classify things (or separate them into groups with similar characteristics). The first separation is into "***Living***" and "***Non-living***" things. Into the "Living group" goes anything that is alive or has ever been alive. A dog goes into the "Living" group, as does a newspaper because the newspaper was once part of a living tree. Anything "dead" is placed in the "Living" group. Into the "Non-living" group goes little bits of rock, sand and silt.

Classify these things into living or non-living groups

Object	Living	Non-living
Worm	X	
Diamond		X
Wooden table	X	
Metal fork		X
Tree	X	
Insect	X	
Plastic bag		X
Cotton T-shirt	X	
Marble table top		X
Student	X	
Sand		X

ASIDE

This classification system is a little simplistic as plastic is classified as non-living but it is made from the fossilised remains of ancient sea and land creatures changed by forces within the Earth to petroleum. Similarly some marble is metamorphosed limestone with fossils. However our students need to know that dead is not non-living for external testing.

The "Living" component of soil is very important in controlling its fertility. This is why we compost living material to add to soil and improve it. Most of our modern medicines are made from bacteria and fungi found in the soil. Since they are too small to see without magnification we shall be classifying larger living things found in soil.

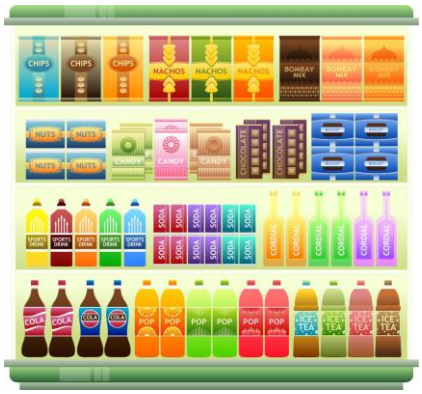

When we further classify things we put them into groups that have similar structures, like in the supermarket where all fresh vegetables are found in one spot, fresh meat in another and cool drinks in another.

We next classify living things into "***Plants***" ***and "Animals"***

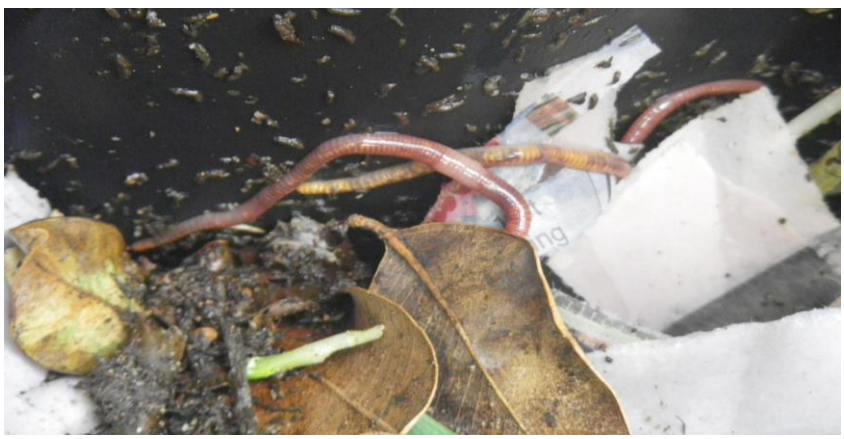

In the picture above, the worms, dead leaves and newspaper pieces are **all** first classified as living, as are the dead roots, stem and pieces of stick.

Which of the larger living things in the photograph are plants? Dead leaves, newspaper, stem and sticks

Which of the larger living things in the photograph are animals? Worms

Activity: Classifying what can be seen in soil

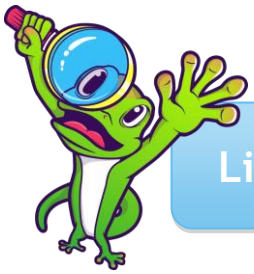

HINT This activity may be difficult in the heat of summer unless your compost bin or worm farm is kept away from extreme heat. Worms burrow deep to escape heat.

Materials

- Good garden soil with compost. (Visit the school's vegie patch and worm farm or chat up the gardener.) Keep the soil in a dark place or throw a cloth over the container
- Hand lenses, magnifying glasses or electronic magnifiers such as Proscopes. Students with iPhones can use the screen magnifier. A lot can be seen just using your eyes.
- White plates, trays, Petri dishes or even white paper

Please remind students that their magnifying lens should be hard up against their cheekbone all the time they are viewing the soil. It does not move!
The object they are viewing should be well lit and brought close to the face until clearly in focus.
Ask the students not to handle the worms as they breathe through their moist sensitive skin and are easily damaged.
Students should be able to see at least eight living things and two non-living things.

Living Things in Soil - Teacher's Notes

More information and activities for a lower ability class can be found in the Year 2 PALMS package.

Observation

Living things		Non-living things
Plants	Animals	
Leaves, sticks, roots, white fungi, rotting vegetables, seeds, mulch	Worms, insects, insect shells, centipedes, millipedes, insect larvae and pupae, paper	Sand, rocks, metal, concrete,

Extension: Teacher Demonstration - Good Brown Soil

All living things on Earth are based on the element carbon. Carbon atoms are able to make the long and complex chains, which are necessary for life. When living things die the carbon is released back into the soil or air to be reused to create more life.
If you can ***safely*** burn some paper, wool, hair or bread in a sink or in a barbeque students will see the characteristic brown/black colour of carbon. Perhaps these could be prepared at home. Dog hair burns well and smells particularly pungent.
When most living things die they decompose in soil and form carbon rich humus. Humus is not really a fertiliser for plants. Instead it changes the outside chemistry of mineral grains (non-living) in soil so they increase its water holding power and provide a good environment for bacteria, which can remove nitrogen gas from the atmosphere.
Soil is a very large carbon store. Generally speaking, the more humus it contains the better condition it is in and the browner it appears. Soil specimens from the verge of the road, school lawn and potting mix can then

be compared to see which has the most useful carbon.

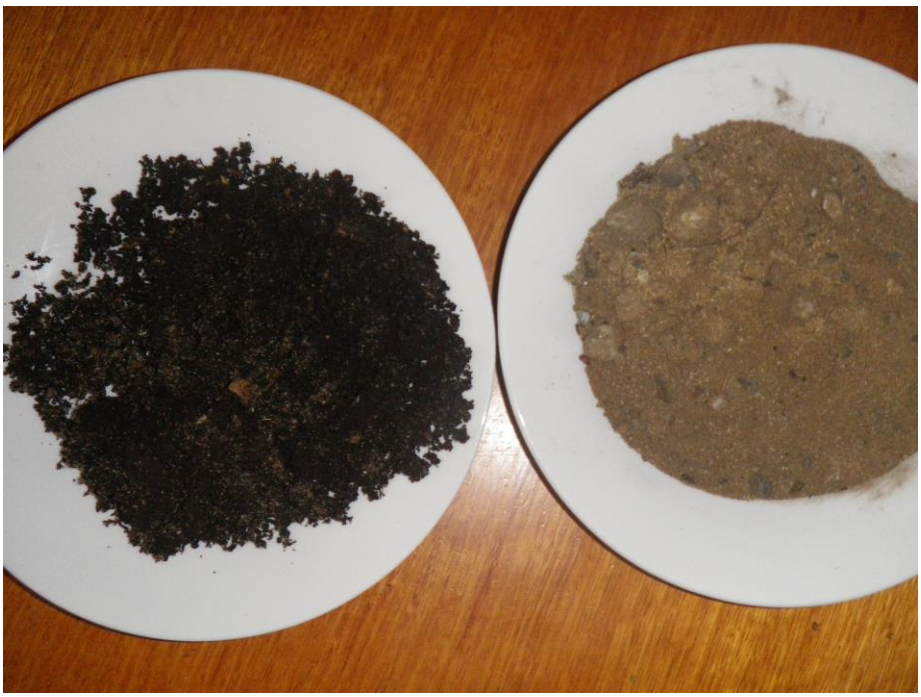

These pictures are of soil from the nature strip alongside the road outside my house and the other is soil from my vegetable garden. Student can be asked to guess which soil contains the most humus?

The soil on the left has more carbon (humus)

Too much humus in soil can make it become too acidic for plants other than those which grow in damp marshy peaty areas. 10% humus is enough to make soil fertile and 30% is generally too much.

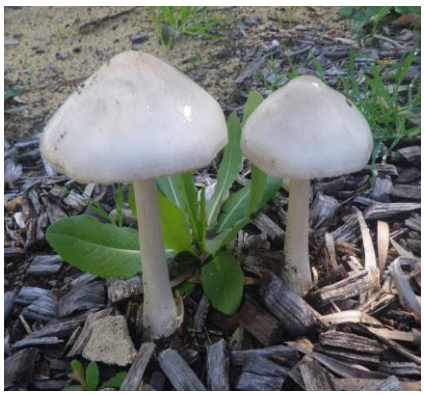

Fungi such as these are classic decomposers. Of course the part we see at at the surface is only a very small portion of the fungus. Most of it comprises the mycelium threads underground.

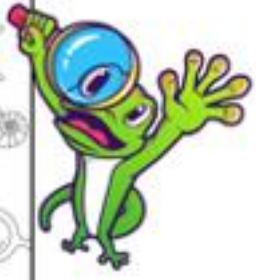

Name _____

Living Things in Soil - Student Worksheet

There are more living things in a handful of soil than there are humans on the surface of this Earth. Most of these live in the top 30cm of soil and are too small to see without the aid of a microscope. These microorganisms are mostly bacteria and fungi.

Scientists classify things (or separate them into groups with similar characteristics). The first separation is into "***Living***" and "***Non-living***" things. Into the "Living group" goes anything that is alive or has ever been alive. A dog goes into the "Living" group, as does a newspaper because the newspaper was once part of a living tree. Anything "dead" is placed in the "Living" group. Into the "Non-living" group goes little bits of rock, sand and silt.

Classify these things into living or non-living groups

	Living	Non-living
Worm		
Diamond		
Wooden table		
Metal fork		
Tree		
Insect		
Plastic bag		
Cotton T-shirt		
Marble table top		
Student		
Sand		

PALMS
PRIMARY AUSTRALIAN LITERACY MATHEMATICS AND SCIENCE
Santos & ESWA supporting earth science education

Name _____

Living Things in Soil - Student Worksheet

We next classify living things into "***Plants" and "Animals"***

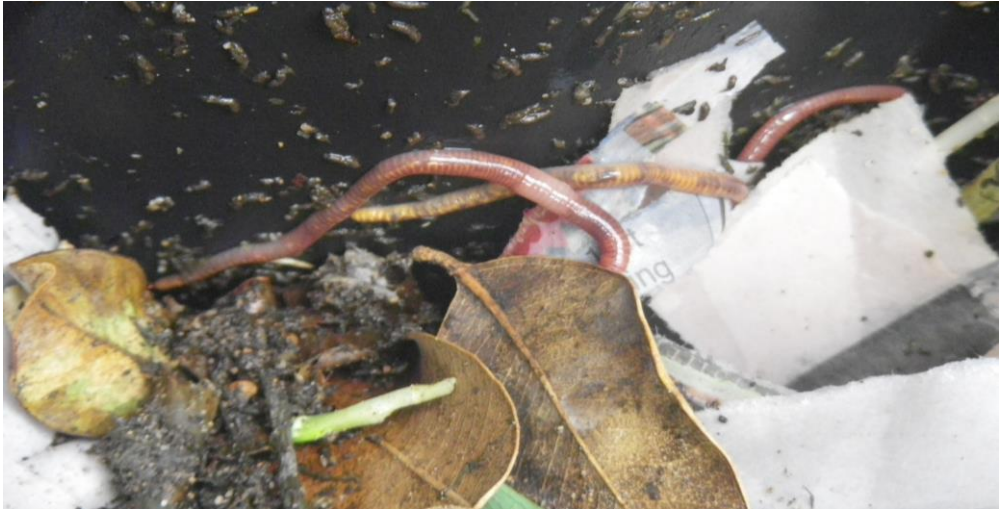

In the picture above, the worms, dead leaves and newspaper pieces are **all** first classified as living, as are the dead roots, stem and pieces of stick.
Which of the larger living things in the photograph are plants?

_____

Which of the larger living things in the photograph are animals?

_____

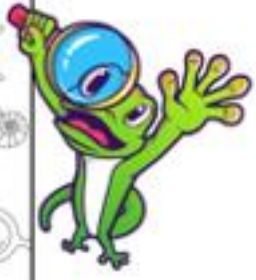

Activity: Classifying what can be seen in soil

Materials

- Hand lenses
- White plates, trays, Petri dishes or even white paper

Name _____

Living Things in Soil - Student Worksheet

- About two tablespoonsful of soil and compost

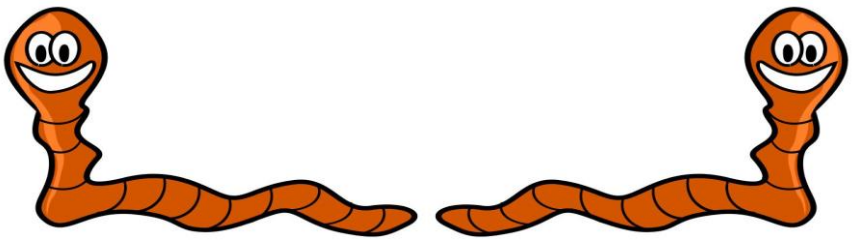

Observation

Living things		Non-living things
Plants	Animals	

Soil Compaction - Teacher's Notes

Soil Compaction

These activities compare air spaces in soil before and after compaction.
The average composition of dry soil is:
About 40% broken bits of rock (weathered fragments)
About 10% humus (decaying living things)
About 50% water and air, which fills in the spaces between the humus and rock fragments.
Airways are necessary because this is how plants in the soil can access carbon dioxide for energy for growth and maintenance and release oxygen.
Water is necessary because plants use dissolved nutrients to grow.

Activity 1: Air in Soil

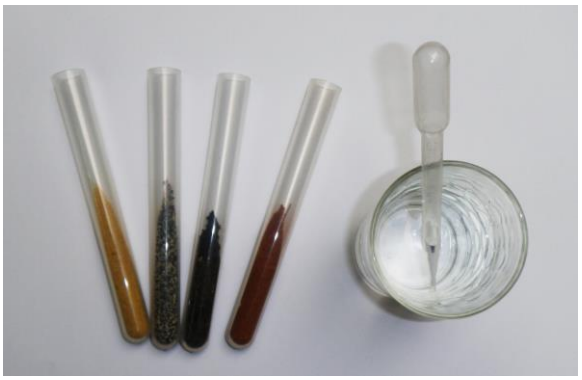

You can estimate how much air is in a particular soil by finding out what volume of water will displace air held in the soil. The water should be seen to soak all the soil and form a thin layer above it.

Materials

- 2 or more dry soil specimens (1 garden & 1 roadside)
- 2 test tubes
- 1 teaspoon (most teaspoons hold 5ml)
- Pasteur pipette or transfer pipette
- Water

- A clock or watch
- A pen or pencil

Method

1. Place 10ml (2 teaspoons) of dry soil into a test tube
2. Fill the pipette with exactly 3ml of water
3. Drop by drop add the water to the soil in the test tube until it is soaked and can accept no more water.
4. Refill the pipette as required
5. Using the measuring gradations on the side of the pipette estimate the volume of water that was used to displace air

NOTE

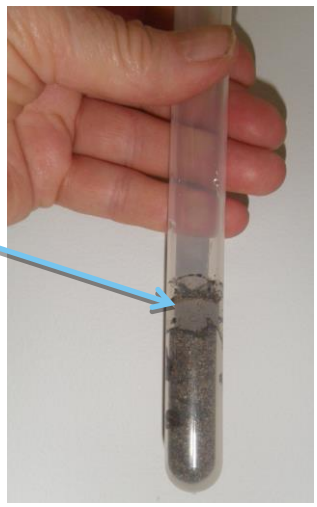

Some WA coastal soils are hydrophobic (do not easily accept water). This photograph shows water sitting at the top of the soil and not penetrating. A thin skin of water-repelling soil can trap air bubbles.
To help the water to penetrate into the spaces in these soils gently tap the test tube with your fingernails.
Students can also time how long it takes to completely soak their soil.
Garden soil should accept water faster than unimproved soil.
It has taken me almost 10 minutes of gentle tapping to ensure some coastal soils become completely soaked. Some dry patches need persistent tapping.

Observations

Original volume of soil + air 10ml

Volume of water that replaced the air Likely about 4ml

Percentage of air in soil = $\frac{\text{Volume of air X100}}{\text{Volume of soil}}$

= 40%

Students who are still at "fraction level" should estimate the fraction of air in tenths.

4/10ths

Activity 2: Air in Compacted Soil

Repeat activity 1 after first "tamping down" or compacting the dry soils with the blunt end of a pencil or pen.
Students should note the initial height of the loose soil.
After tamping down they should keep adding more soil and tamping it until it regains the initial height of the loose soil.

Predict

What do you predict will happen because you have now compacted the soil?

Observations

Original volume of soil + air	10ml
Volume of water that replaced the air	Xml

Percentage of air in soil = $\frac{\text{Volume of air X100}}{\text{Volume of soil}}$

= X%

Students who are still at "fraction level" should estimate the fraction of air in tenths.

X/10ths

Has compaction had a measurable affect on the amount of air and water in the soil? YES

Name _____

Soil Compaction - Student Worksheet

Spaces between grains in soil are necessary because they permit air and water to enter soil.

Activity 1: Air in Soil

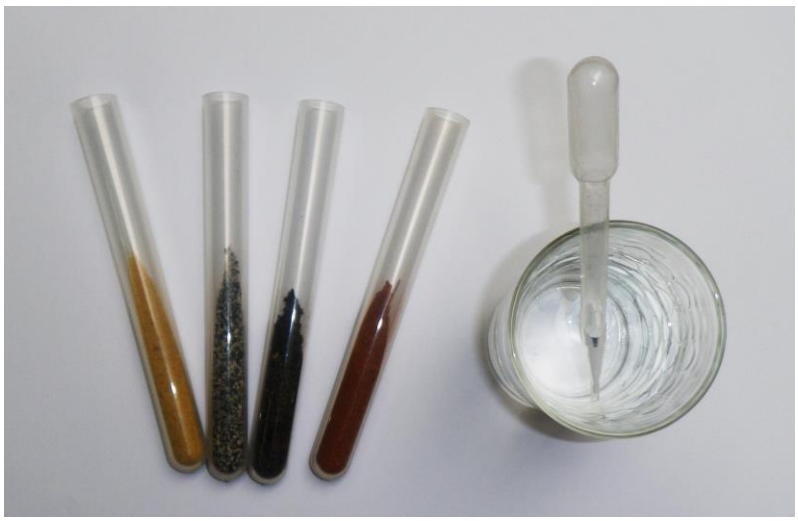

You can estimate how much air is in a particular soil by finding out what volume of water will displace air held in the soil. The water should be seen to soak all the soil and form a thin layer above it.

Materials

- 2 or more dry soil specimens
- 2 test tubes
- 1 teaspoon (most teaspoons hold 5ml)
- Pasteur pipette or transfer pipette
- Water
- A clock or watch
- A pen or pencil

Name _____

Soil Compaction - Student Worksheet

Method

1. Place 10ml (2 teaspoons) of dry soil into a test tube
2. Fill the pipette with exactly 3ml of water
3. Drop by drop add the water to the soil in the test tube until it is soaked and can accept no more water.
4. Refill the pipette as required
5. Using the measuring gradations on the side of the pipette estimate the volume of water that was used to displace air

Observations

Original volume of soil + air _____ml

Volume of water that replaced the air _____ml

$$\text{Percentage of air in soil} = \frac{\text{Volume of air}}{\text{Volume of soil + air}} \times 100$$

= _____%

Activity 2:

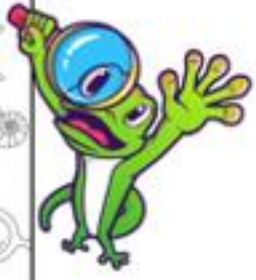

Air in Compacted Soil

Method

1. Place 10ml (2 teaspoons) of dry soil into a test tube
2. Mark the height of the soil
3. Compact the dry soil with the blunt end of a pencil or pen.
4. Keep adding more soil and compacting it until it regains the initial height of the loose soil.

Name _____

Soil Compaction - Student Worksheet

Predict

What do you predict will happen because you have now compacted the soil?

I predict that _____

_____

Observations

Original volume of soil + air _____ml

Volume of water that replaced the air _____ml

$$\text{Percentage of air in soil} = \frac{\text{Volume of air}}{\text{Volume of soil + air}} \times 100$$

= _____%

Has compaction had a measurable affect on the amount of air and water in the soil?

_____

_____

PALMS
PRIMARY AUSTRALIAN LITERACY MATHEMATICS AND SCIENCE
Santos & ESWA supporting earth science education

Rain Chain

Short sharp STEM/STEAM activity
This can also be a PPP activity and sent home with students for them and their parents to enjoy.
We shall be using our knowledge of Science, Technology, Engineering, English and Mathematics to create a model "rain chain", test its effectiveness and suggest improvements.

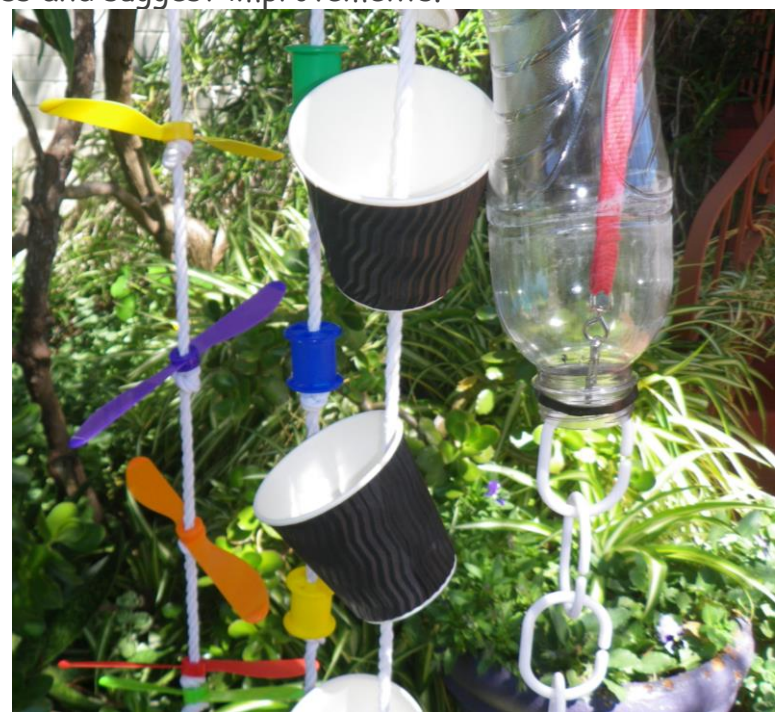

These are some ideas for "rain chains"

At the top of each chain is an inverted cool drink bottle with the base cut off to represent the down pipe from a roof gutter.

Far left Plastic rotor blades $3.99 for a pack of 12 or cut them out of plastic milk containers. To be effective the rotor blades have to be fairly

close together.
Left of center Thread bobbins. These are not very effective unless almost touching.
Center right Waxed paper cups strung on knotted string. The shapes are fine but paper collapses after being wet. Plastic cups, planter pots, yoghurt tubs or plastic bottle bottoms may be better.
Far right Chain links for shower curtains. $2.00 from supermarket or Reject shop.
I used cotton rope because it is easier to cut. Before you cut, bind the spot with sticky tape then cut through the tape and rope. This stops ends unraveling. Strips of empty chaff or seed bags plaited together can also be used. The lower end of rope needs to be weighted or pegged down as it can flash about in wind and rain.
The end of the chain should hang into a water-collecting container.

MOST IMPORTANT POINTS
The idea of using a prototype (test model) is that it permits you to work out how your model could be improved. This saves money and time.
It is as useful to find out what doesn't work as it is to find out what does.

Method **Read everything before you start!**

1. **Select a design and materials**
   Students are asked to quickly brainstorm ideas or consult the Internet to "rough out" a diagram of their chain and to present this along with a list of the materials and tools they will need to their teacher for approval. (see worksheet). There are many short YouTube ideas.
   Some classes may need selected groups to be each presented with a prepared idea of design and equipment. This may save time and permit you to "fast-forward" to the hands-on section.
   What web site did you use? _____
   What materials and tools will you need to assemble your prototype?

(Please give numbers and sizes). Ask another student to see if anything has been missed out before handing this list to your teacher for their approval.

2.

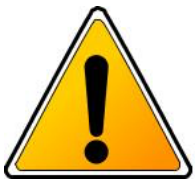

Assemble the prototype (test model)

Before students start, ask them to think about what they will need to do. They must write down any safety concerns and how you will overcome them on their worksheet.

Students collect their equipment and assemble their prototype noting any changes they made to improve their original design.

Good working scientists always note what didn't work so that later experimenters will not try the same wrong approach again.

***ASIDE** for teachers*

From the times of Ancient Greece to the Middle Ages, before medicine became a science, sick people were treated by opening their veins and bleeding them. They believed that sickness was caused by having too much blood. Many died from loss of blood and sepsis. It was only when scientists found out that losing blood weakened people and that bacteria, viruses and fungi caused illness that this practice has stopped caused diseases!

3. Trial the prototype (Adjust Adapt Improve)

Pour 200 ml of water into the inverted cool drink bottle at the top of your chain and observe the effect of water on the ground below. (sandpit or soil). Adjust the equipment until it works well. Note the adjustments you have made and why you made them in the worksheet.

4. Measure against a standard (FAIR TEST)

Measure the effectiveness of your chain against the standard downpipe. A plastic cool drink bottle with the base removed, held at the same height in the same weather conditions and filled with the same amount of water as your prototype will represent this. What measurable data

can you collect that will show which worked best?
What tools can you use to measure this data?
A ruler to measure depth and width of the sand or soil eroded away.
A camera to take a photograph for erosion for comparison.

If there is poor weather and students cannot go outside, then a tray of sand can be placed on widely spread newspaper on the classroom floor or, better still, out on the veranda.

5. Write a short tone poem about your rain chain
   Pitter, patter falling rain
   Sliding down my lovely chain.
   Hear the music, water falling
   Hear the sound of Nature calling
6. Suggest a "catchy" name for your invention.

These chains make a bright and eye-catching display. They move in response to both wind and rain. They may be hung from tree branches during school open days. If you tie them to coat hangers they are easier to hang up and tidy away.

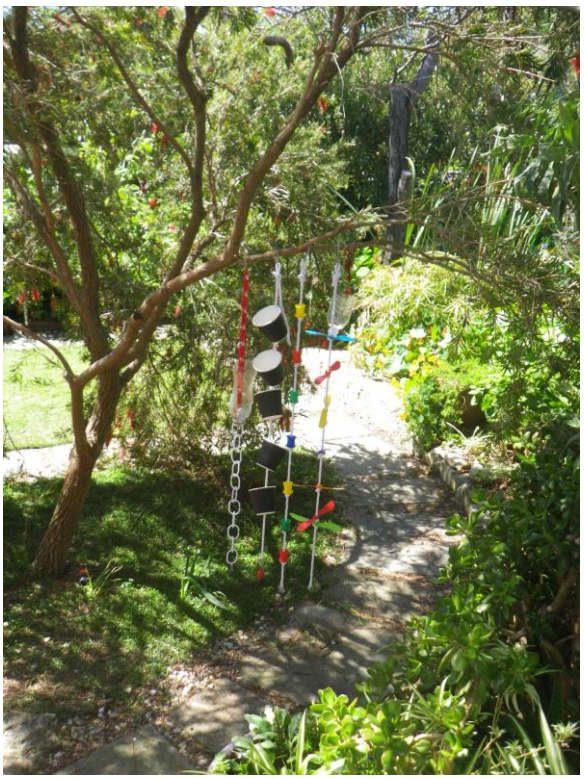

Rain chains are very popular in Japan as they use Nature to "make music".

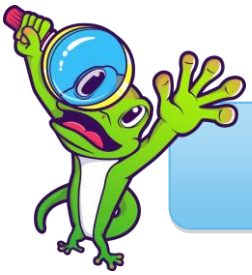

Rain Chain - Teacher's Notes

STEM or STEAM concepts covered

TECHNOLOGY

- Students consult the Internet to find some useful guides on creating the prototype. (Model for testing) for a rain chain
- Students use tools safely
- Students assemble the equipment to create a prototype rain chain.
- Students list the processes used

ENGINEERING

- Students create a labeled sketch of the prototype chain
- Students select appropriate materials and tools
- Students assemble the chain and adjust to improve performance

MATHEMATICS

- Students ensure the equipment ordered is sufficient for their purpose.
- Students provide standard measurements of the materials used for their prototype
- Students report any changes they made to improve their results

SCIENCE

- Students compare the down flow from their prototype against the down flow from a standard downpipe (A bottle with the bottom removed and held at the same height).
- Students plan to ensure a "Fair Test".
- Students collect data (measured findings) that is observable, measurable and repeatable.

ENGLISH

- Students create a report on their findings
- Students suggest an attractive name for their rain chain

- Students write a short poem about their invention

CRITICAL THINKING

- Students provide evidence of changes they have made to their prototype to make it work better and suggest further improvements.

ART

- Students experiment with a selection of appropriate materials to create an artwork
- Students respond to artworks
- Students present and display artworks.

Name _____

Rain Chain - Student Worksheet

We shall be using our knowledge of Science, Technology, Engineering, English and Mathematics to create a model "rain chain", test its effectiveness and suggest improvements.

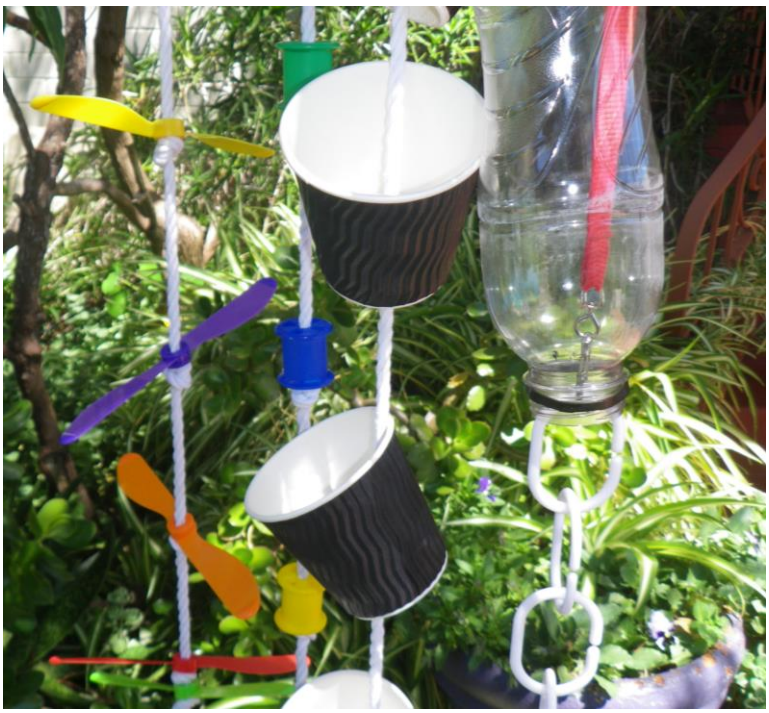

These are some ideas for "rain chains"

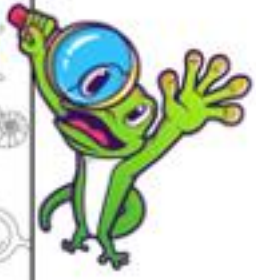

At the top of each chain is an inverted cool drink bottle with the base cut off to represent the down pipe from a roof gutter.
The lower end of rope needs to be weighted or pegged down as it can flash (move) about in wind and rain.
The end of the chain should hang into a water-collecting container.

Name _____

Rain Chain - Student Worksheet

MOST IMPORTANT POINTS

The whole idea of using a prototype (test model) is that it permits you to work out how your model could be improved. This saves money and time.

It is as useful to find out what doesn't work as it is to find out what does.

Method **Read everything before you start!**

1.

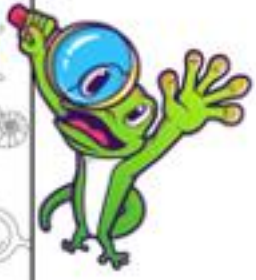

Select a design and materials

Quickly brainstorm ideas or consult the Internet to "rough out" a diagram of your chain and to present this along with a list of the materials and tools you will need to your teacher for approval.

Sketch	Materials
	Cool drink bottle with base cut off

Name _____

Rain Chain - Student Worksheet

What website did you use? _____

Ask another student to see if anything has been missed out before handing this list to your teacher for their approval.

2. Assemble the prototype (test model)
Write down any safety concerns you may have and how you will overcome them on your worksheet below.

Concern	This problem will be overcome by:
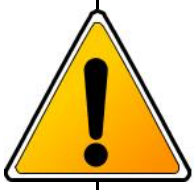	

Collect your equipment and assemble your prototype. Note any changes you have made to improve on your original design.

Name _____

Rain Chain - Student Worksheet

Improvements

_____

_____

_____

Good working scientists always note what didn't work so that later experimenters will not try the same wrong approach again.

3. Trial the prototype (Adjust Adapt Improve)

Pour 200 ml of water into the inverted cool drink bottle at the top of your chain and observe the effect of water on the ground below. (sandpit or soil). Adjust the equipment until it works well.

4.

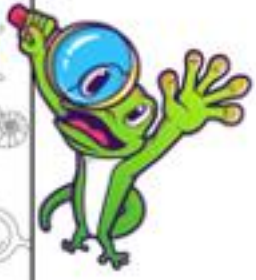

Measure against a standard (FAIR TEST)

Measure the effectiveness of your chain against the standard downpipe. A plastic cool drink bottle with the base removed, held at the same height in the same weather conditions and filled with the same amount of water as your prototype will represent this.

What one thing did we change? _____

Name _____

Rain Chain - Student Worksheet

What one thing did we measure? _____

Did everything else stay the same? _____

What tools can you use to measure this data?

_____

_____

5. Write a short tone poem about your rain chain

6. Suggest a "catchy" name for your invention.

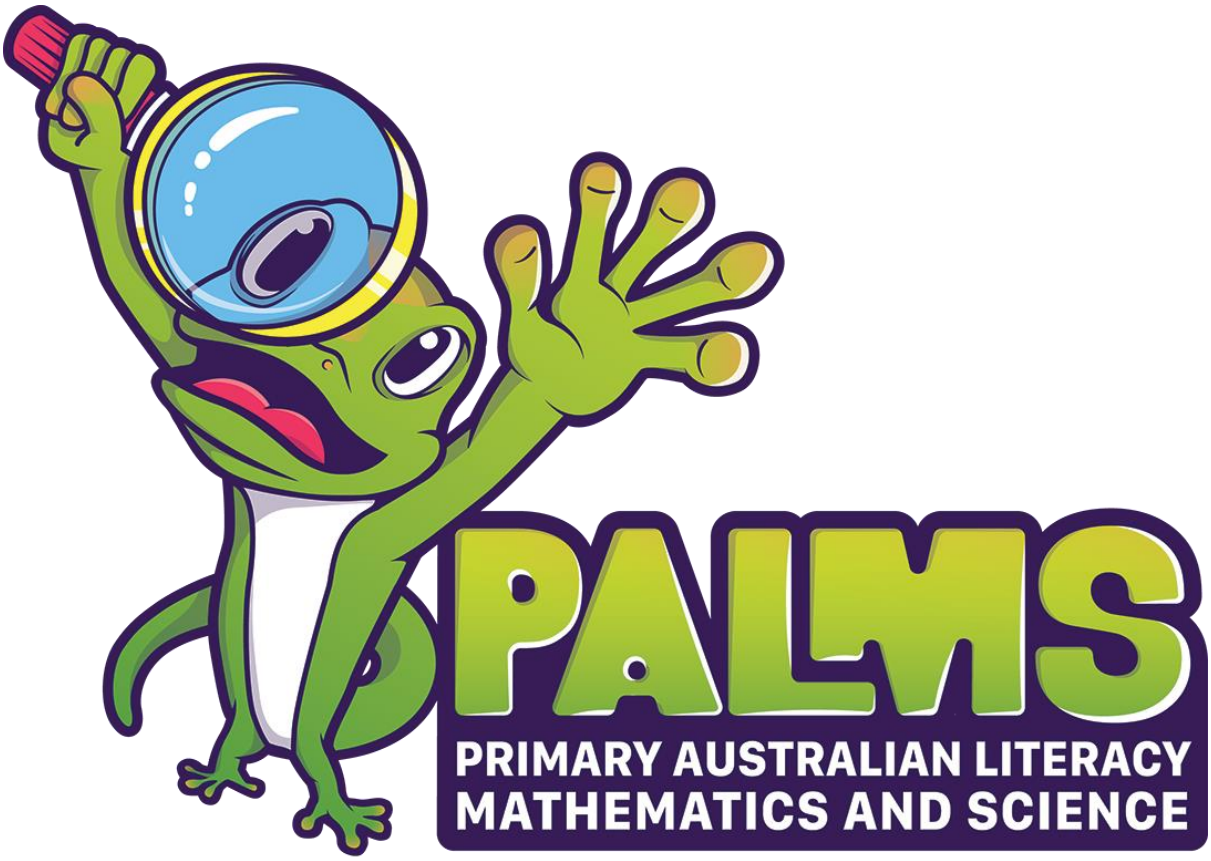

Santos & ESWA supporting earth science education

EARTH
SCIENCE
WESTERN
AUSTRALIA

Santos